

Pietenmuts bingo keersommen tafel 6 t/m 9 met zaklamp


Schijn met een zaklamp op de achterkant van de pietenmuts. Je ziet dan een keersom tevoorschijn komen. Kruis het antwoord af op je bingoblad. Vol blad? Bingo!



Instagram







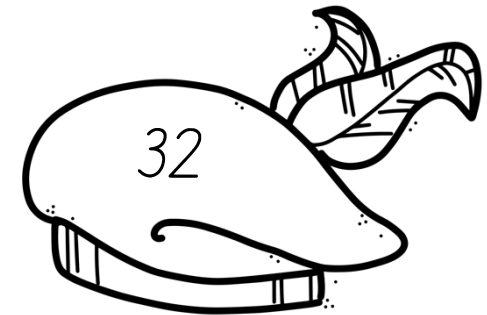
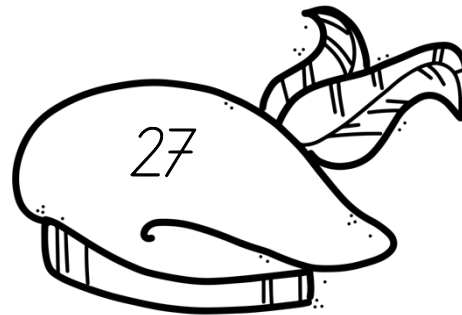



@Jufmich










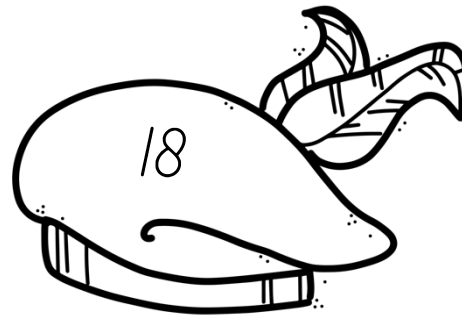

Naam:

Bingoblad tafel 6 t/m 9







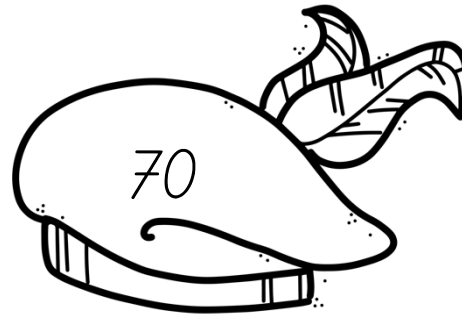

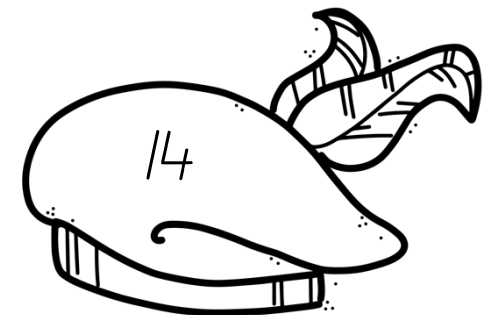

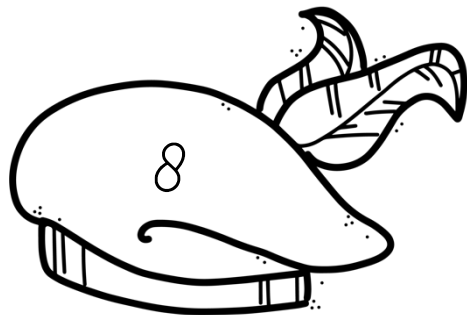
Naam:

Bingoblad tafel 6 t/m 9












Naam:

Bingoblad tafel 6 t/m 9






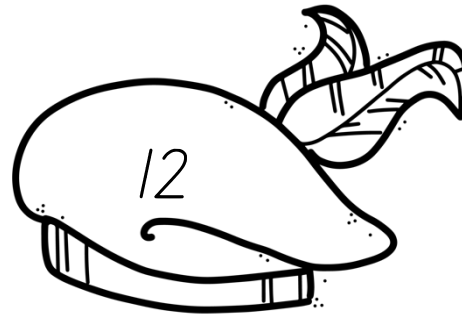




Naam:

Bingoblad tafel 6 t/m 9




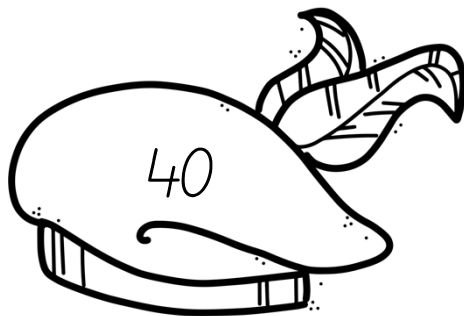

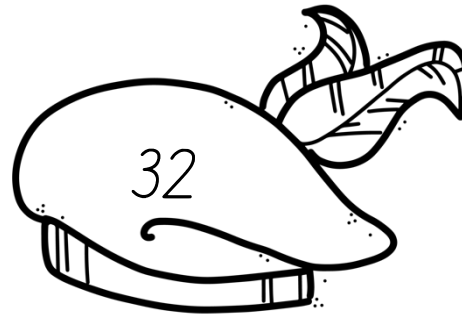


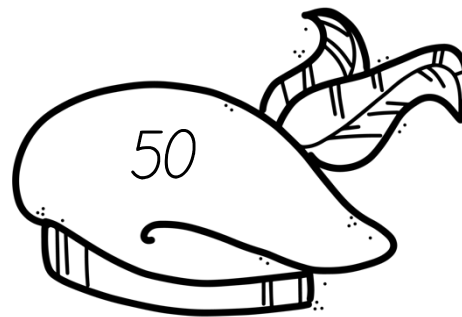
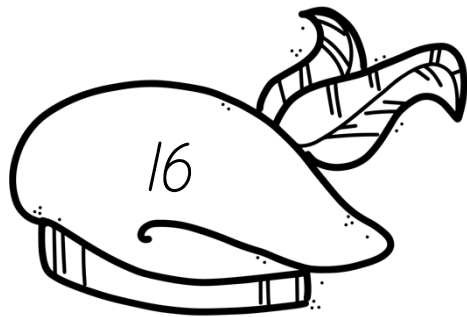
Naam:

Bingoblad tafel 6 t/m 9










Naam:





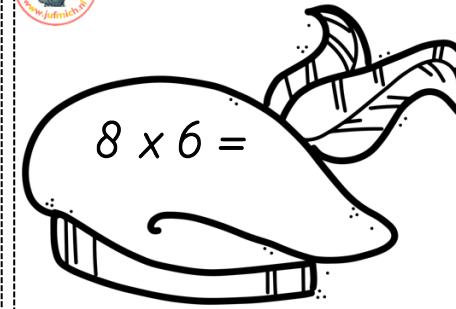



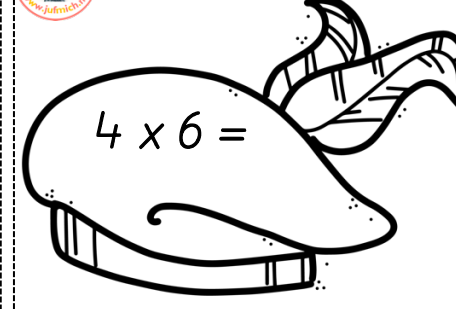

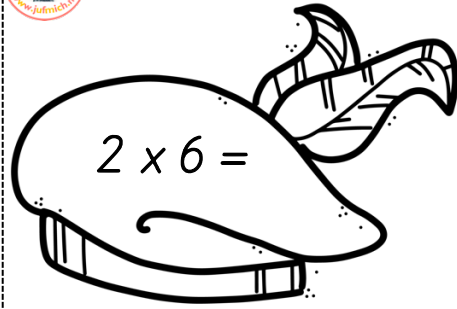
Bingoblad tafel 6 t/m 9





Pietenmuts
zaklamp bingo
keersommen tafel
6 t/m 9







$$4 \times 7 =$$



$$5 \times 7 =$$



$$6 \times 7 =$$



$$7 \times 7 =$$



$$8 \times 7 =$$



$$9 \times 7 =$$



$$10 \times 7 =$$



$$2 \times 8 =$$



$$3 \times 8 =$$




$$5 \times 8 =$$




$$6 \times 8 =$$




$$7 \times 8 =$$



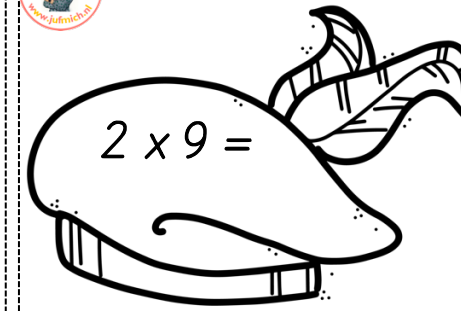
$$8 \times 8 =$$



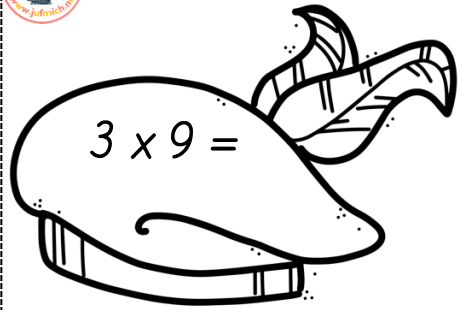
$$9 \times 8 =$$




$$10 \times 8 =$$



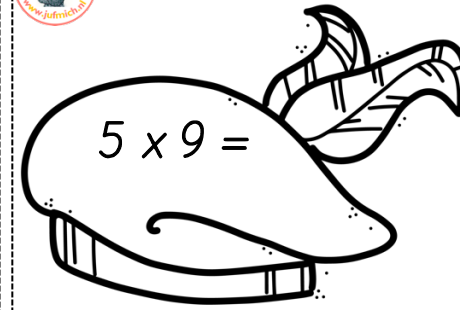
$$2 \times 9 =$$



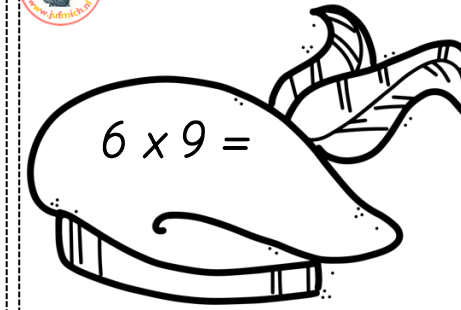
$$3 \times 9 =$$



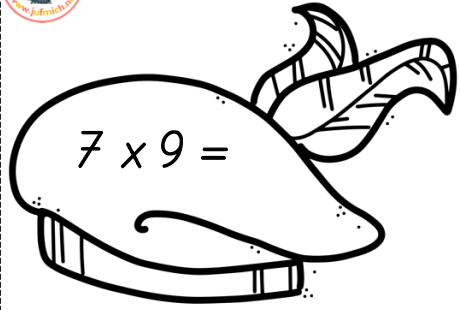
$$4 \times 9 =$$




$$5 \times 9 =$$




$$6 \times 9 =$$



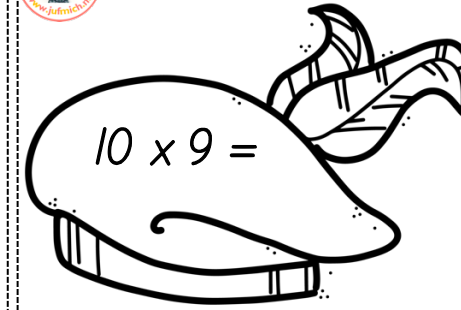
$$7 \times 9 =$$



$$8 \times 9 =$$



$$9 \times 9 =$$



$$10 \times 9 =$$