Wie van de drie

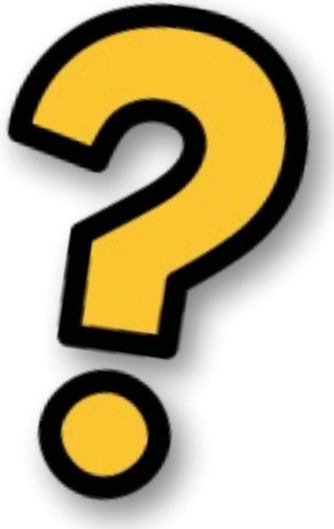

sommen tot 10

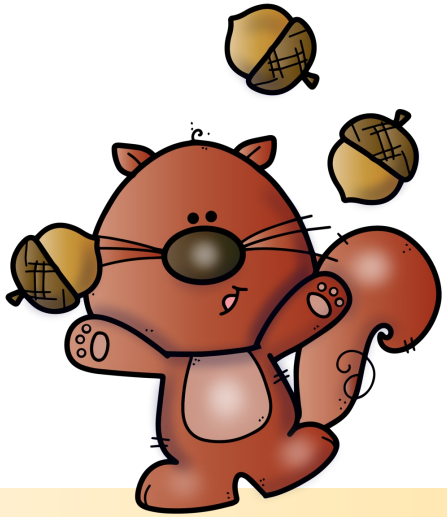

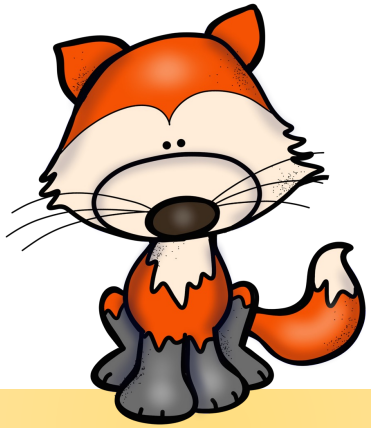

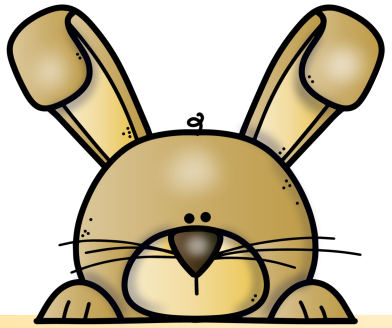

4 + 5 = 10

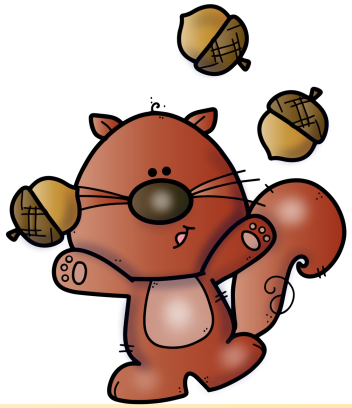

4 + 6 = 10

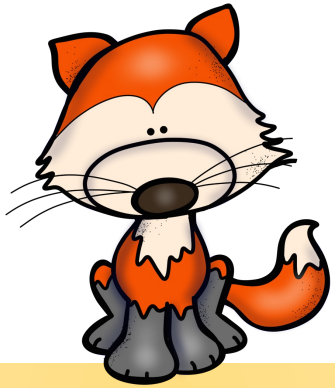

3 + 6 = 10

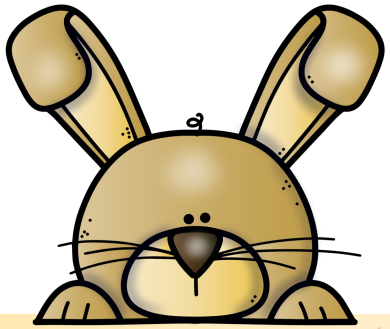

JufMich

1 + 6 = 8

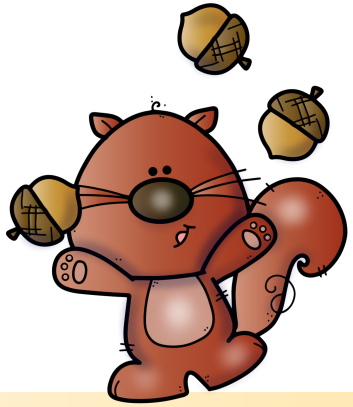

4 + 6 = 9

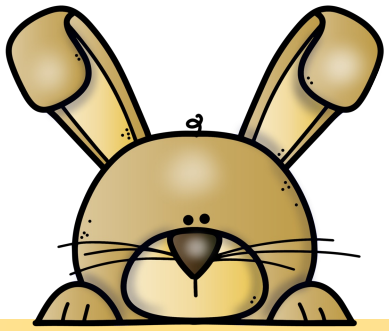

3 + 6 = 9

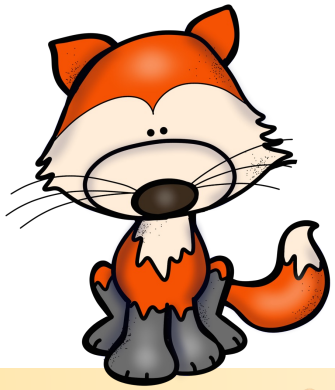

JufMich

10 – 7 = 4

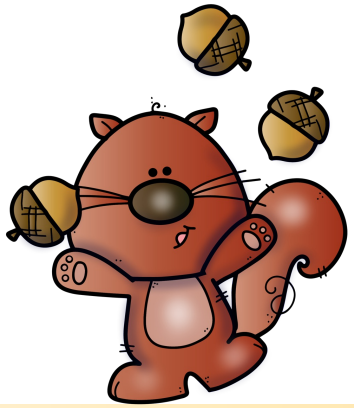

10 – 7 = 3

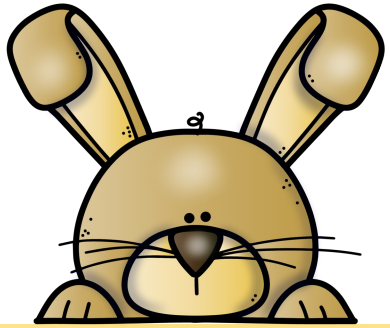

10 – 4 = 5

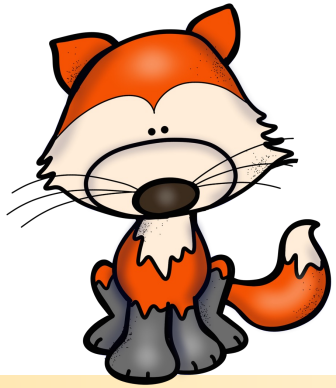

JufMich

2 + 4 = 6

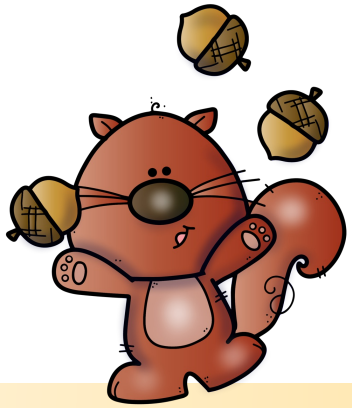

2 + 6 = 9

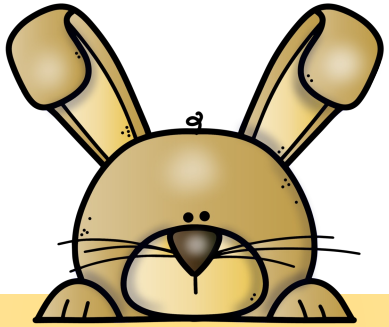

6 - 6 = 6

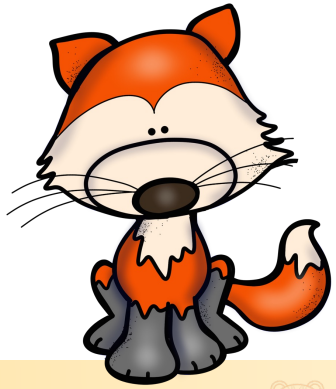

JufMich

9 – 8 = 2

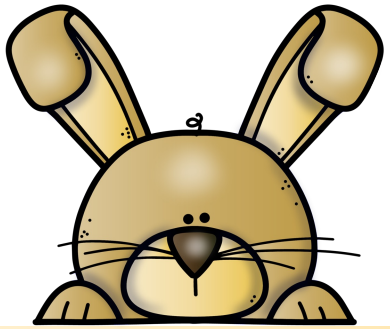

5 + 5 = 9

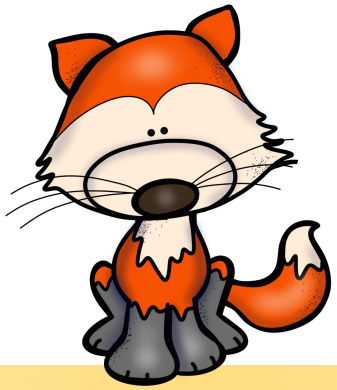

4 + 5 = 9

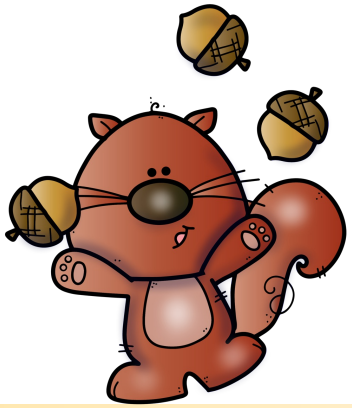

JufMich

2 + 6 = 9

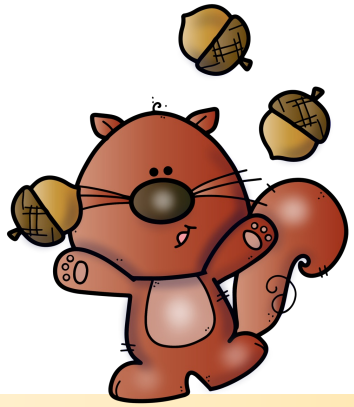

2 + 4 = 6

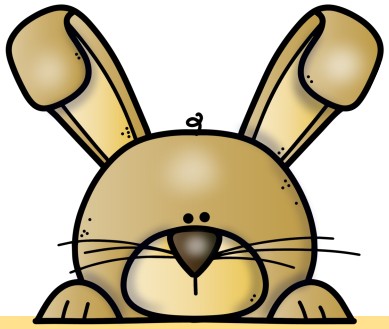

5 - 3 = 1

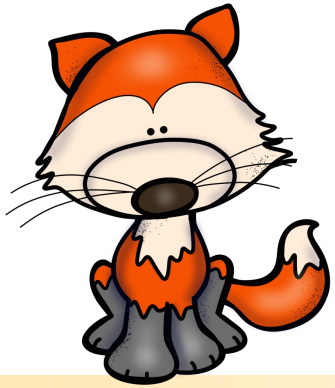

JufMich

8 – 4 = 3

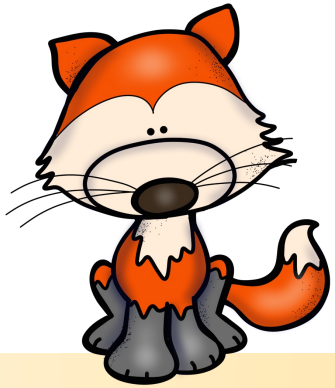

8 - 4 = 4

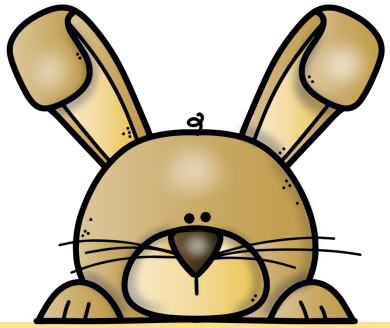

7 - 5 = 3

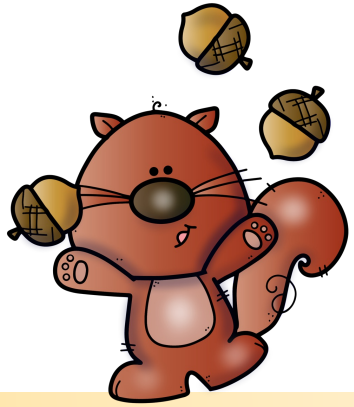

JufMich

2 + 8 = 9

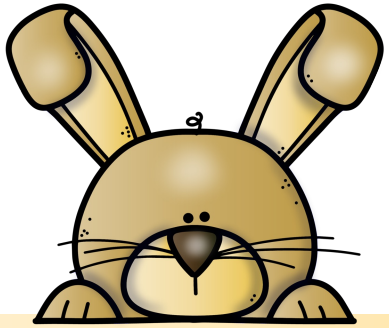

2 + 6 = 9

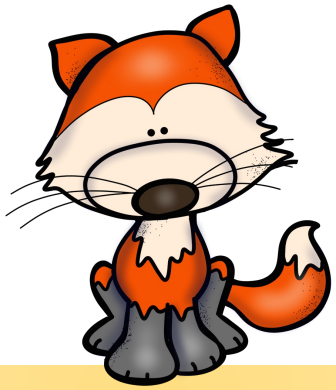

2 + 7 = 9

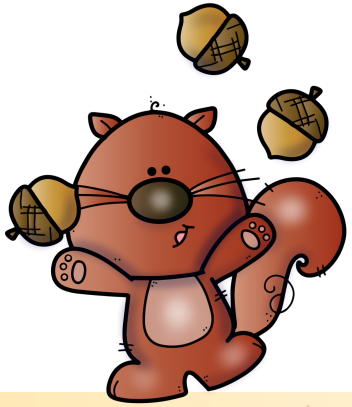

JufMich

7 – 4 = 3

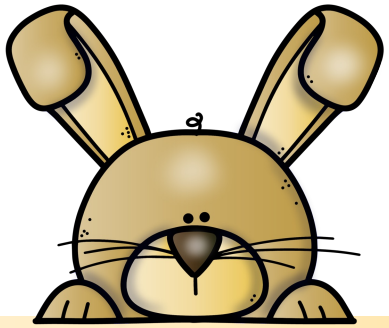

8 – 3 = 4

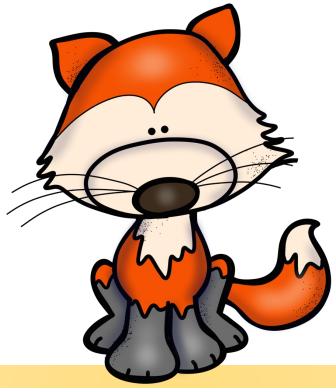

4 + 5 = 10

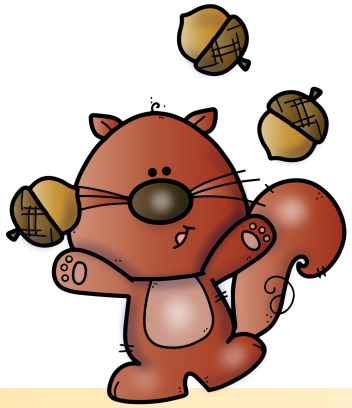

JufMich

10 – 4 = 7

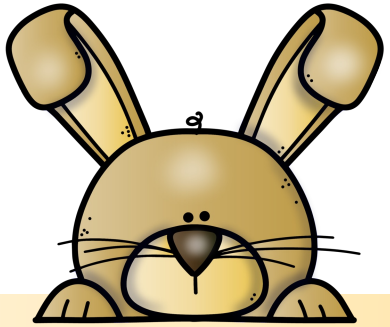

10 – 7 = 3

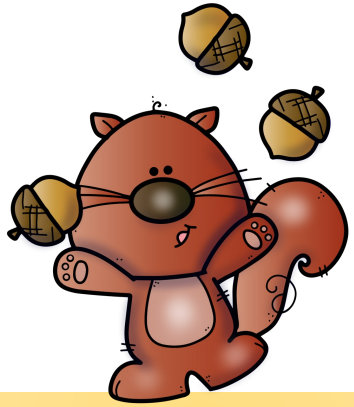

10 – 6 = 4

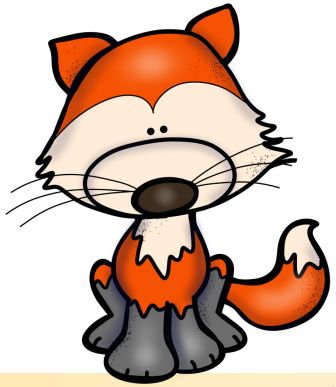

JufMich

1 + 4 = 5

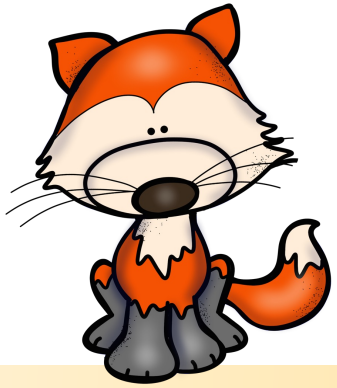

2 + 6 = 9

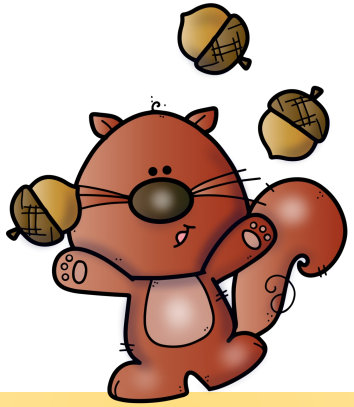

9 – 8 = 1

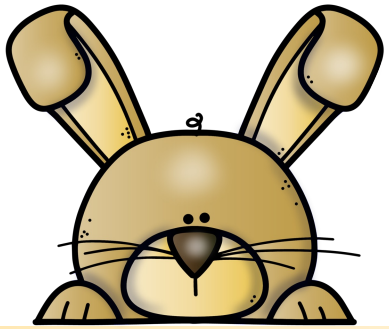

JufMich

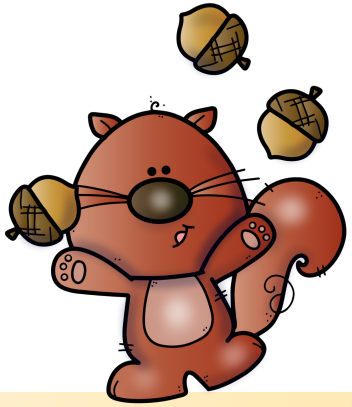

2 + 5 = 8

9 – 7 = 2

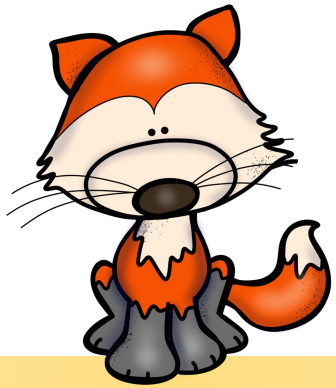

2 + 4 = 7

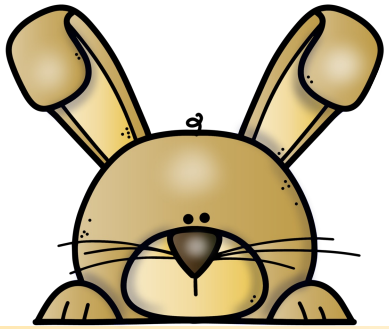

JufMich

6 – 6 = 1

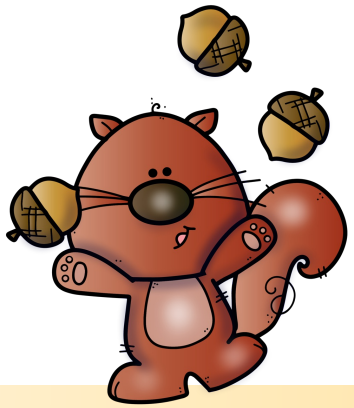

3 + 3 = 7

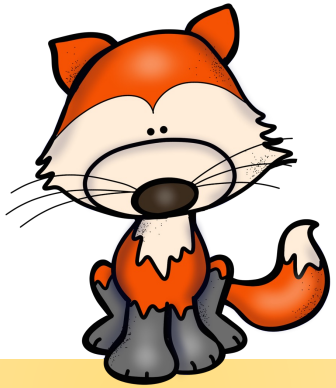

8 - 8 = 0

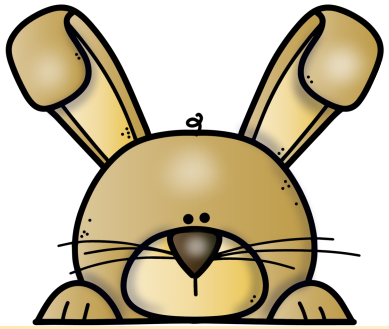

JufMich

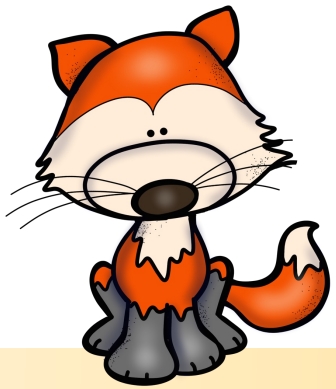

3 + 3 = 6

6 – 4 = 3

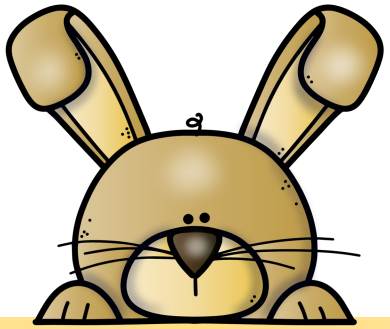

8 + 2 = 10

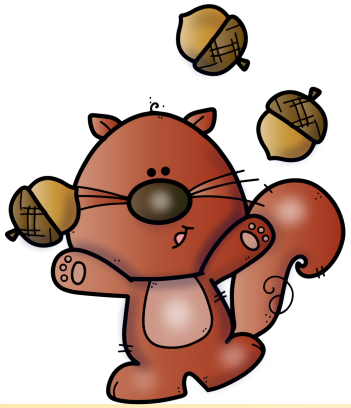

JufMich

4 + 5 = 10

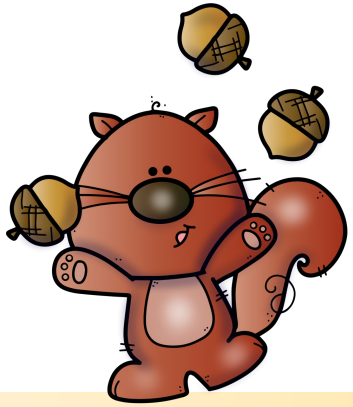

1 + 9 = 10

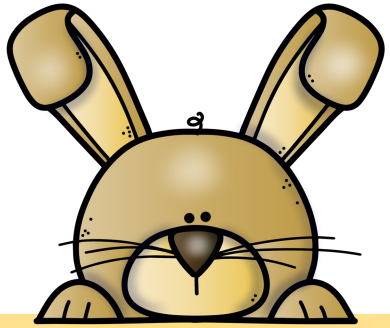

4 + 6 = 9

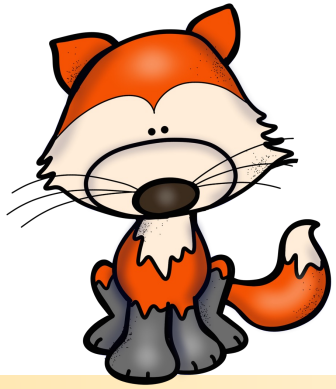

JufMich

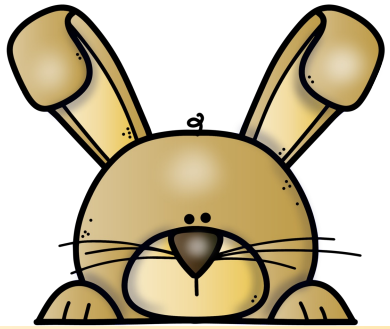

2 + 7 = 10

7 – 6 = 1

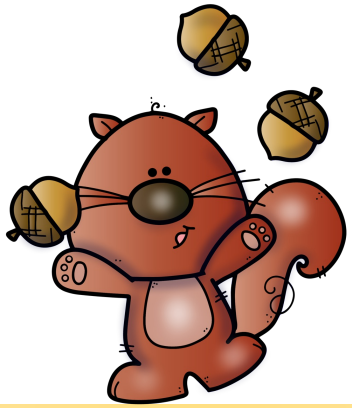

6 – 3 = 2

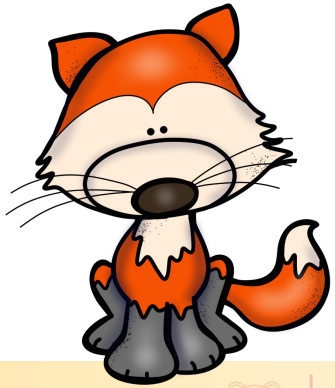

JufMich

9 – 7 = 2

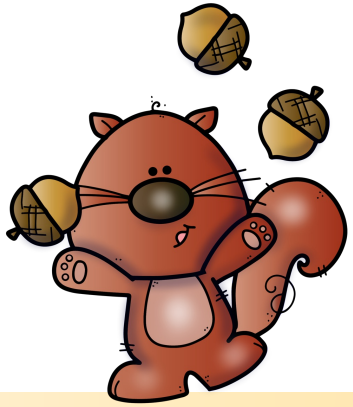

9 – 7 = 3

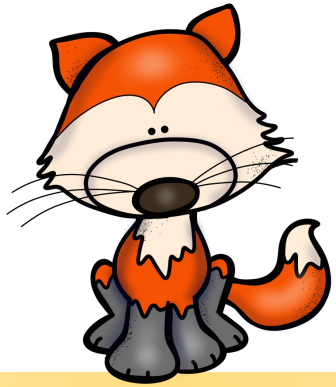

10 – 7 = 3

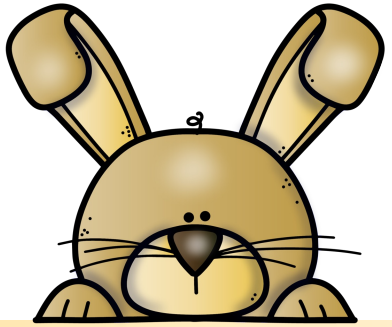

JufMich

7 – 5 = 3

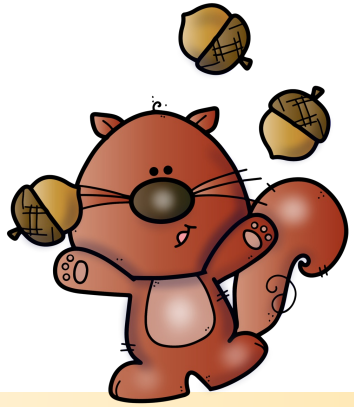

4 + 5 = 9

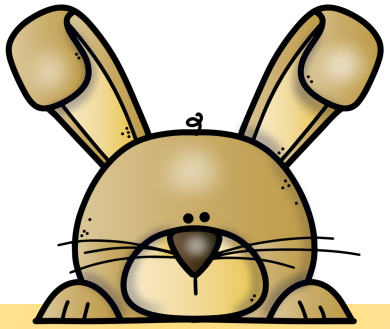

7 – 5 = 3

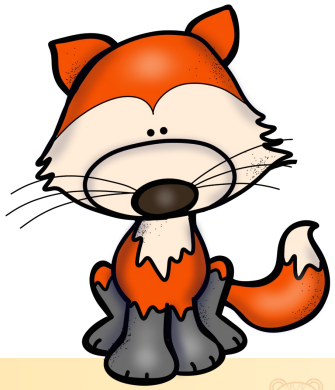

JufMich

6 – 3 = 3

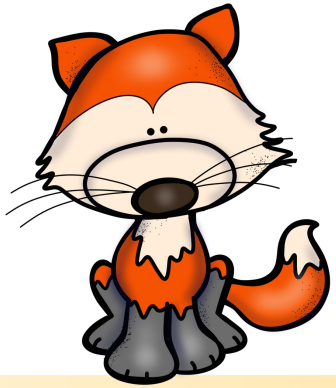

2 + 3 = 6

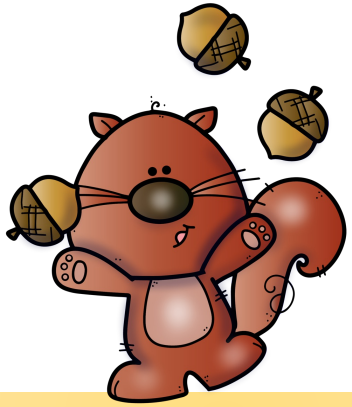

2 + 2 = 4

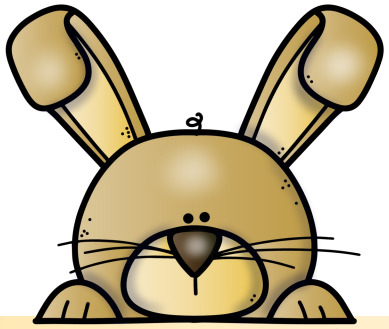

JufMich

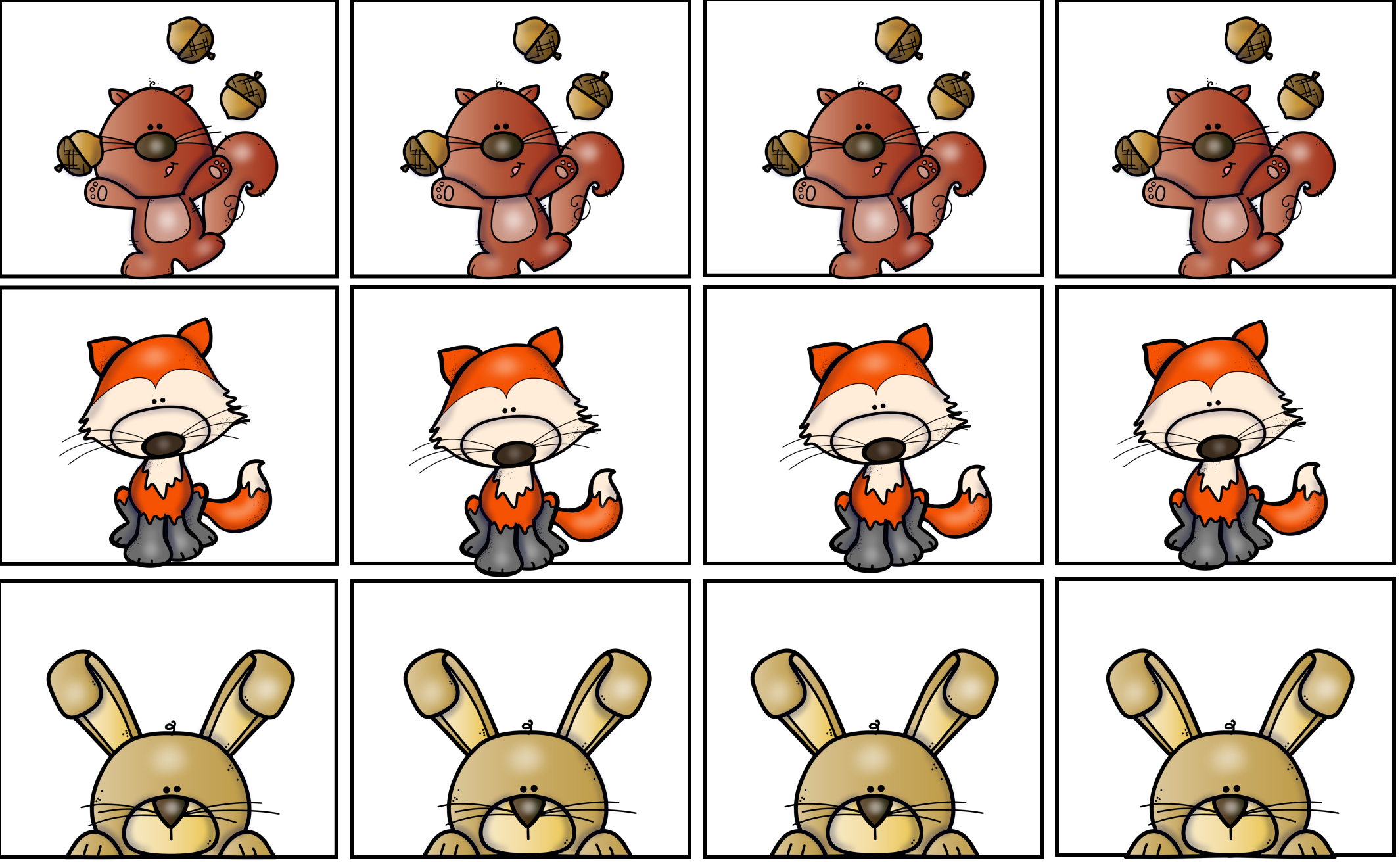

JufMich