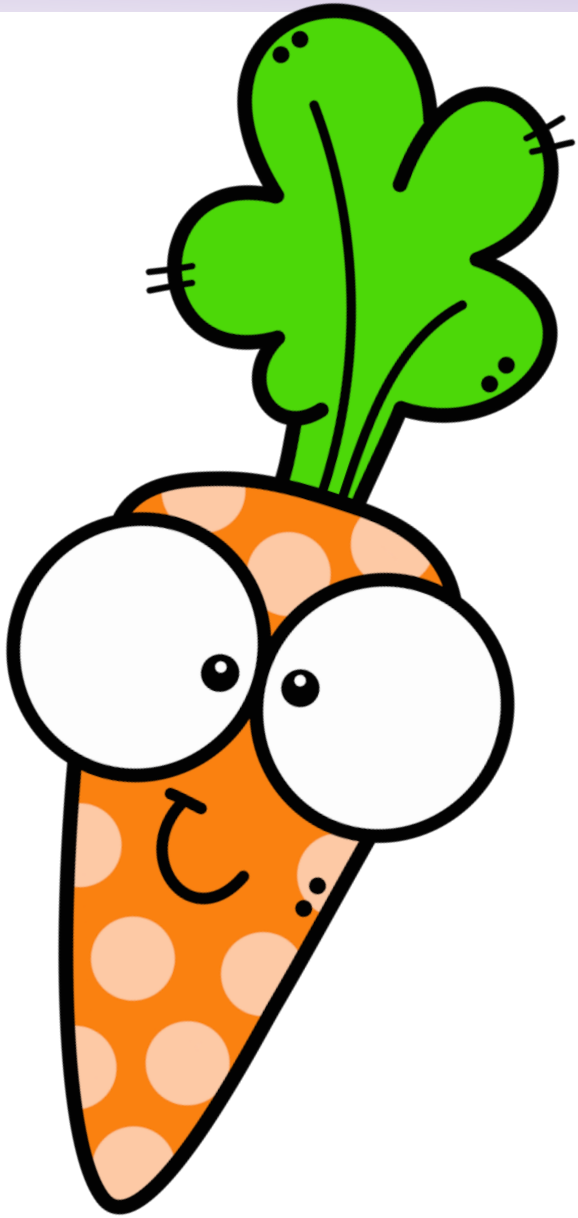

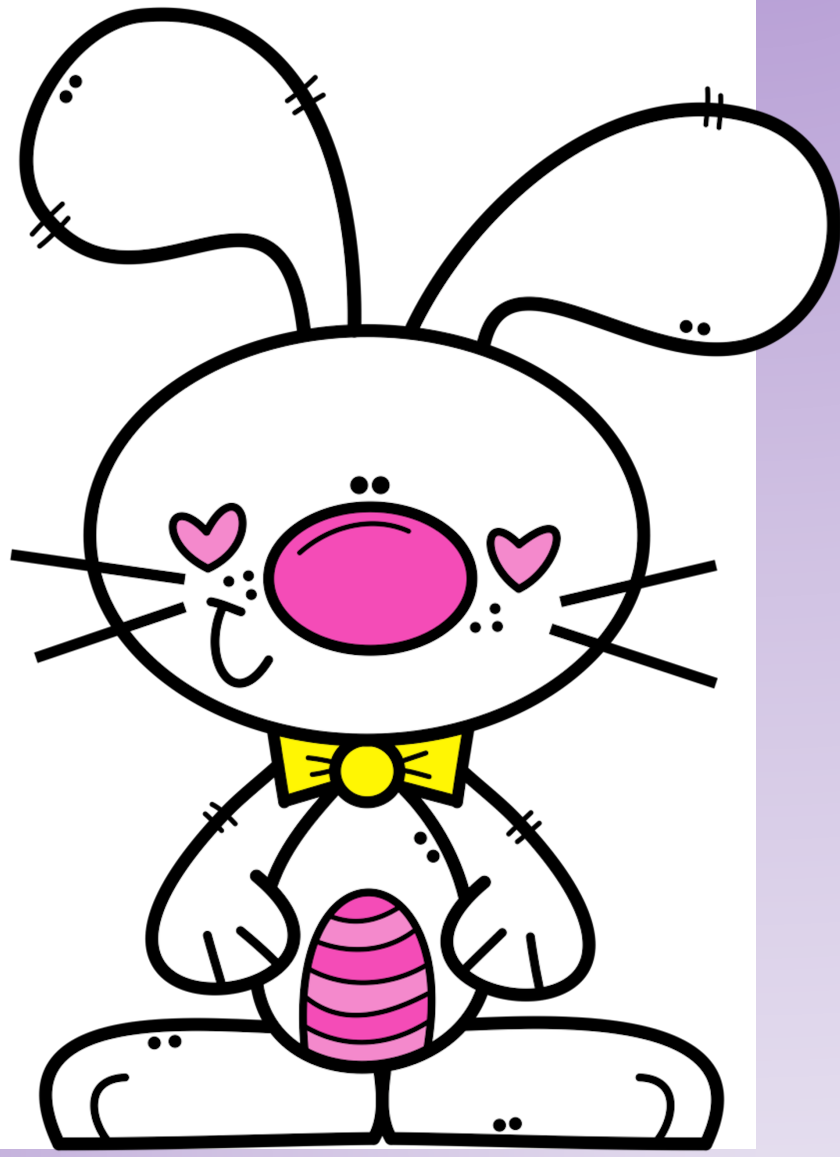

Welke som klopt?

Gebruik het kaartje

10 – 0 = 0

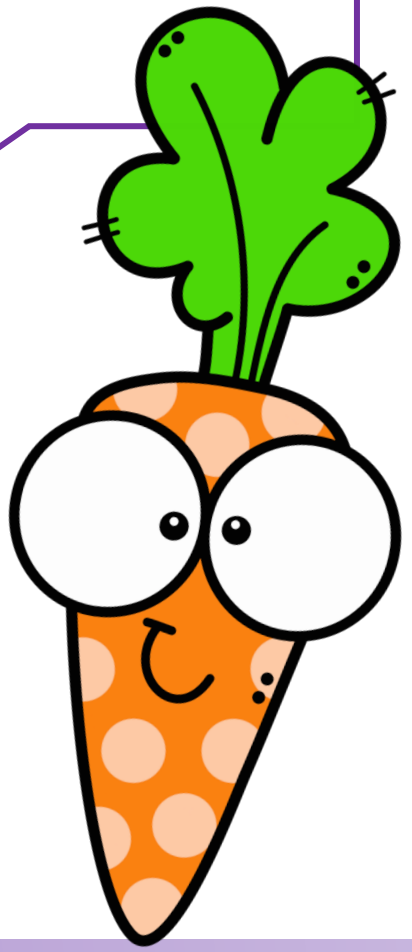

10 – 8 = 2

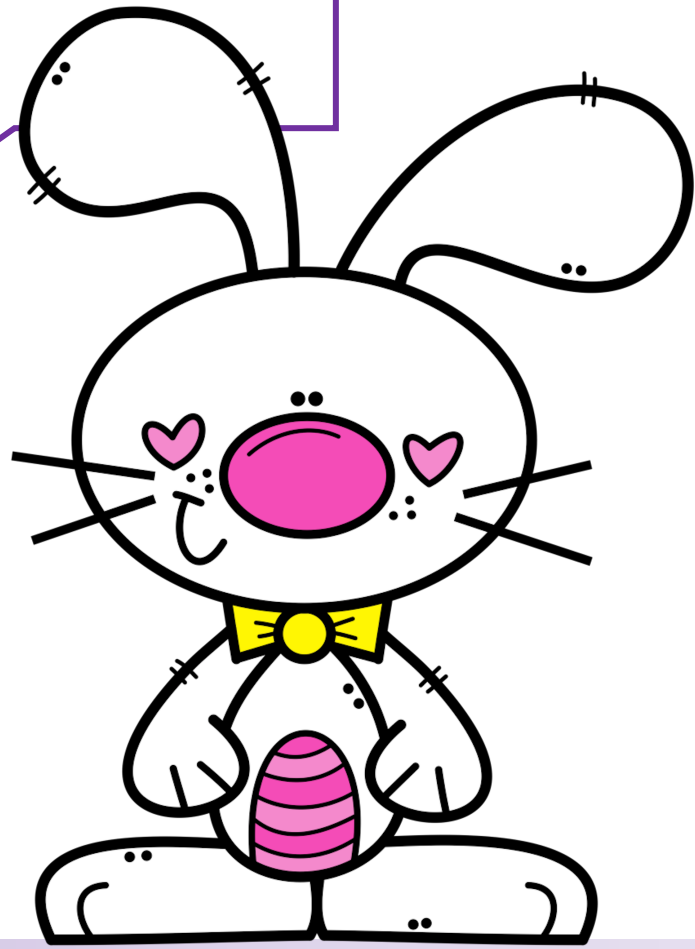

JufMich

4 + 6 = 9

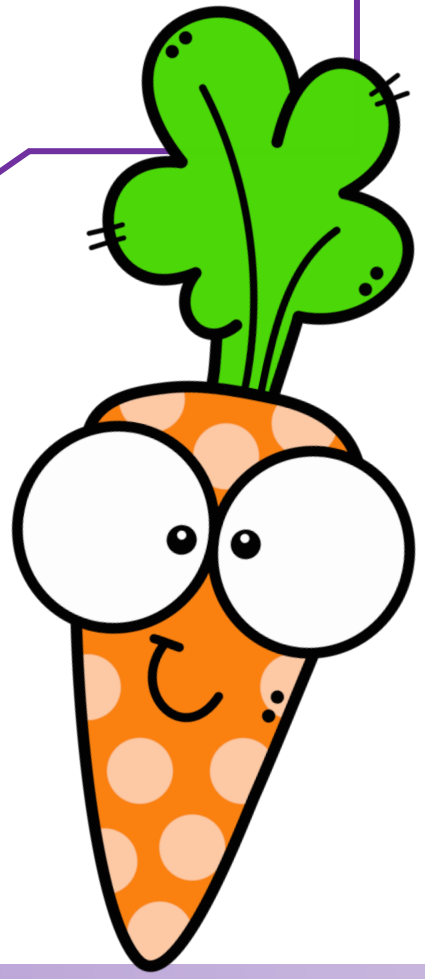

3 + 5 = 8

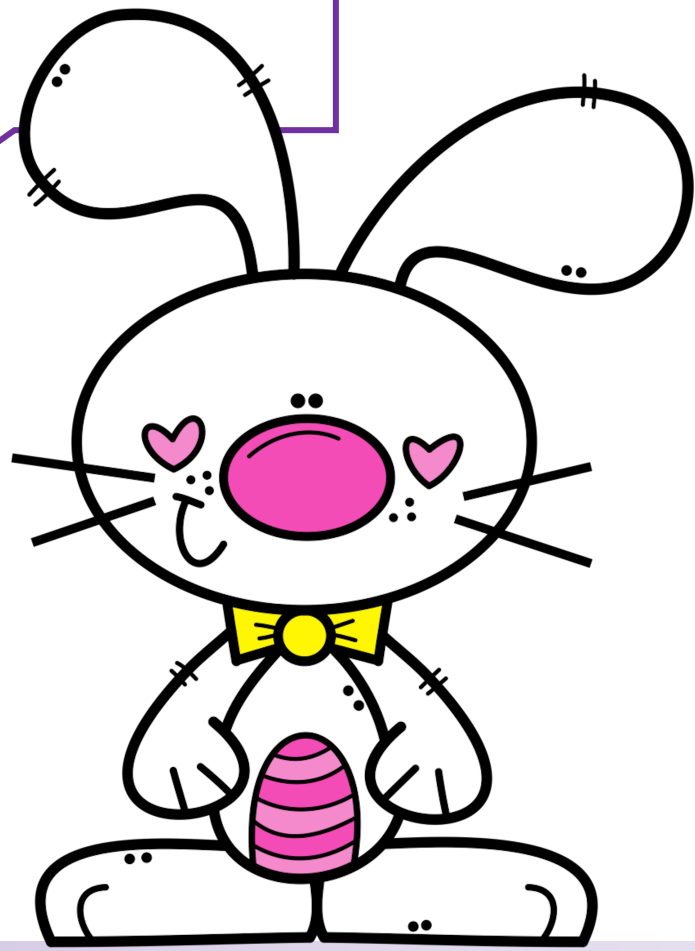

JufMich

8 – 4 = 4

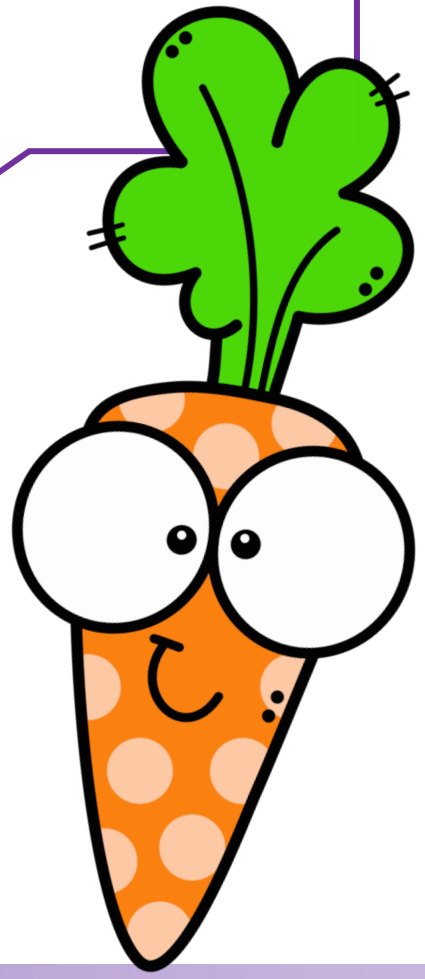

9 – 7 = 3

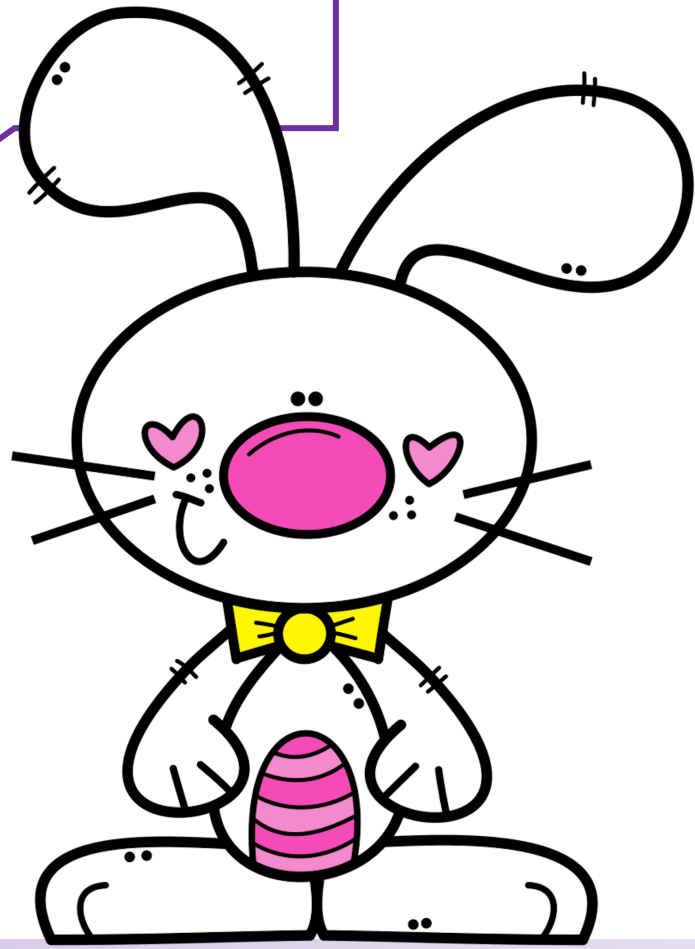

JufMich

2 + 5 = 8

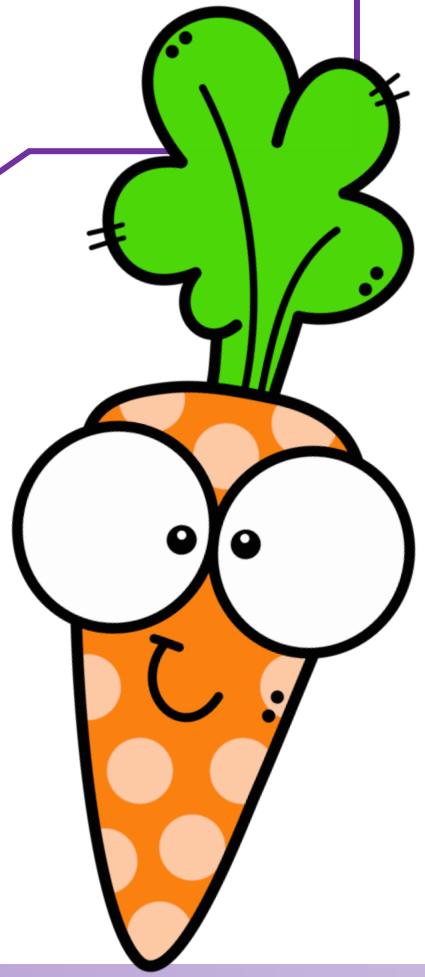

1 + 7 = 8

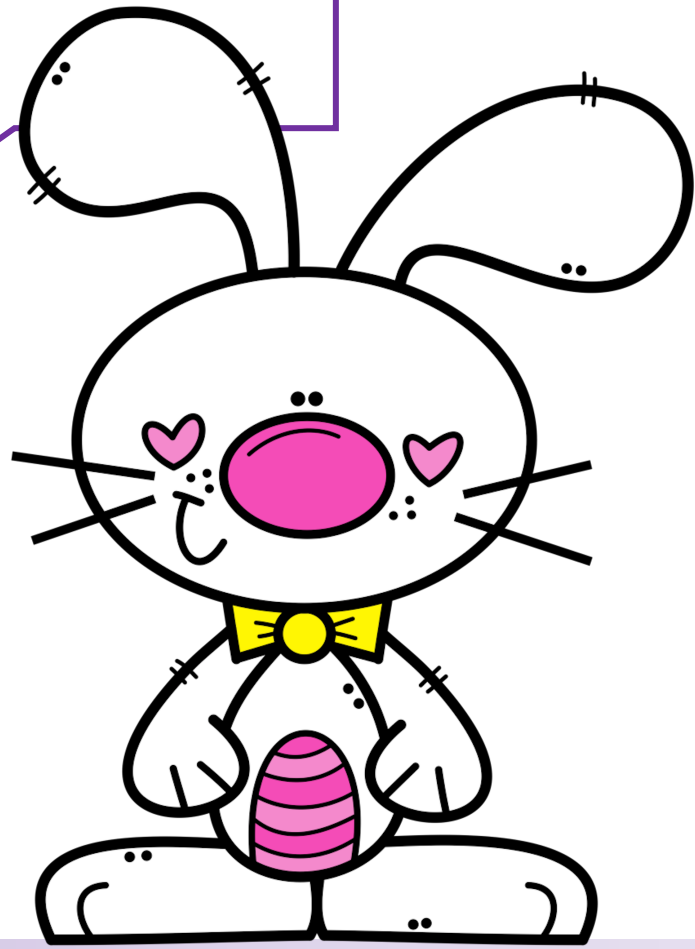

JufMich

3 + 7 = 10

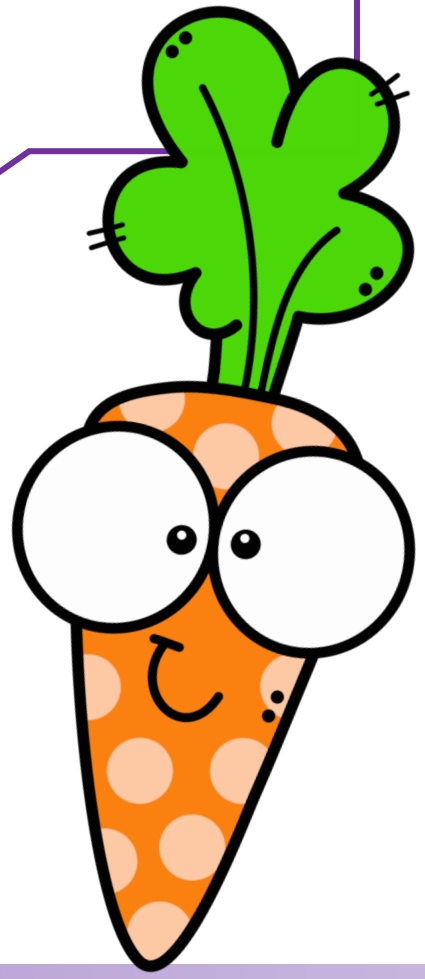

2 + 6 = 7

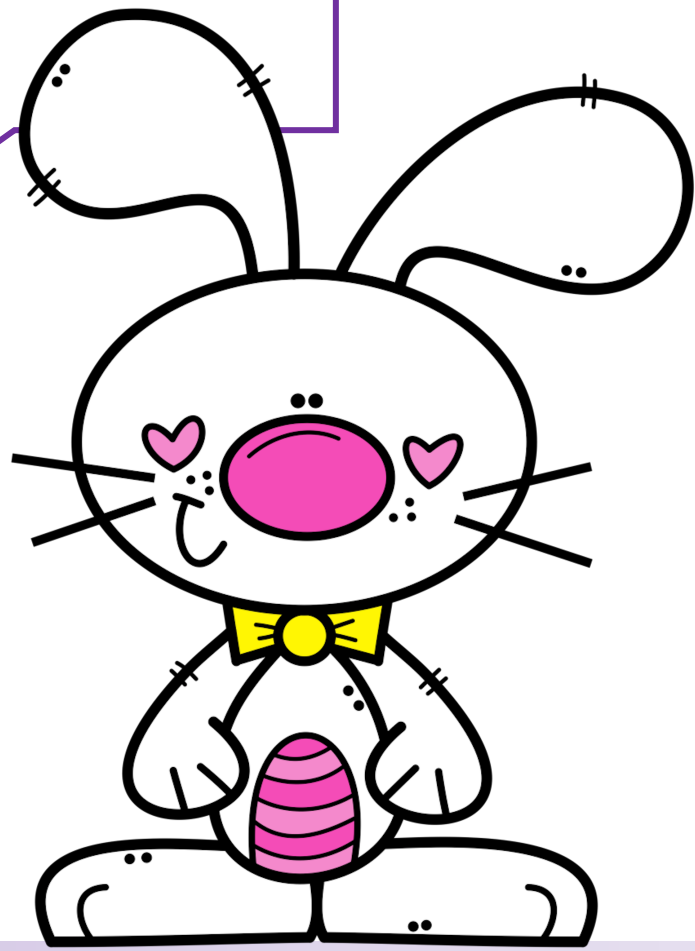

JufMich

5 + 5 = 9

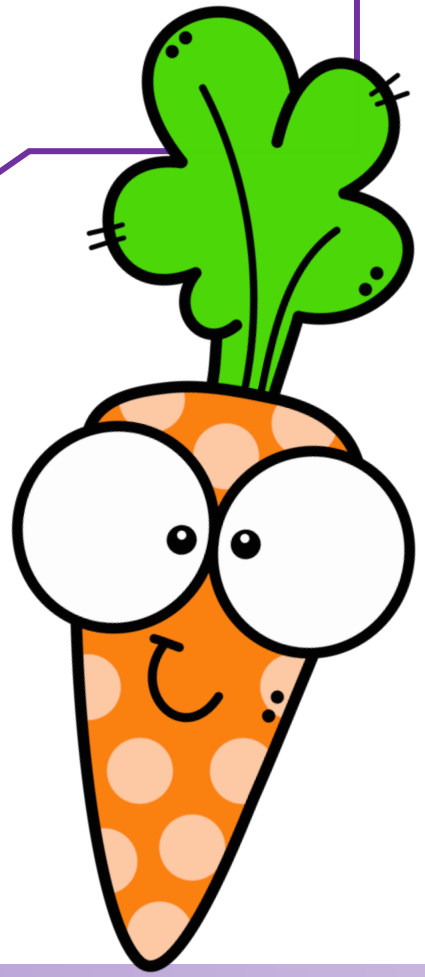

5 + 4 = 9

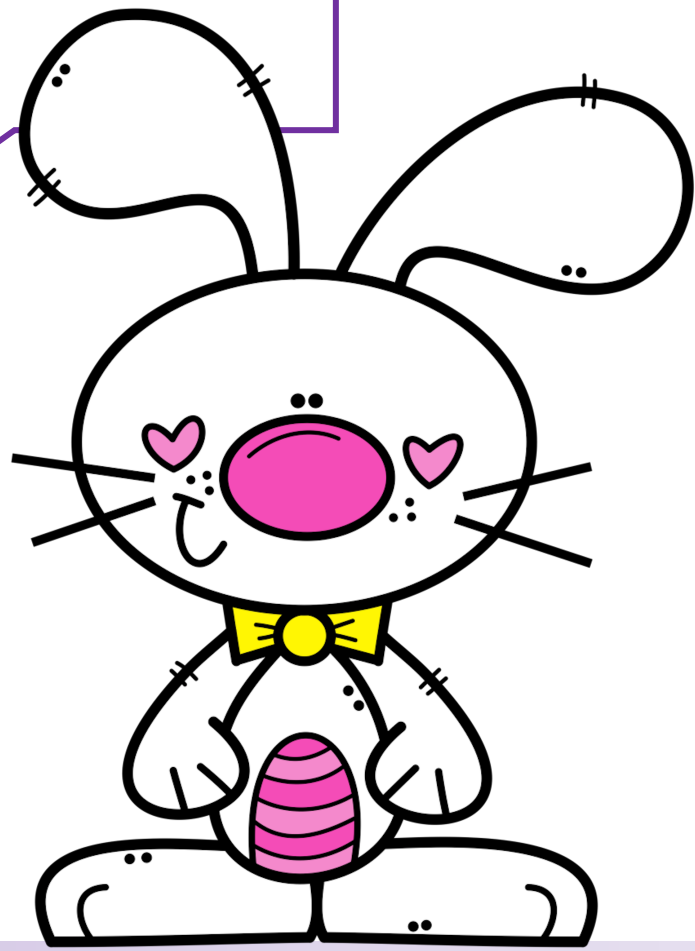

JufMich

0 + 10 = 10

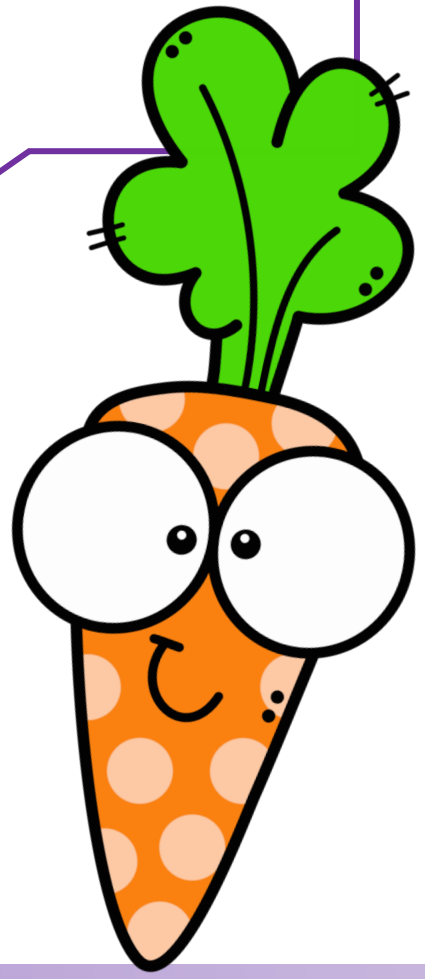

4 + 3 = 8

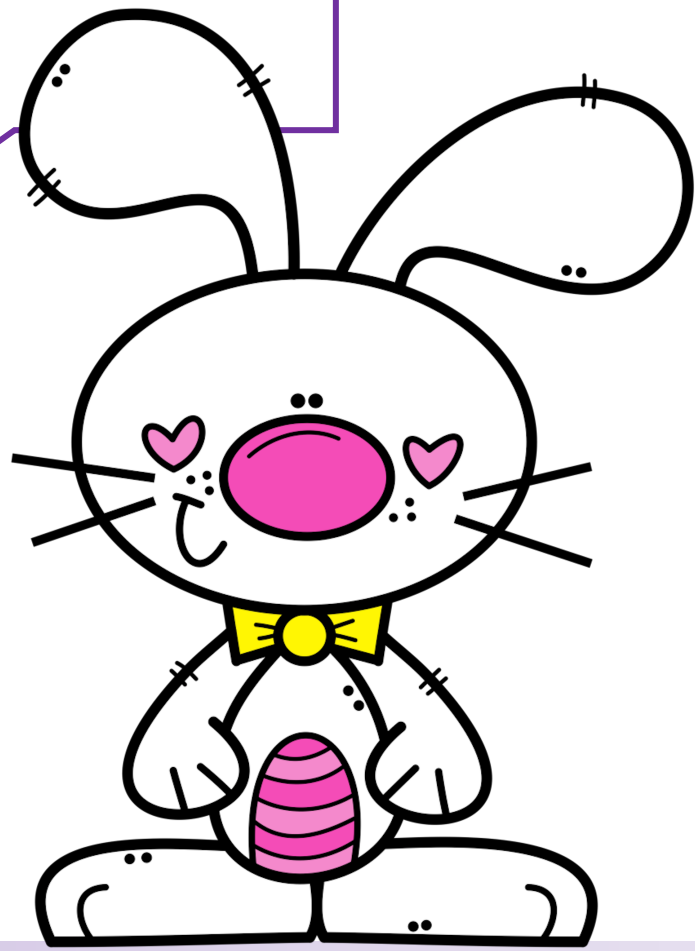

JufMich

3 + 5 = 9

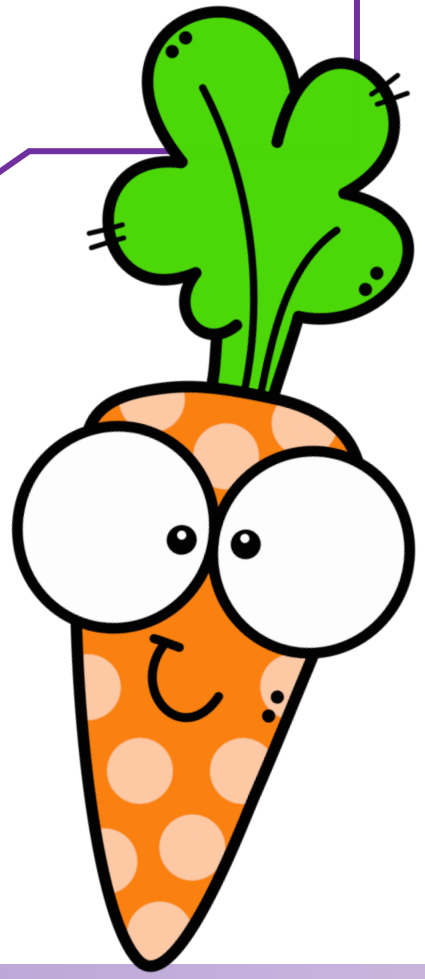

4 + 6 = 10

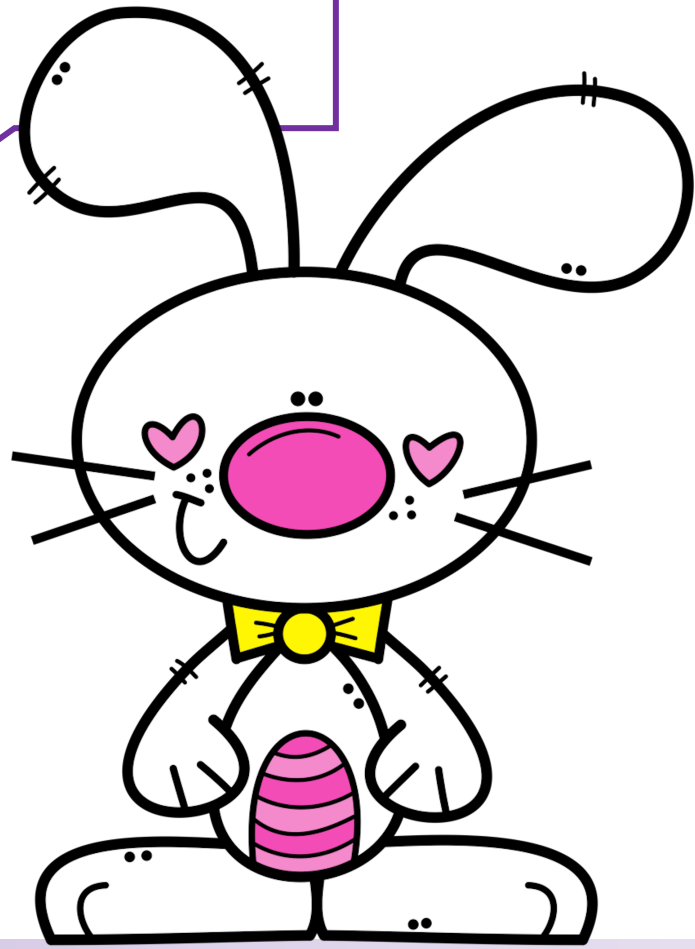

JufMich

8 – 7 = 1

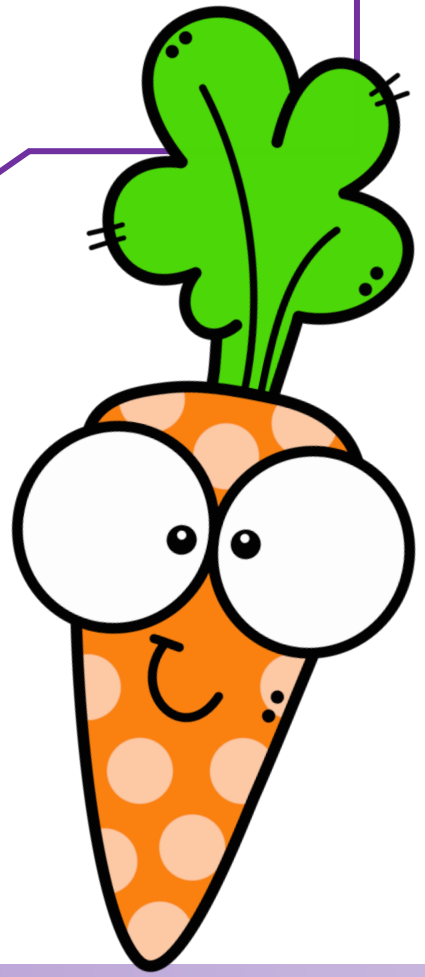

9 – 8 = 2

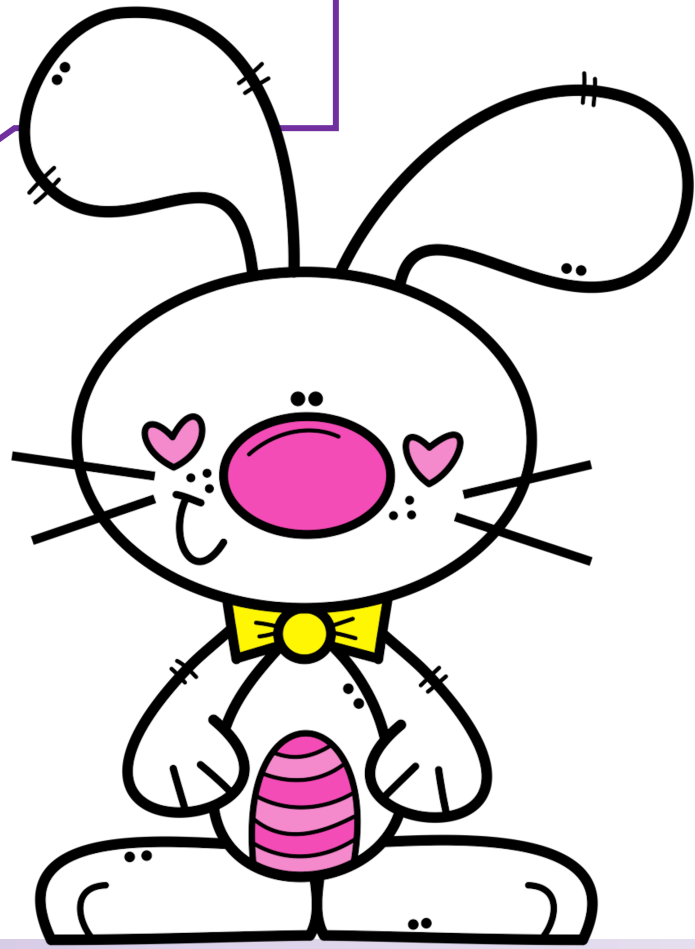

JufMich

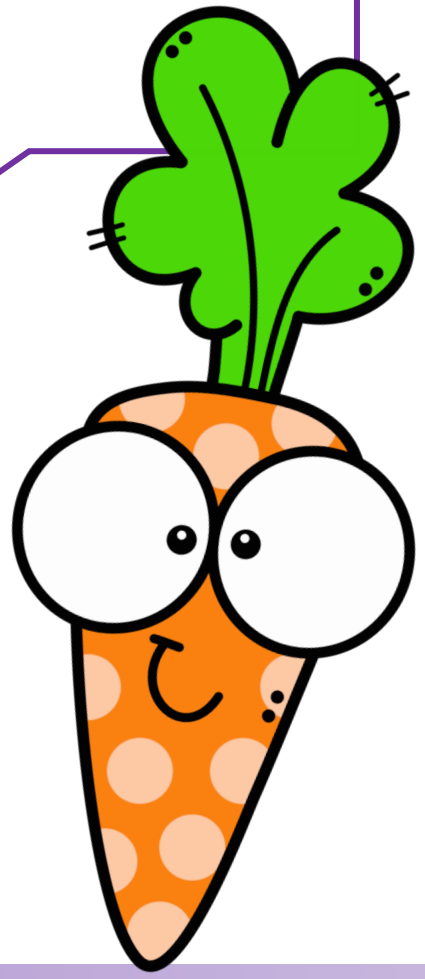

3 + 7 = 10

10 - 3 = 6

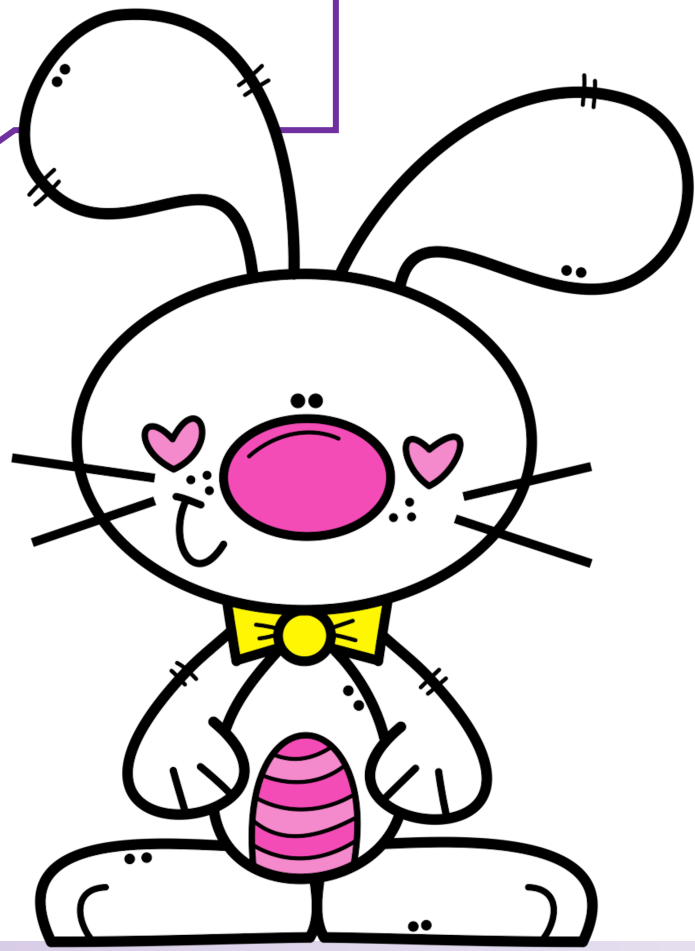

JufMich

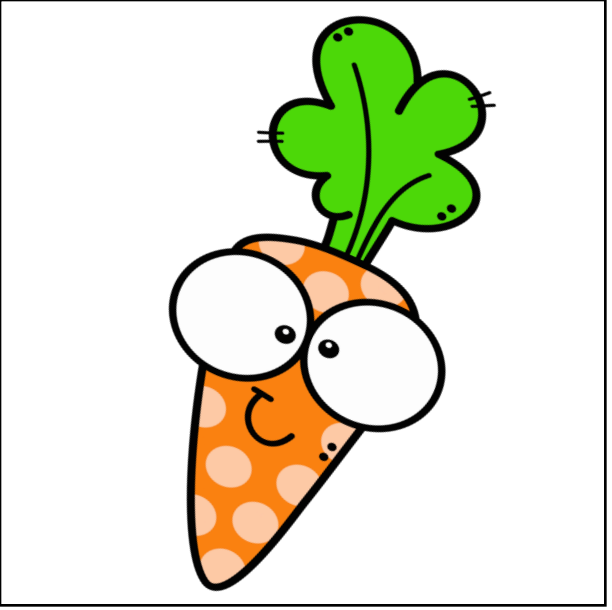
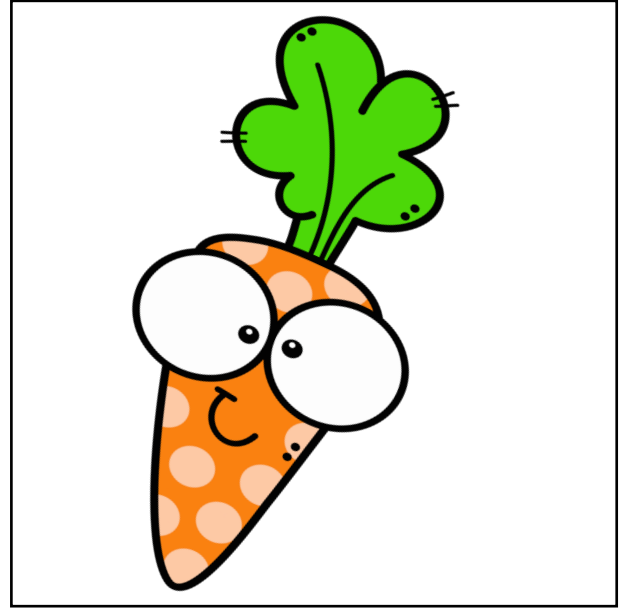
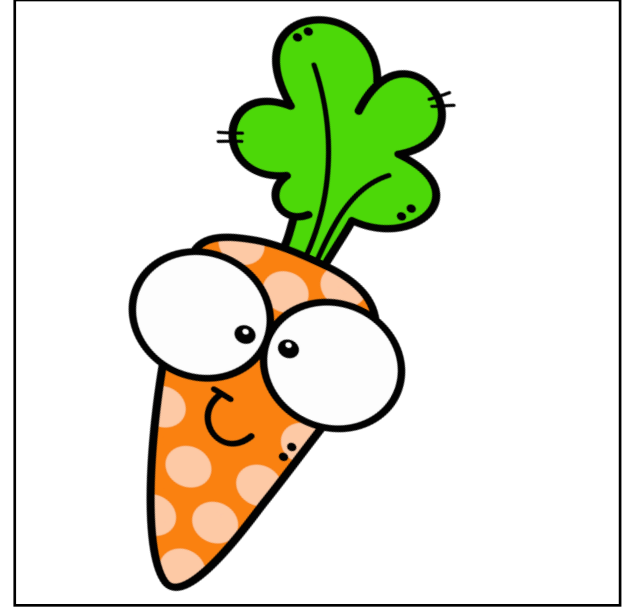
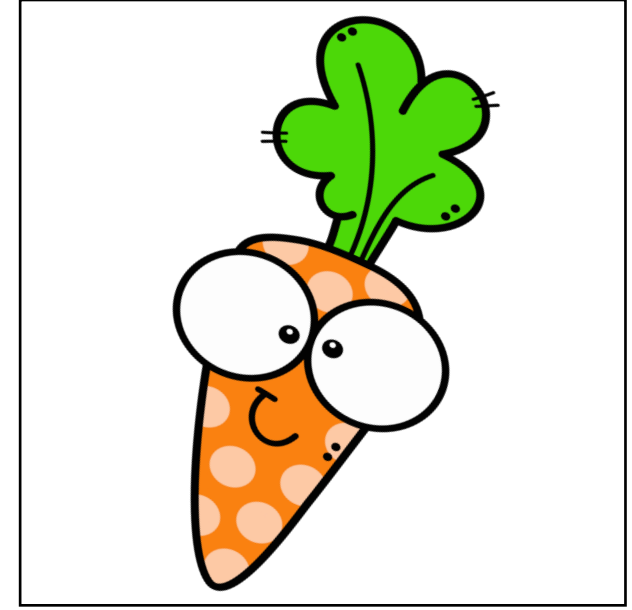
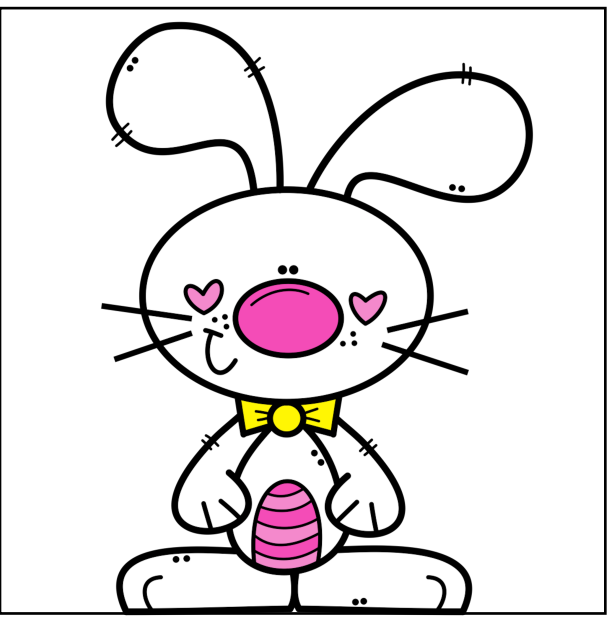
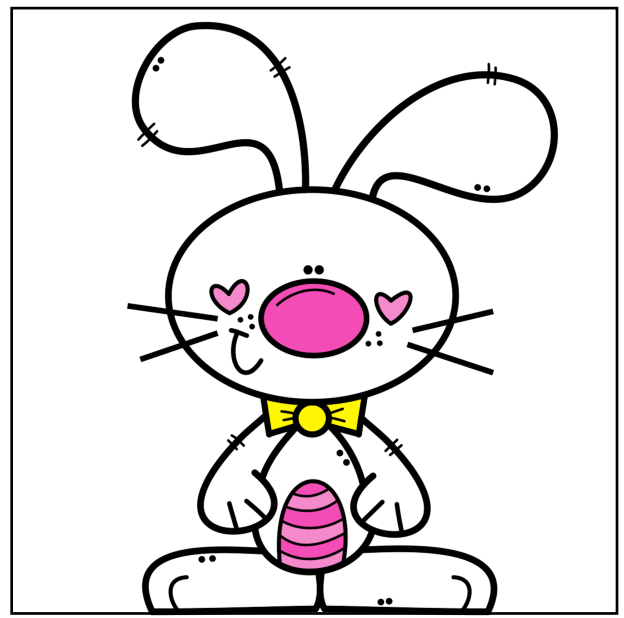
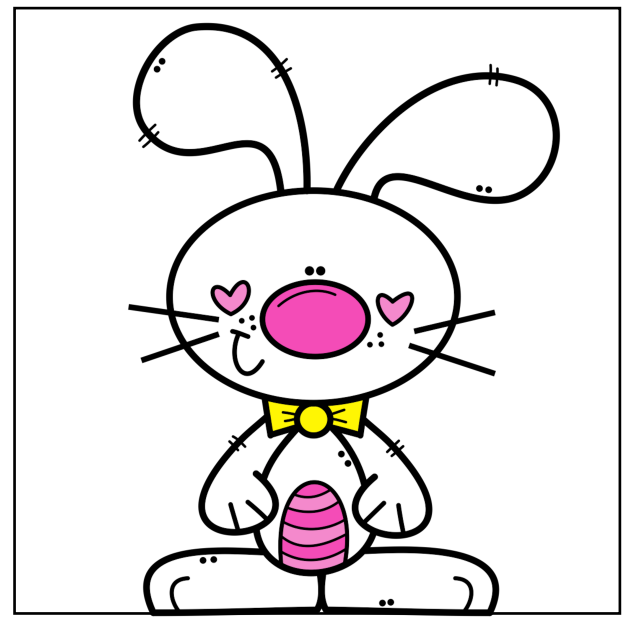
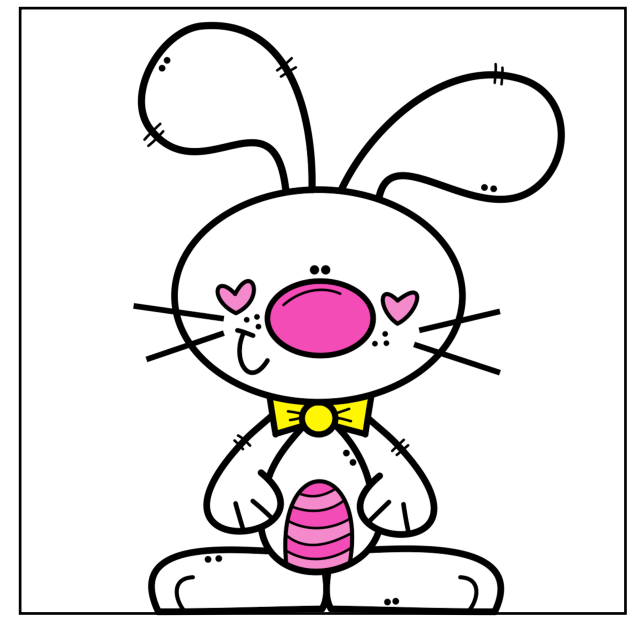
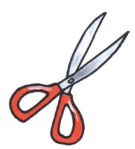