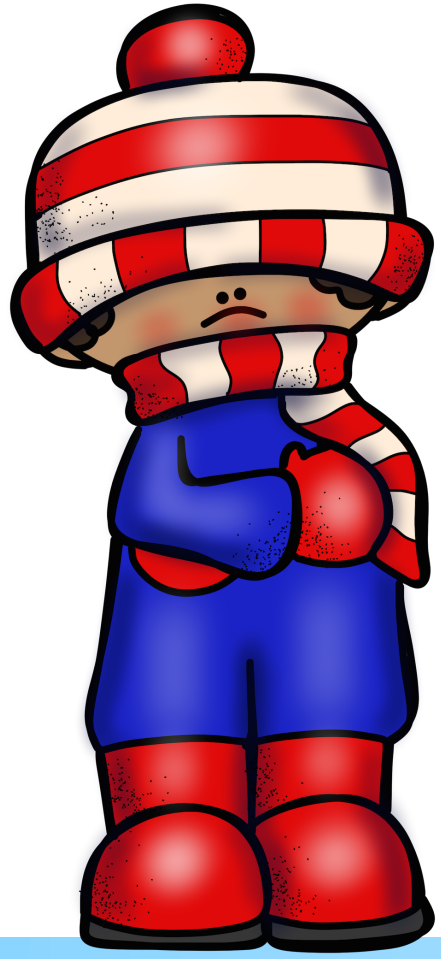

Welke som klopt?

Gebruik het kaartje

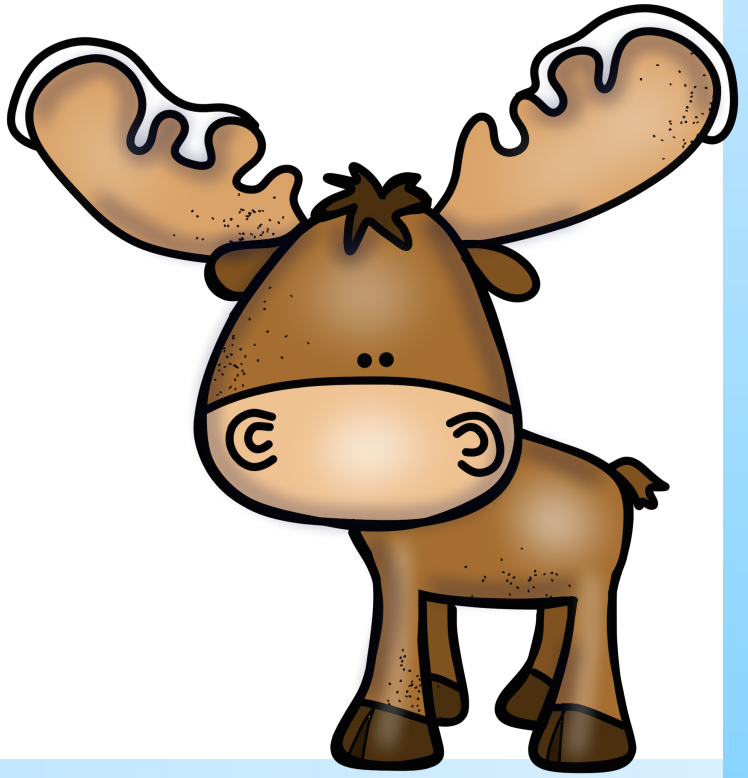

3 + 5 = 8

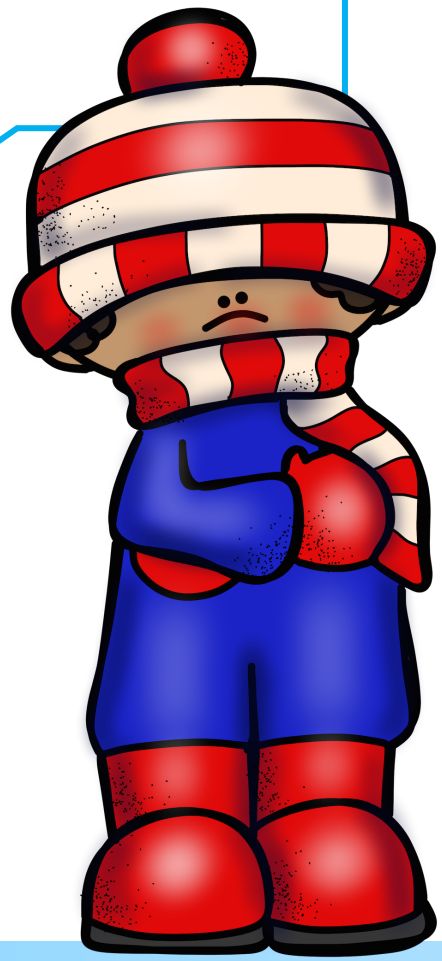

2 + 7 = 8

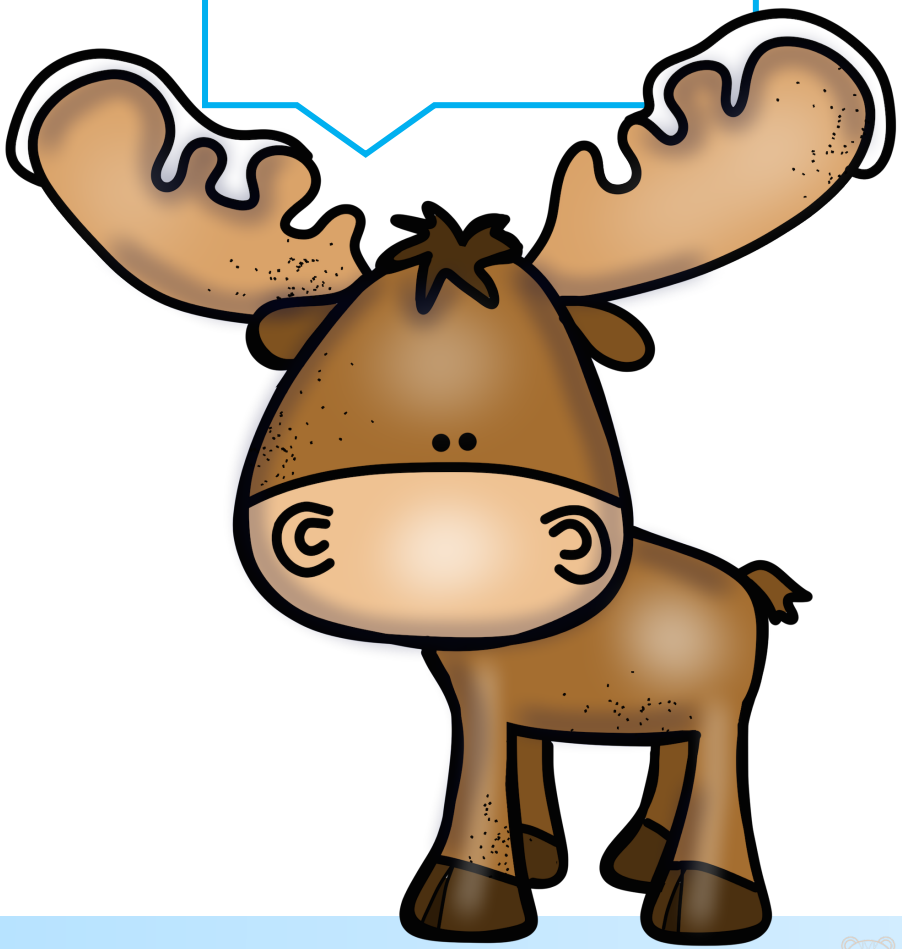

JufMich

6 – 3 = 4

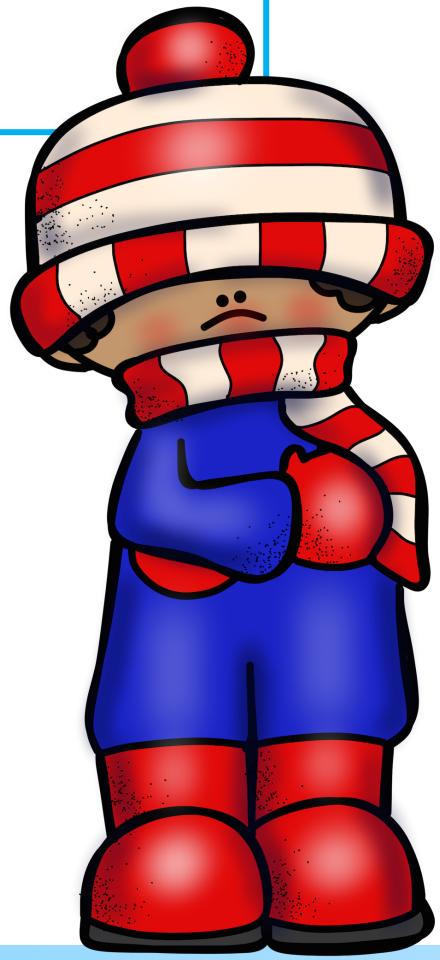

10 – 4 = 6

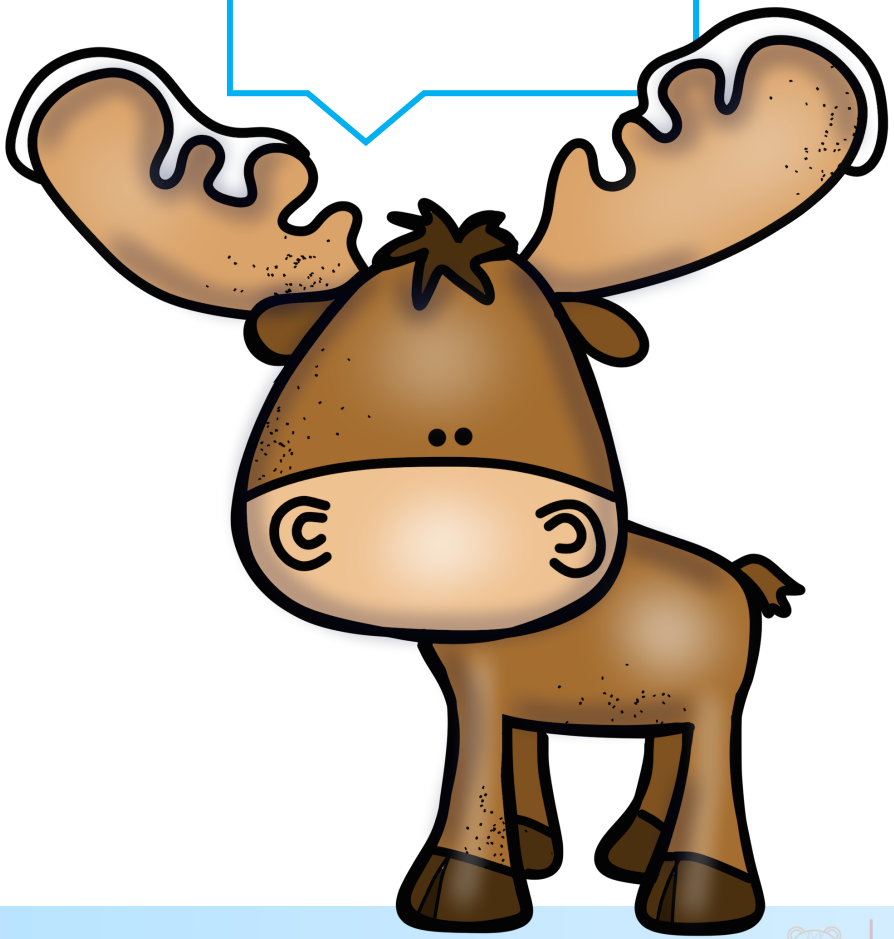

JufMich

3 + 2 = 6

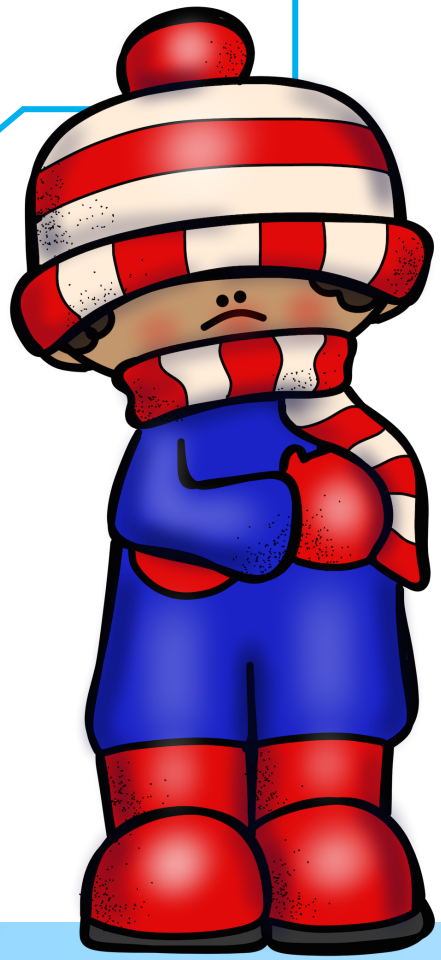

1 + 9 = 10

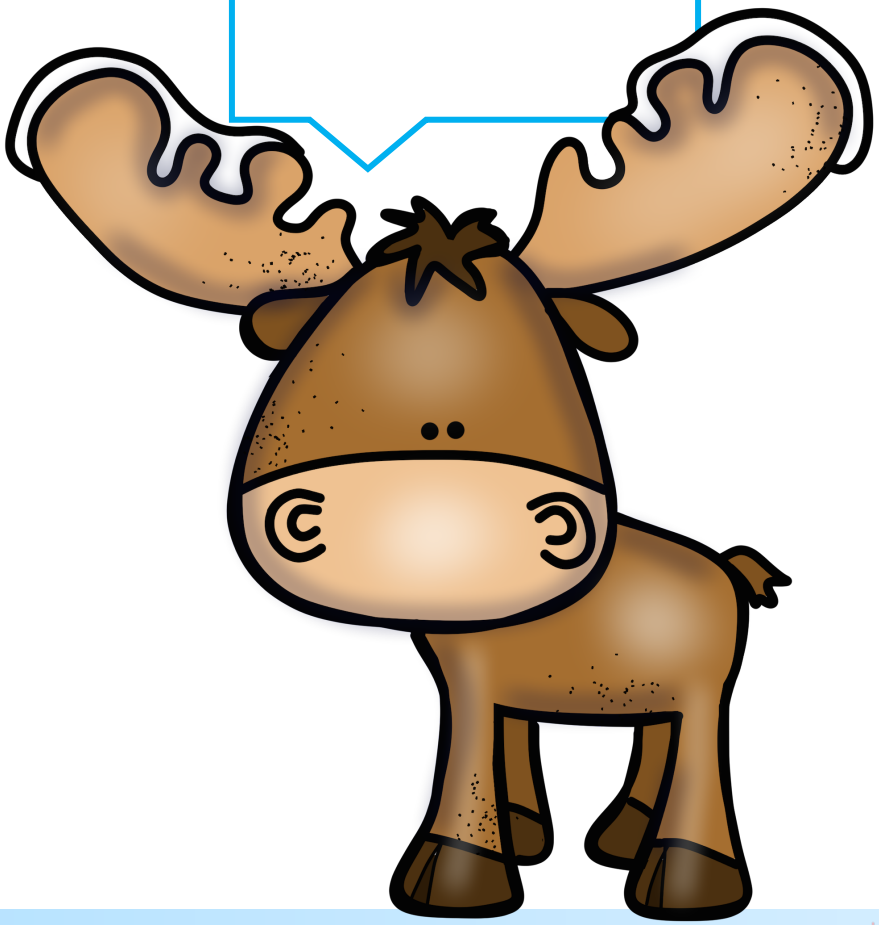

JufMich

9 – 7 = 1

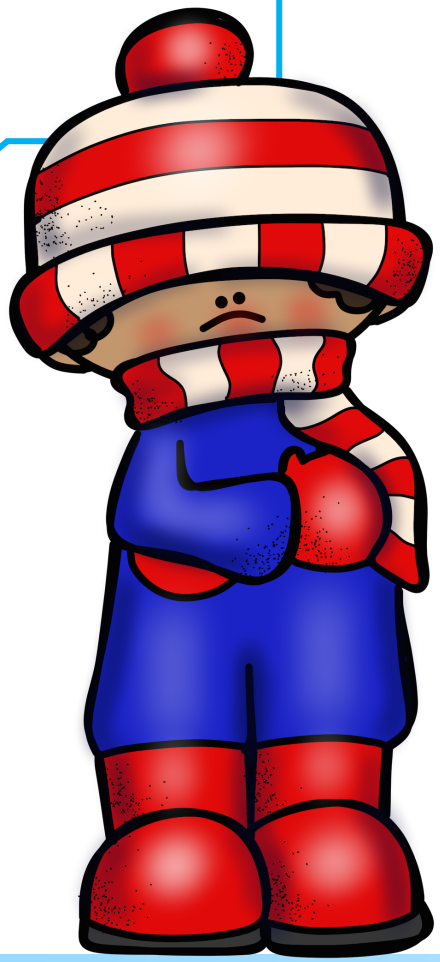

8 – 4 = 4

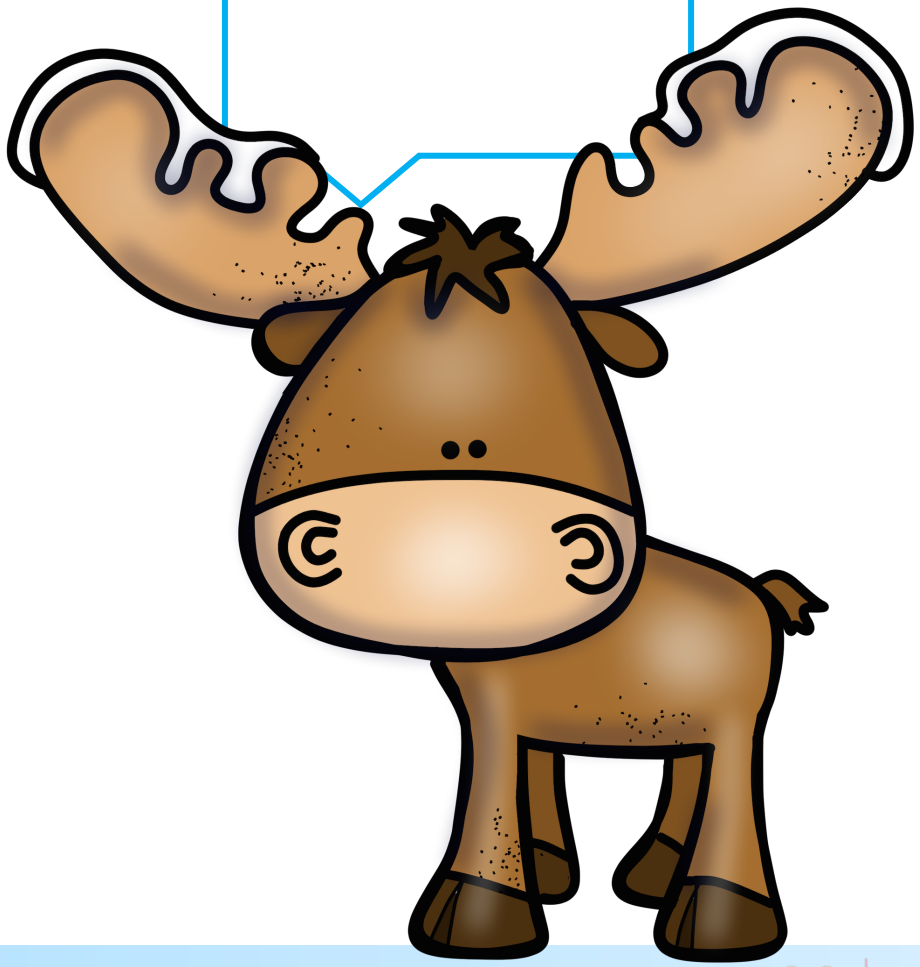

JufMich

5 + 5 = 10

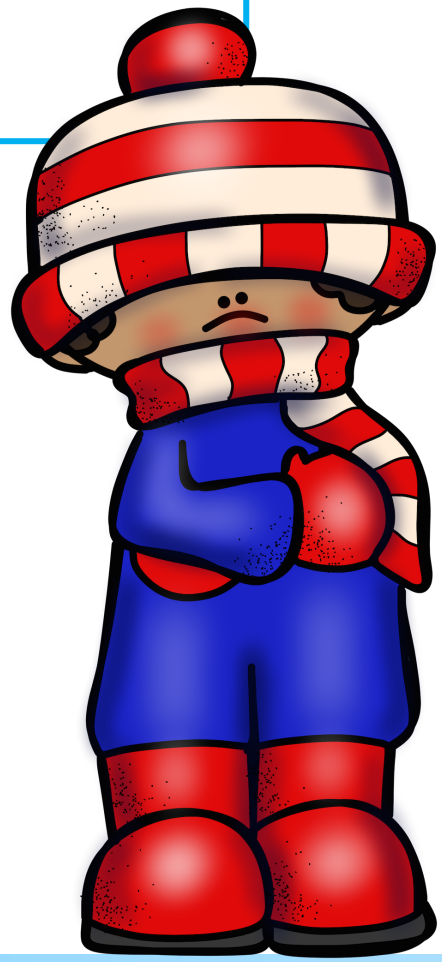

3 + 6 = 10

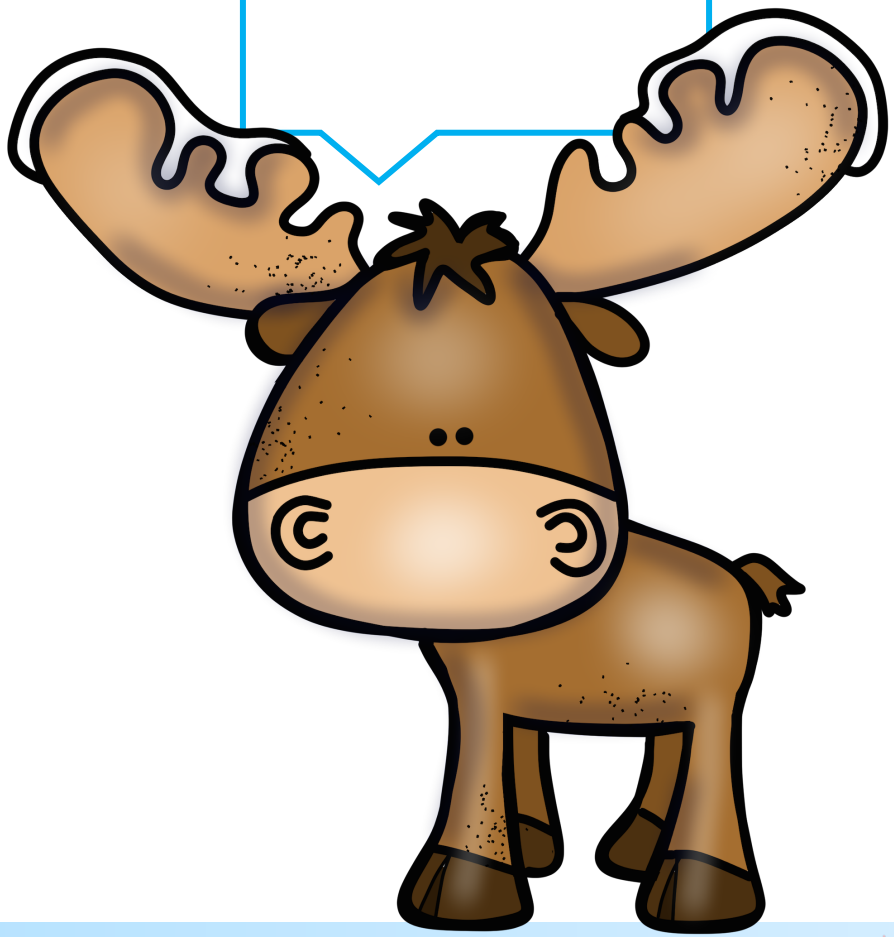

JufMich

2 + 4 = 7

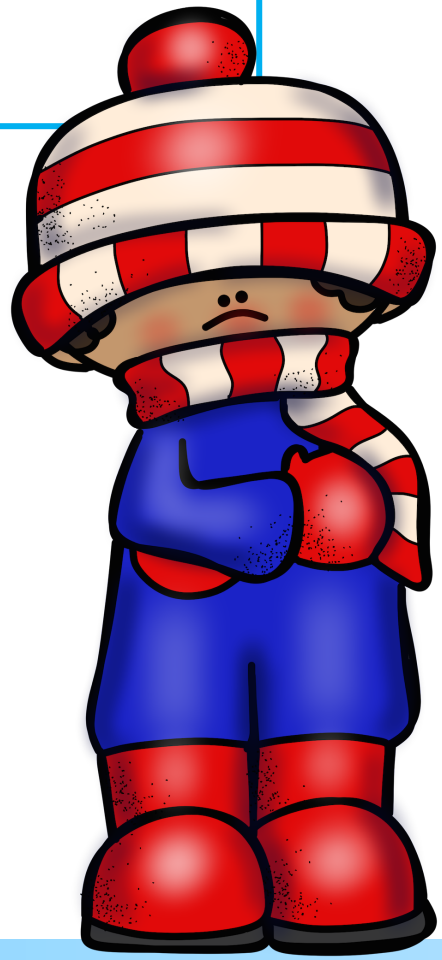

3 + 6 = 9

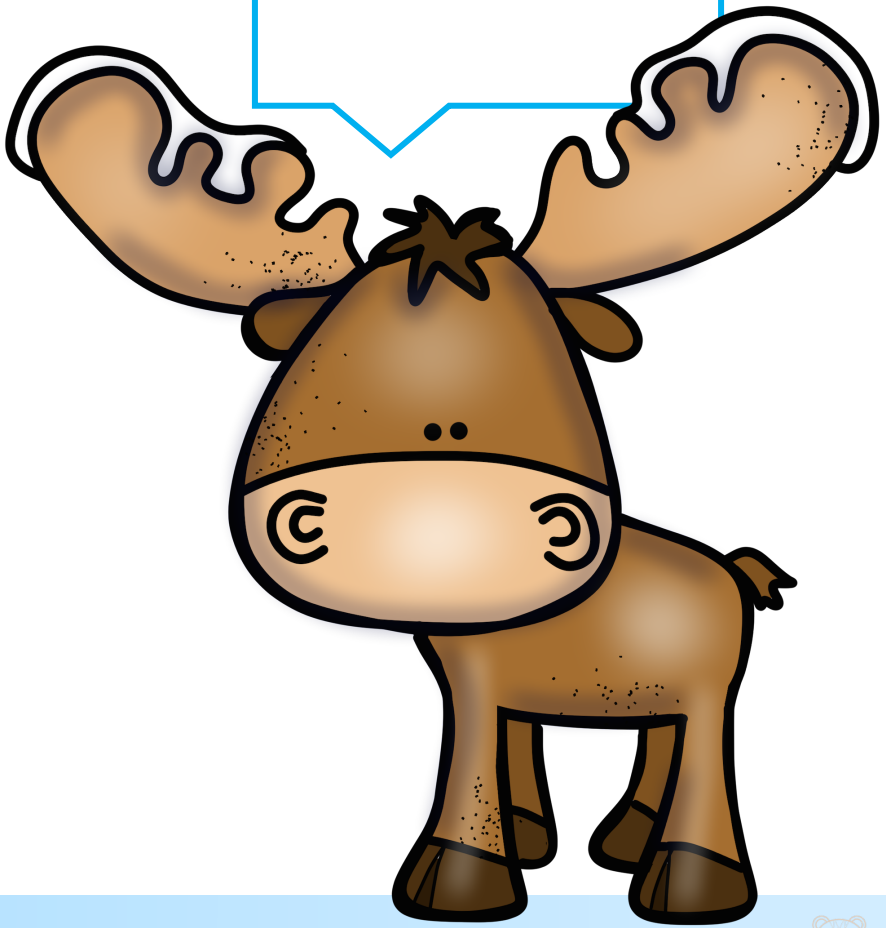

JufMich

9 – 8 = 2

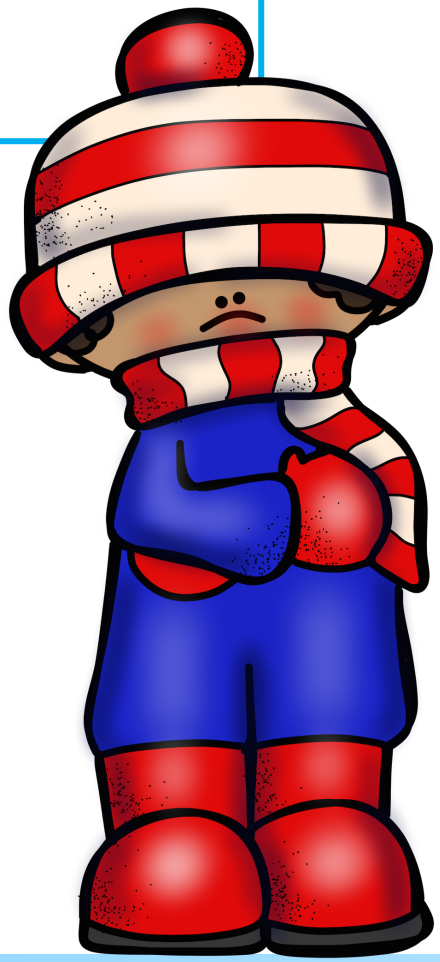

9 – 7 = 2

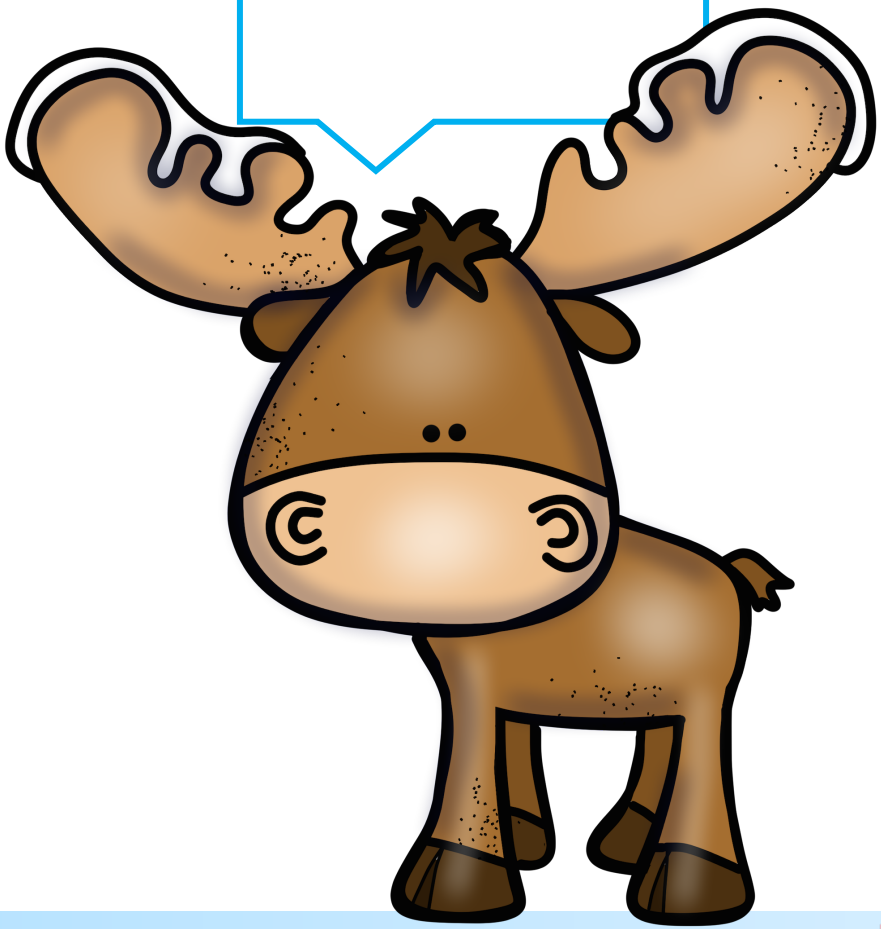

JufMich

5 – 5 = 1

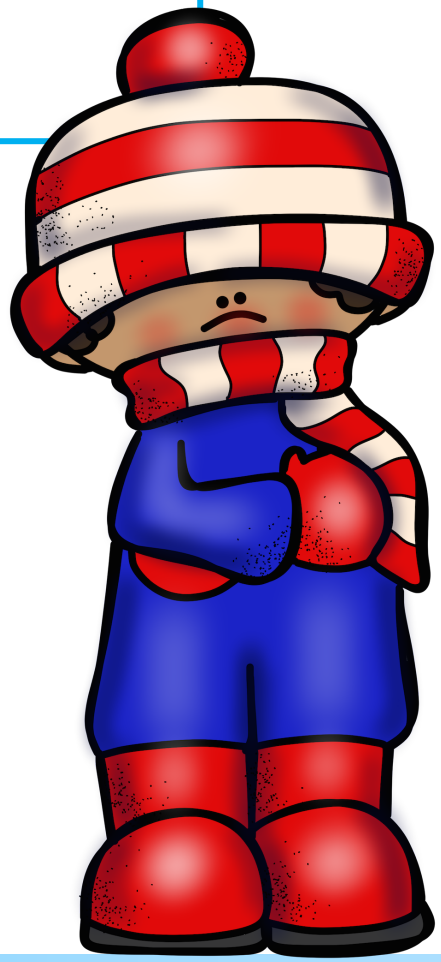

5 – 4 = 1

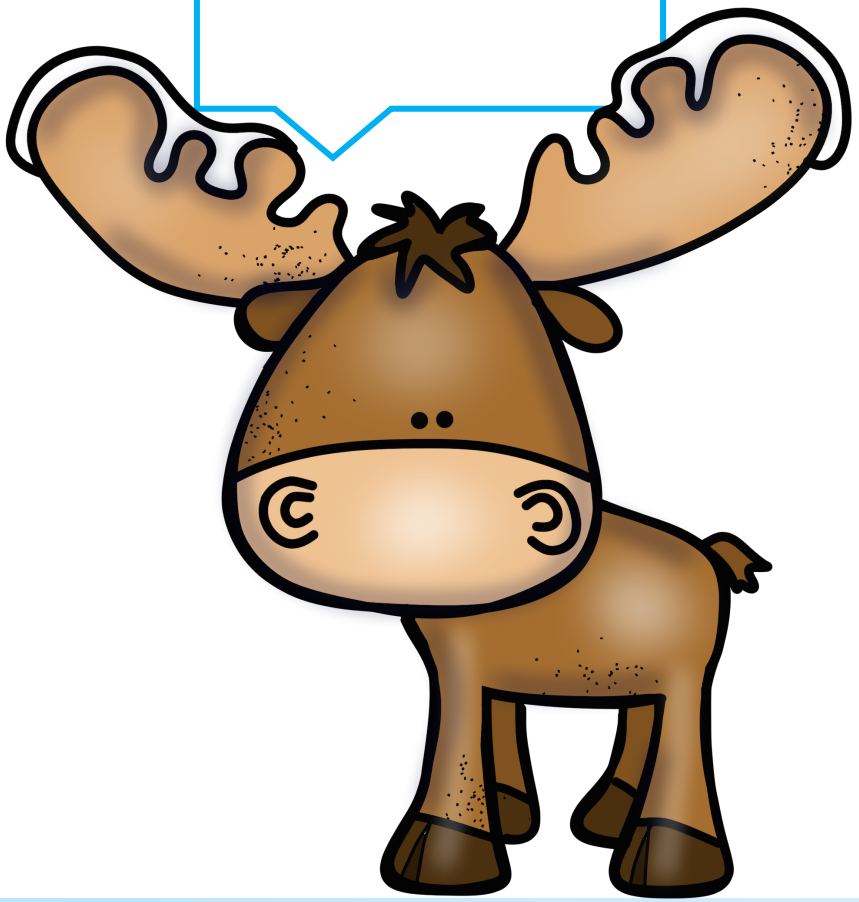

JufMich

10 – 6 = 3

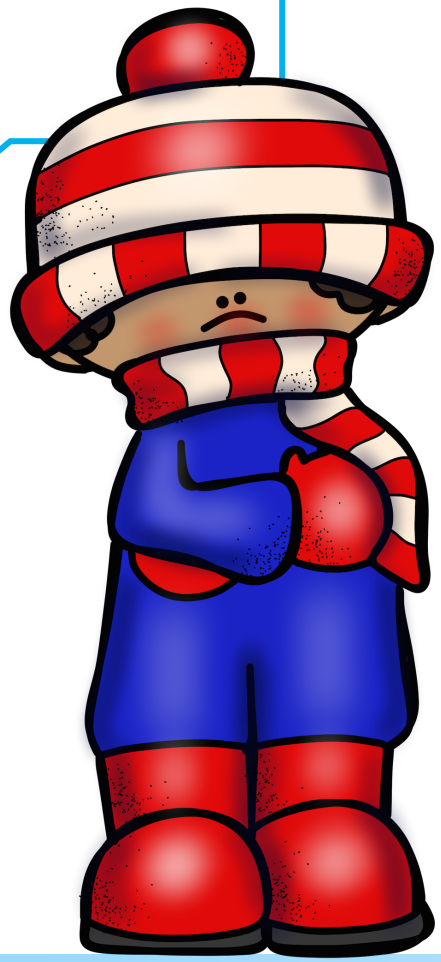

10 – 7 = 3

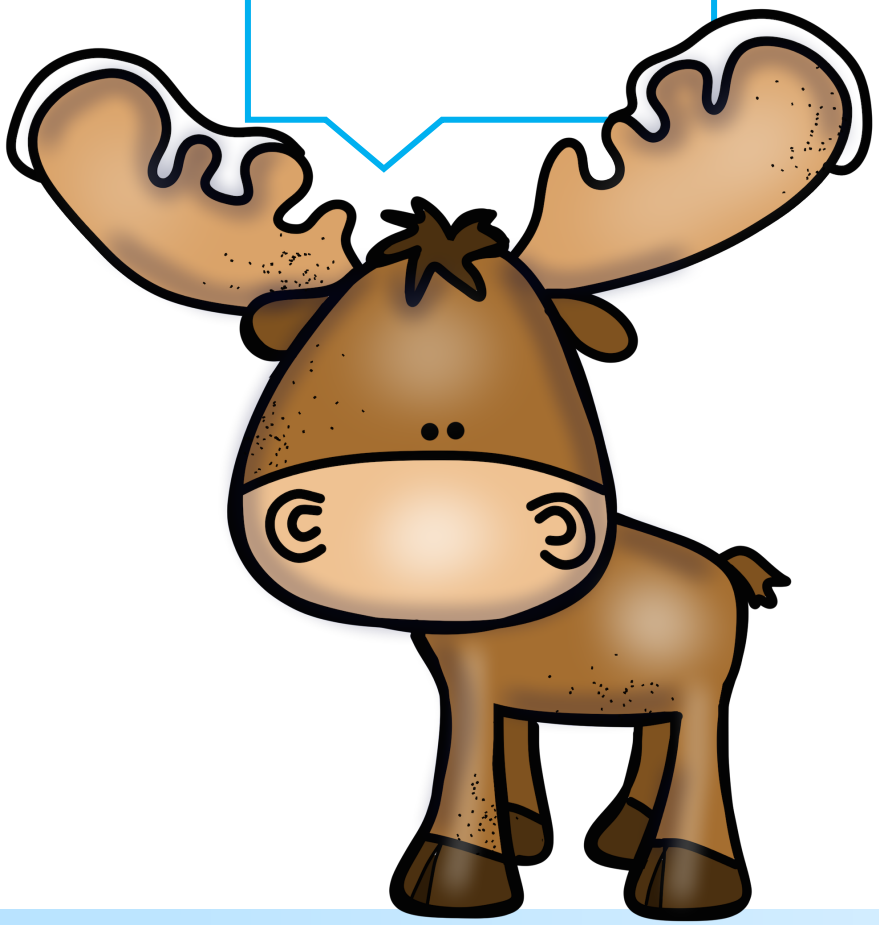

JufMich

2 + 8 = 10

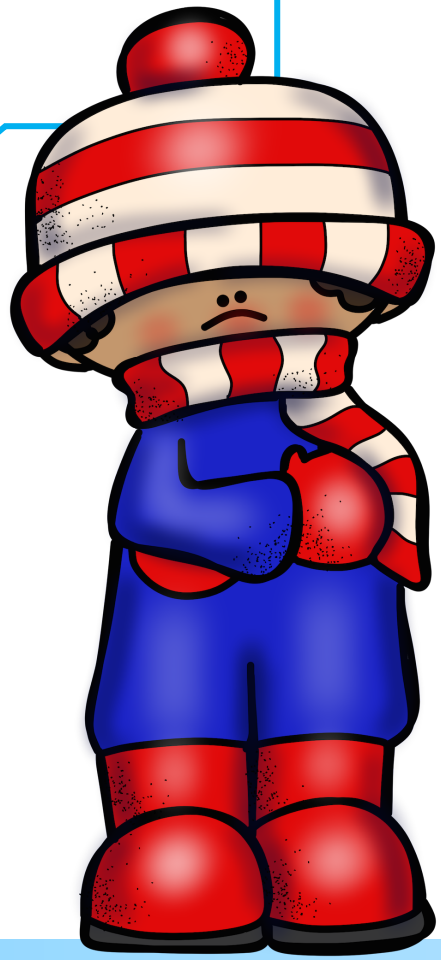

4 + 5 = 8

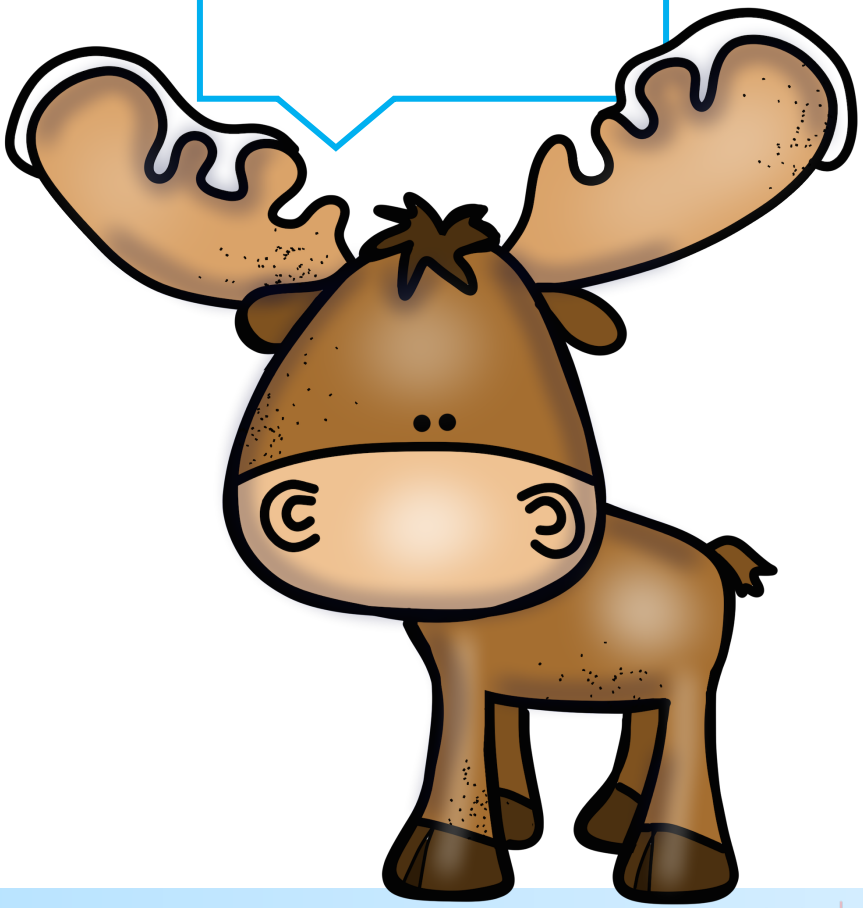

JufMich

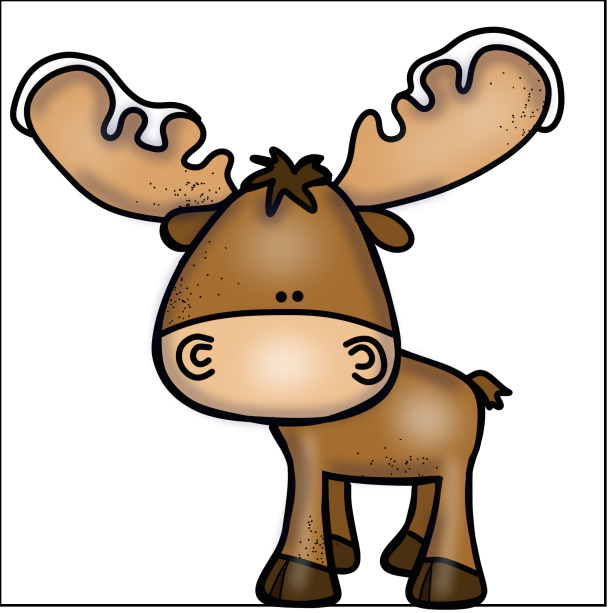
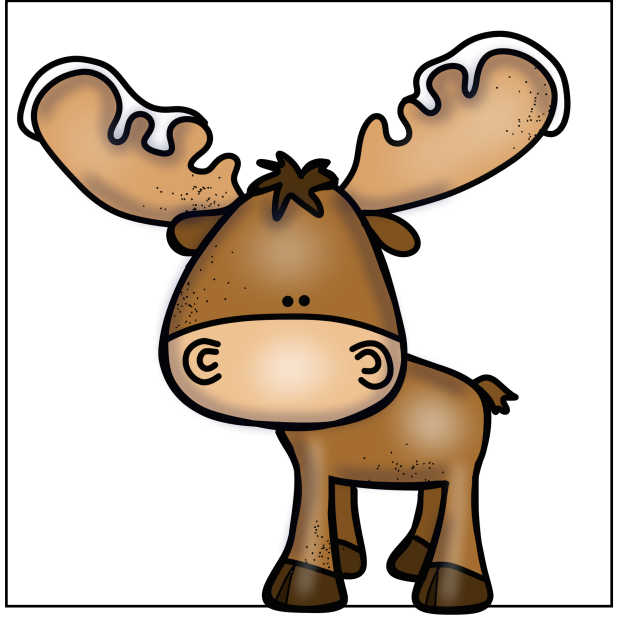
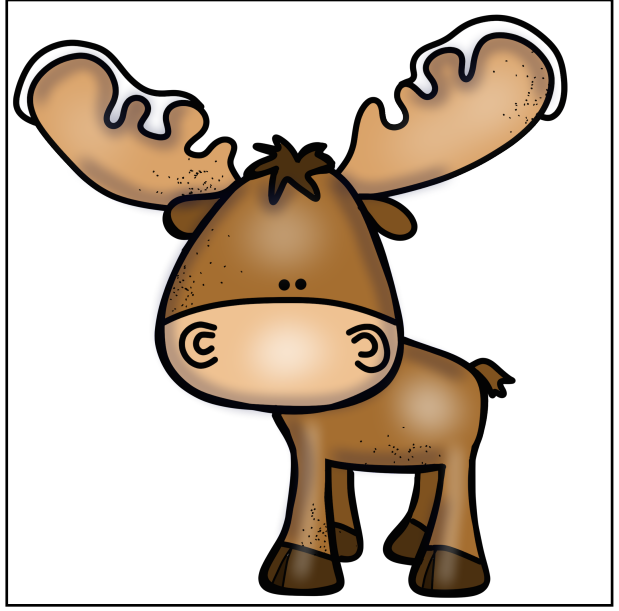
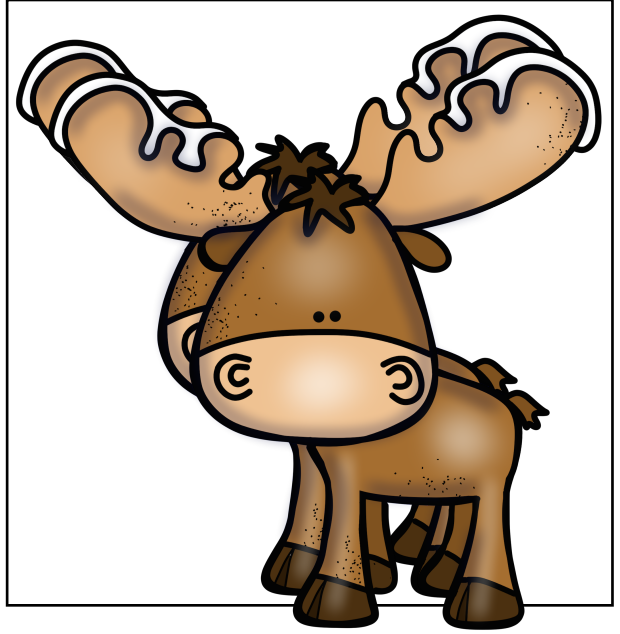
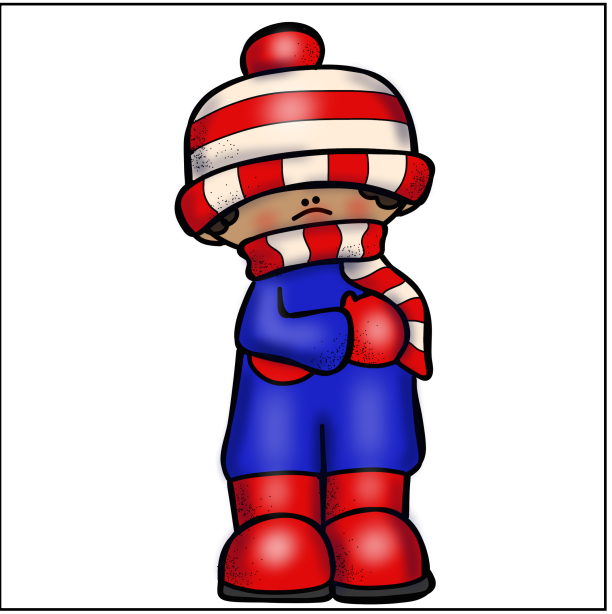
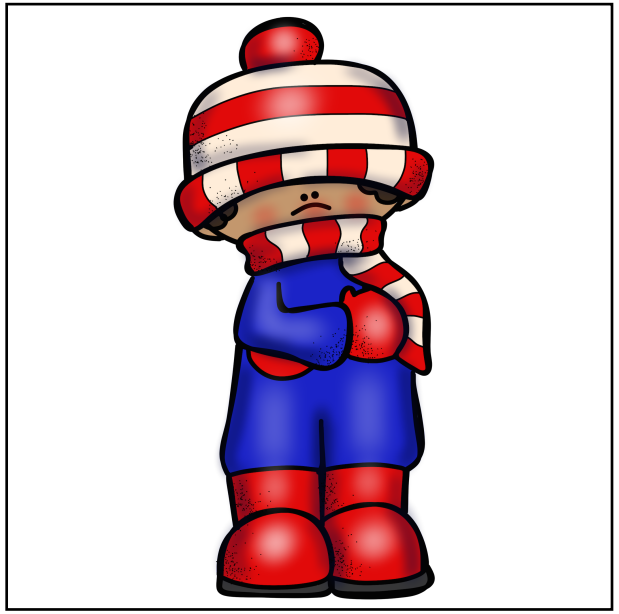
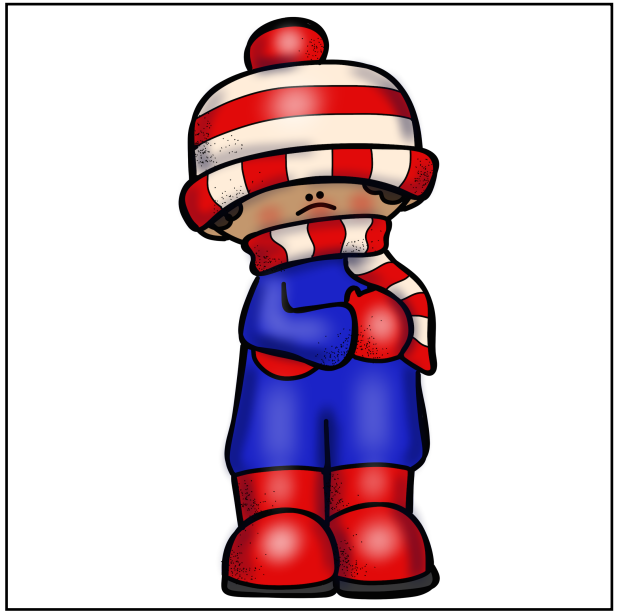
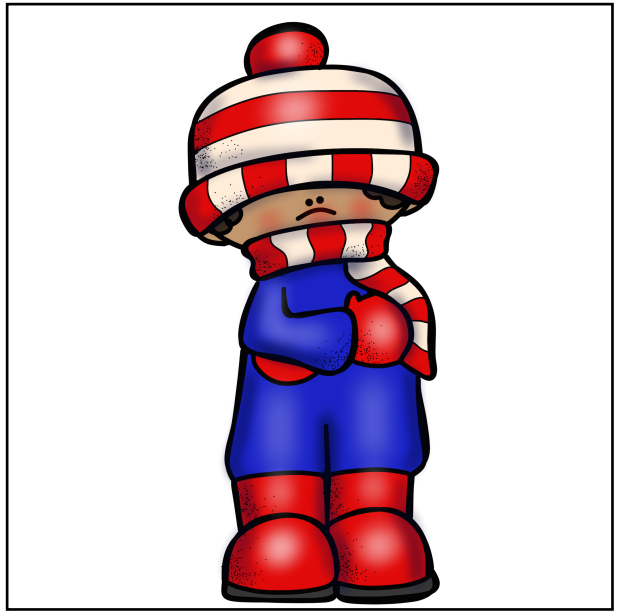