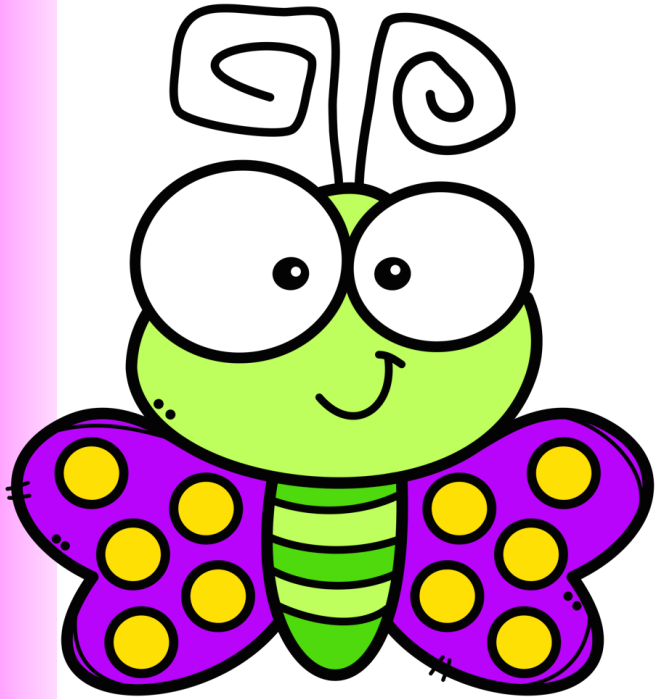

Welke som klopt?

Gebruik het kaartje

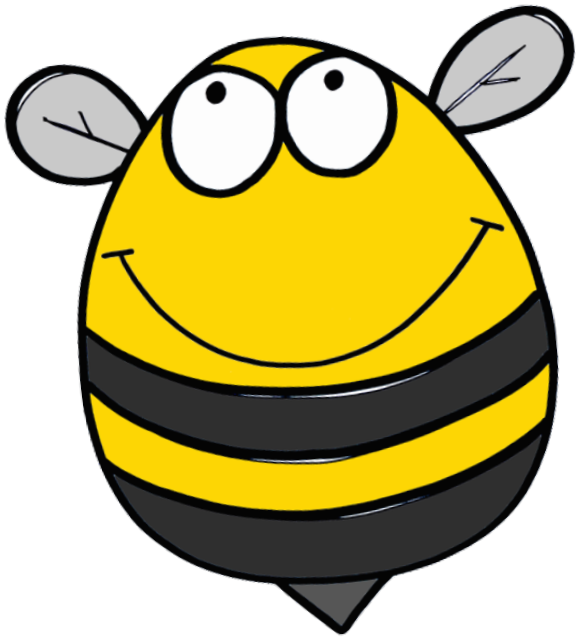

13 + 5 = 17

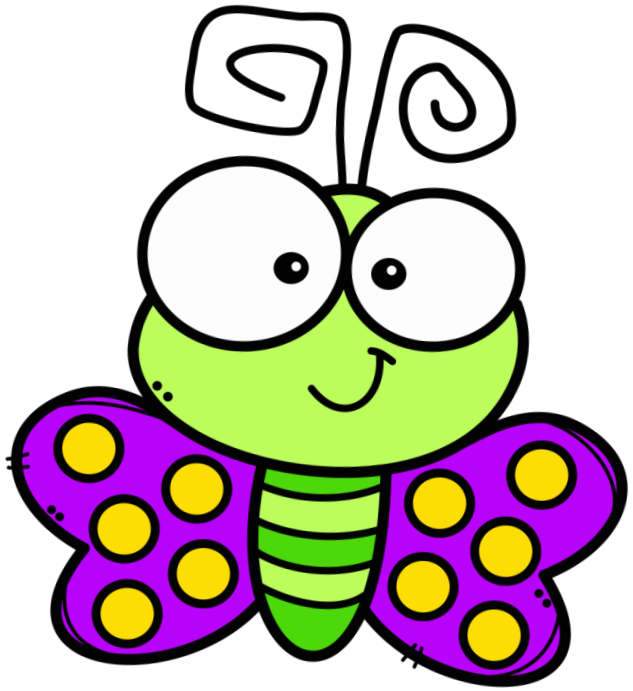

12 + 4 = 16

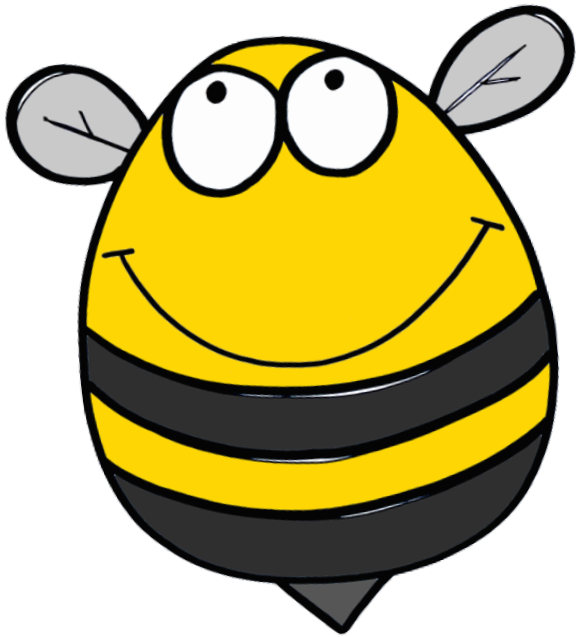

JufMich

16 + 4 = 20

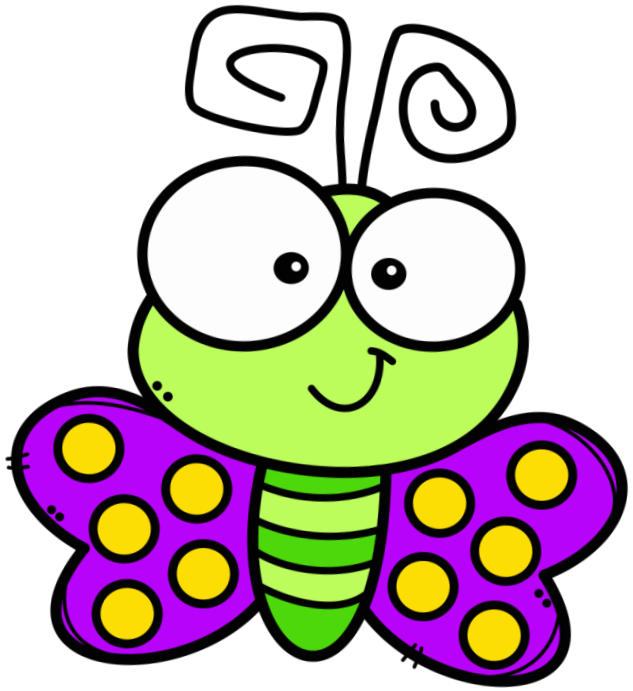

16 + 3 = 20

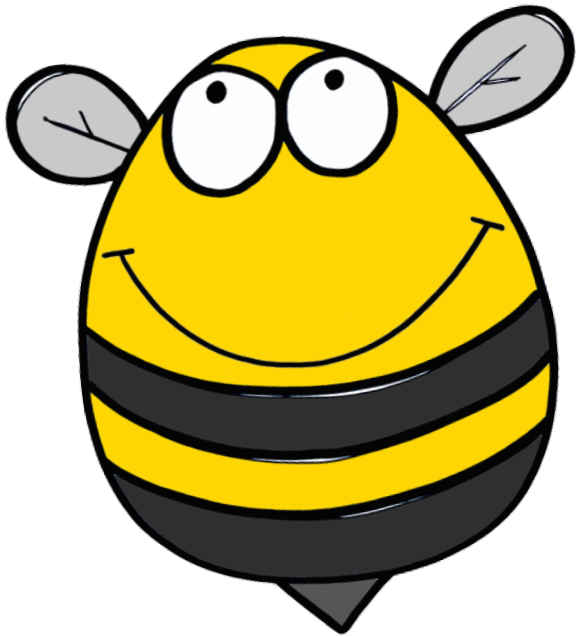

JufMich

19 – 8 = 12

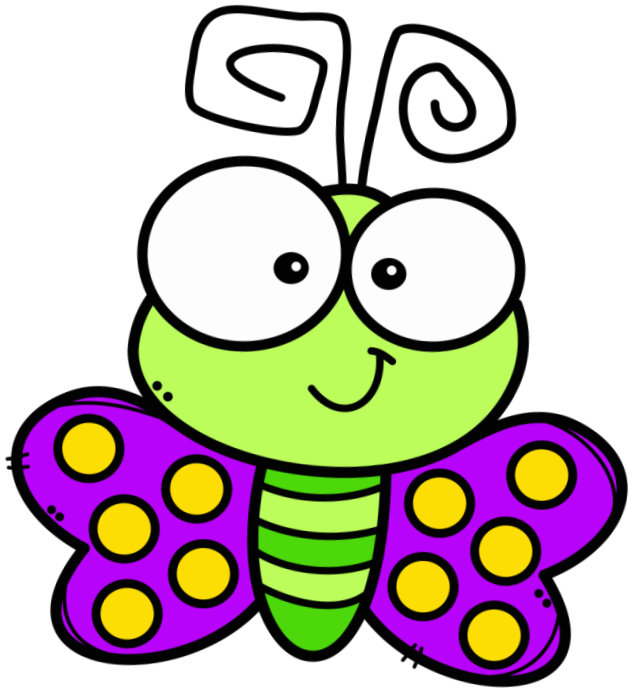

19 – 8 = 11

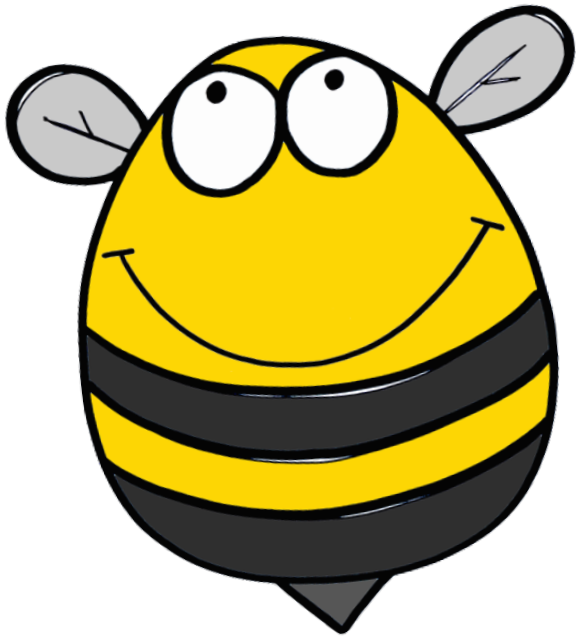

JufMich

12 + 7 = 19

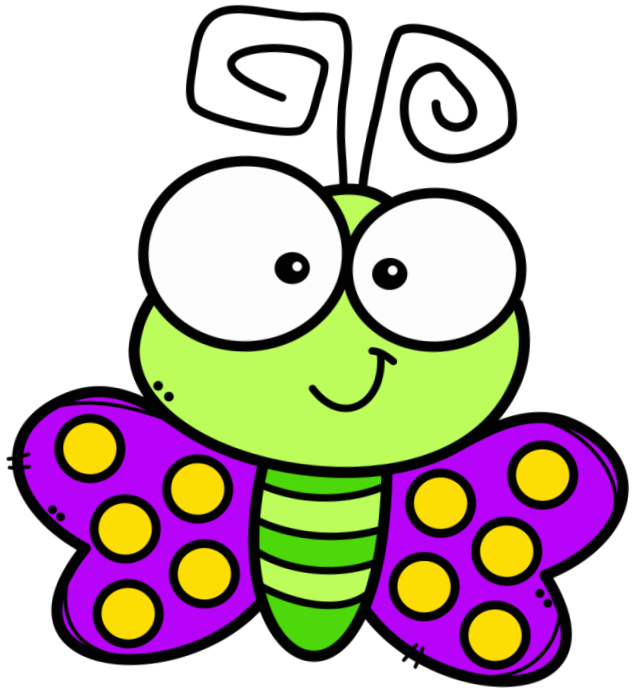

12 + 4 = 15

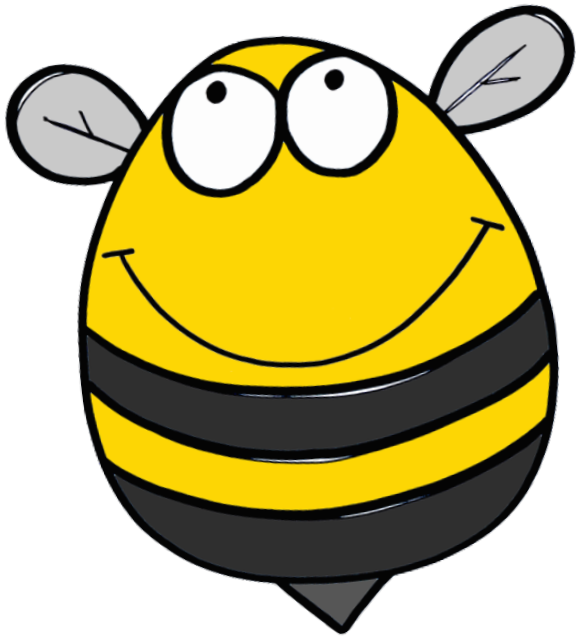

JufMich

16 – 5 = 10

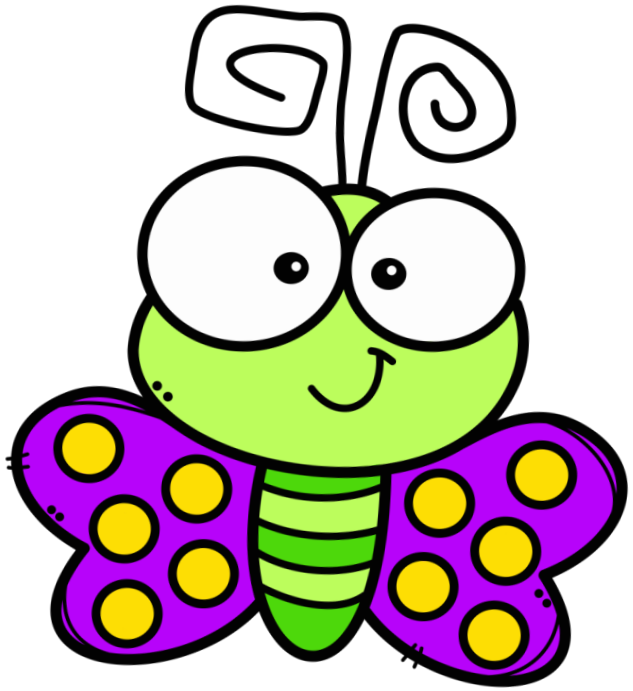

15 – 4 = 11

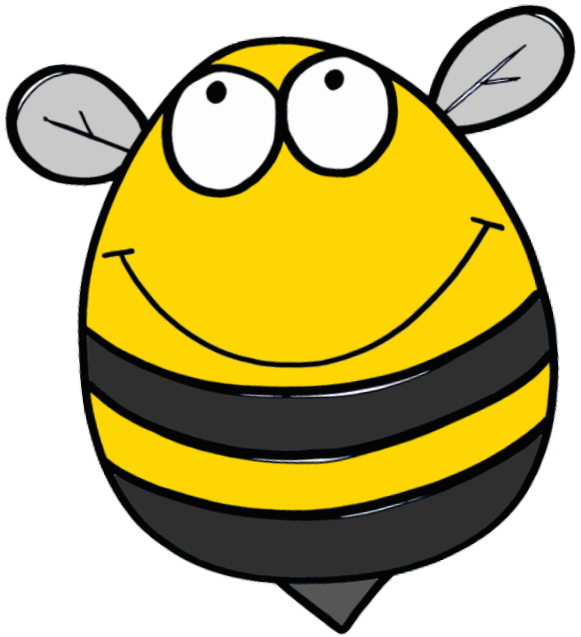

JufMich

11 + 6 = 17

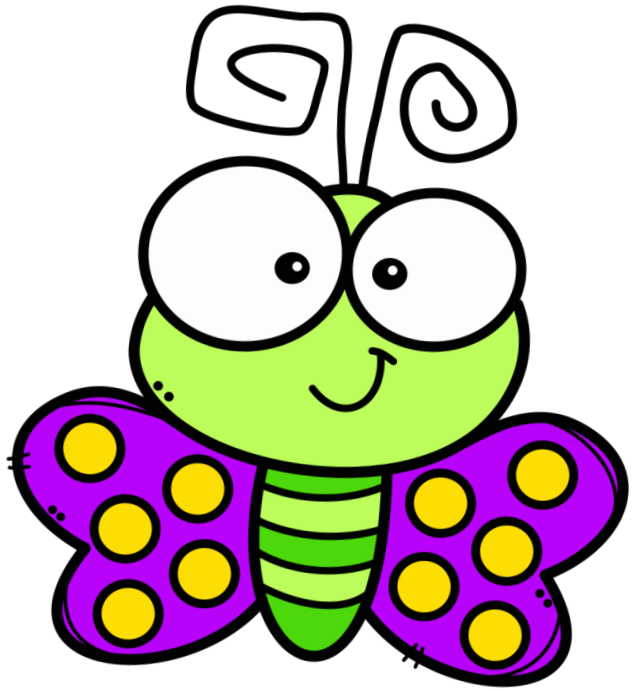

8 + 4 = 11

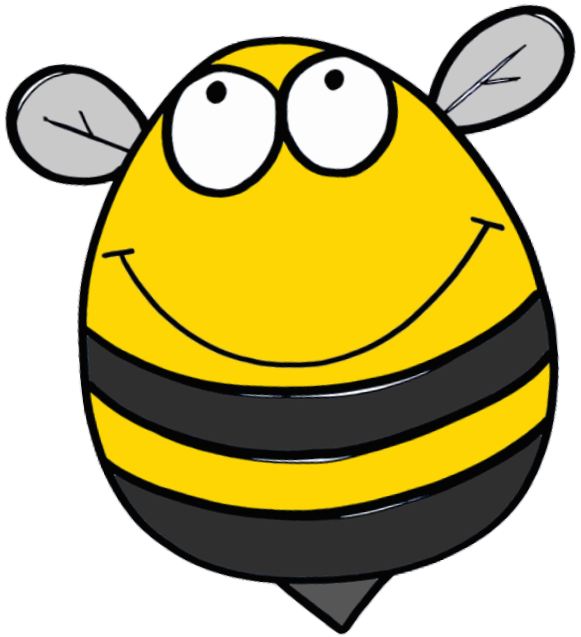

JufMich

12 - 5 = 8

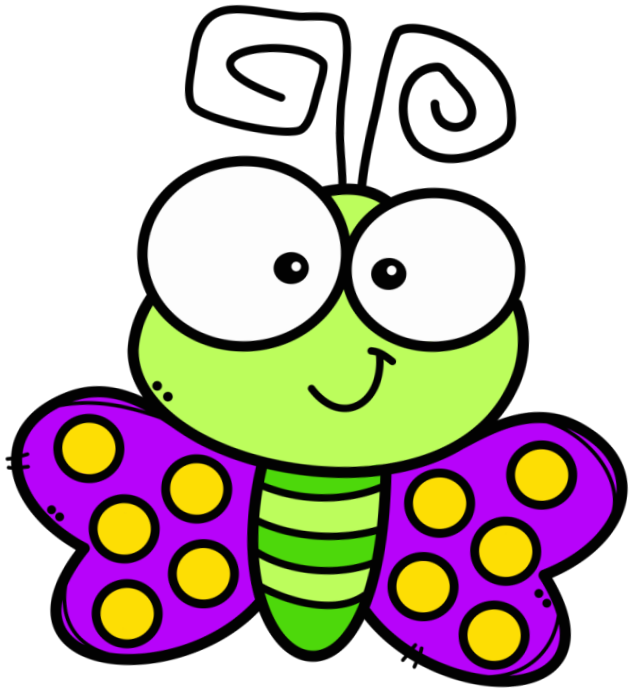

12 – 5 = 7

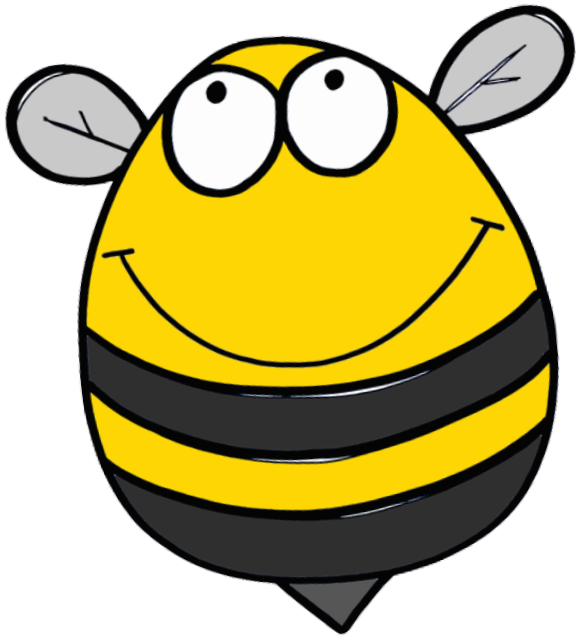

JufMich

13 – 4 = 8

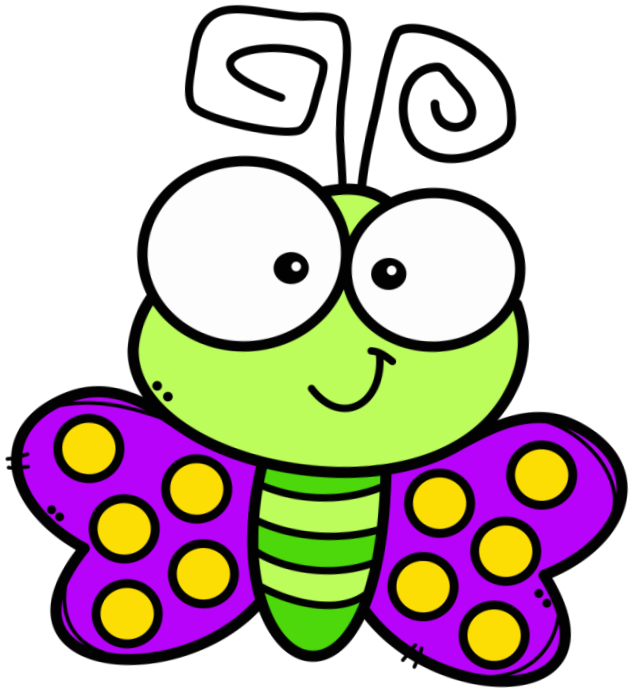

13 – 4 = 9

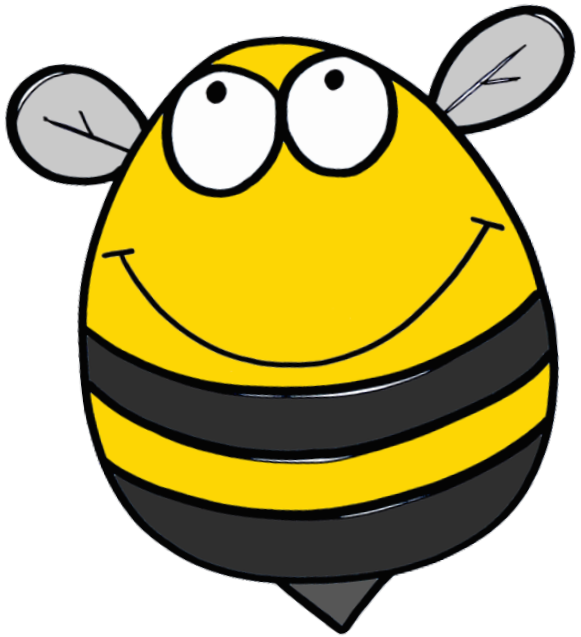

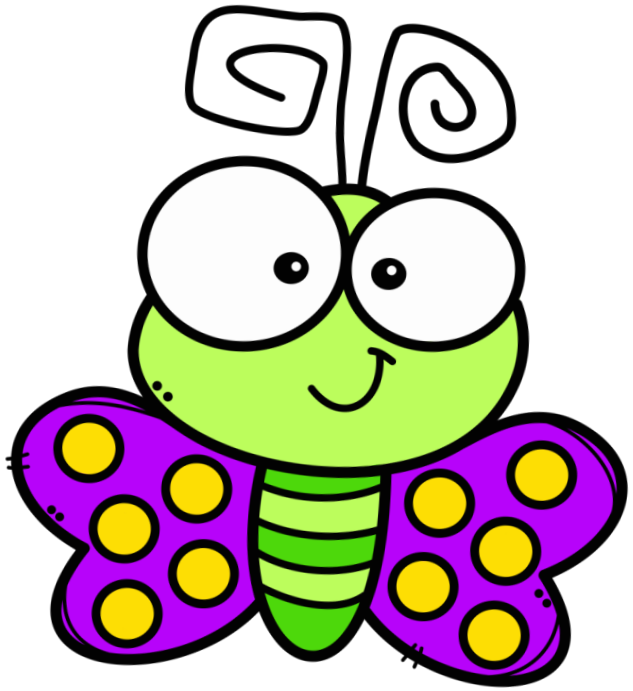

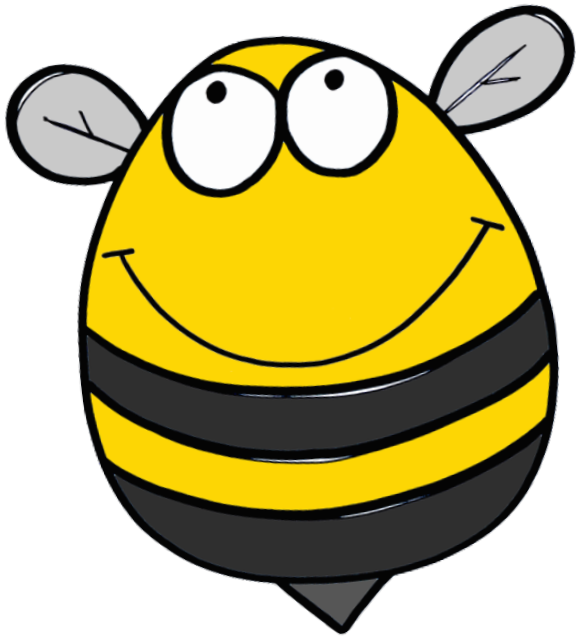

JufMich

17 – 4 = 13

17 – 4 = 14

JufMich

12 + 3 = 16

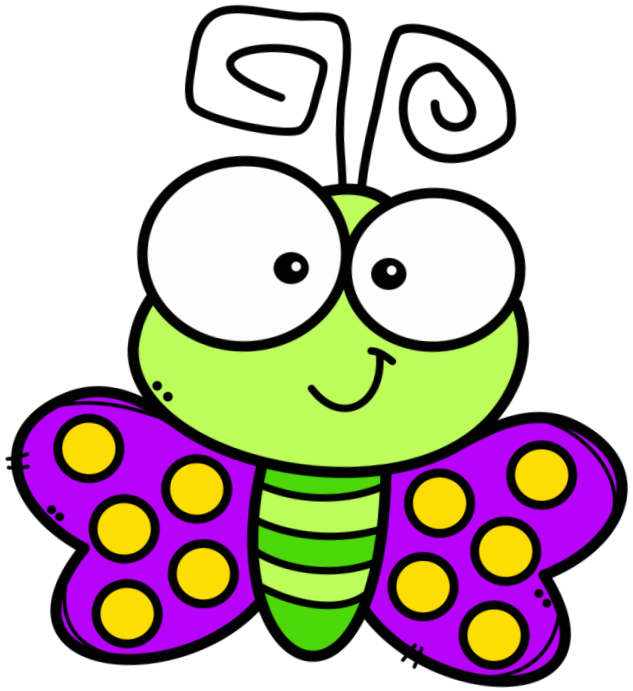

11 + 3 = 14

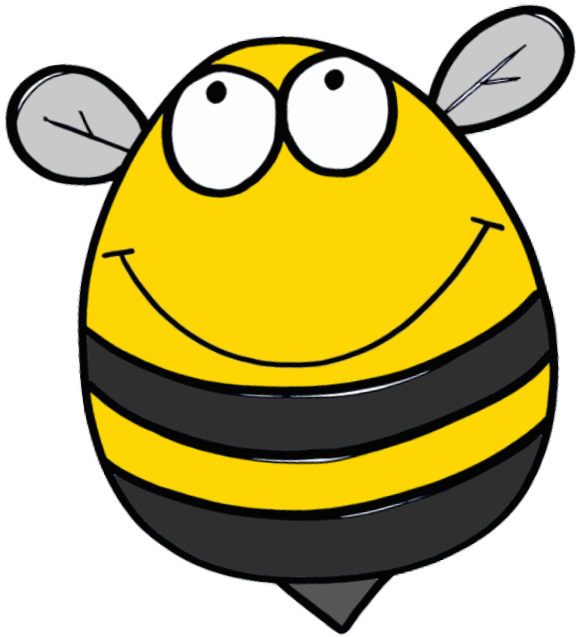

JufMich

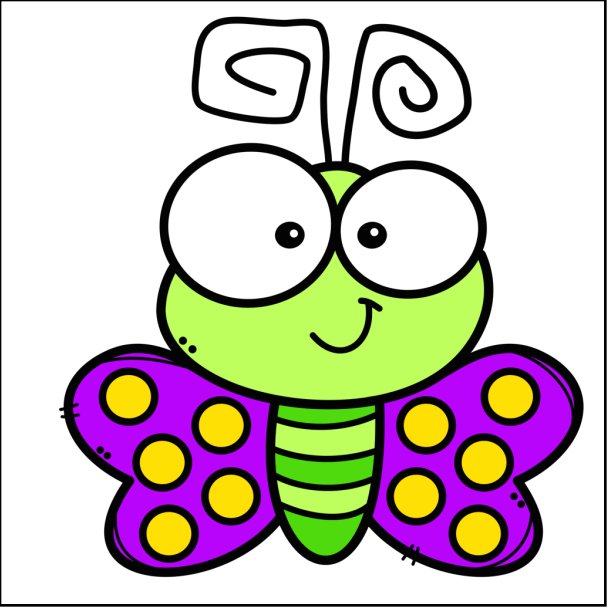
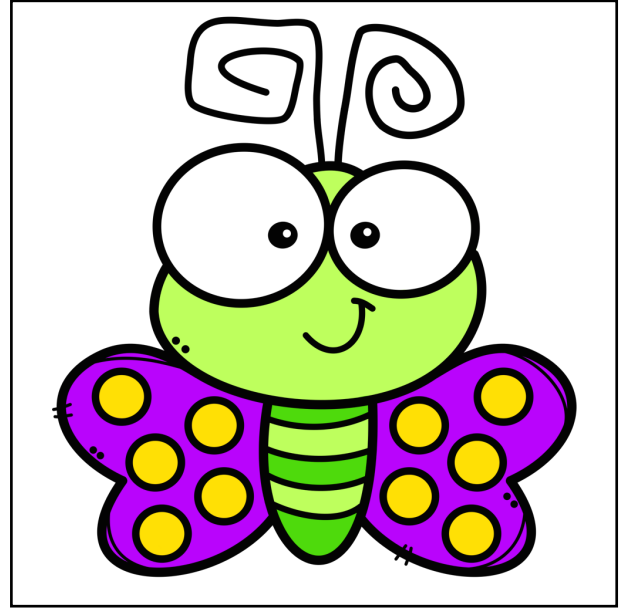
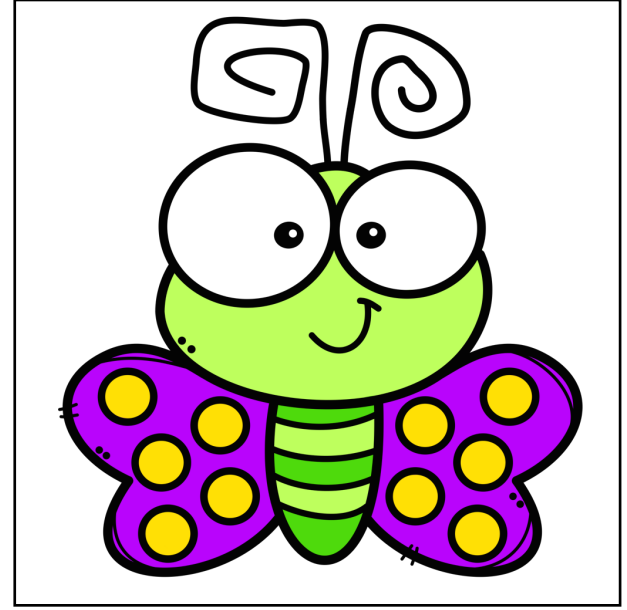
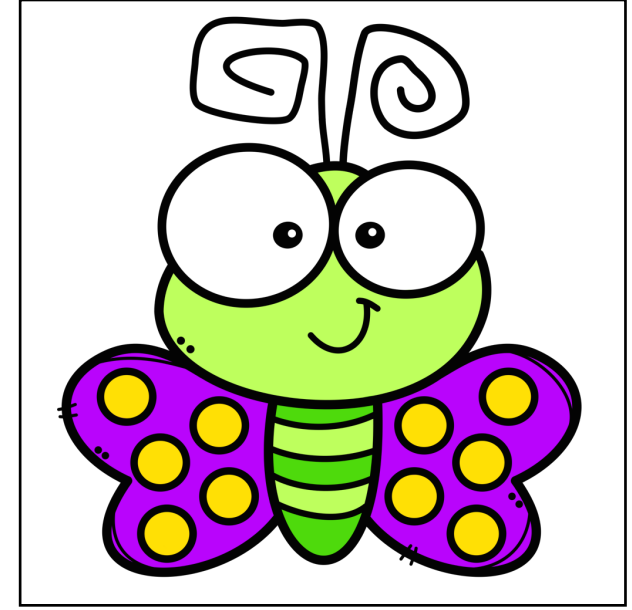
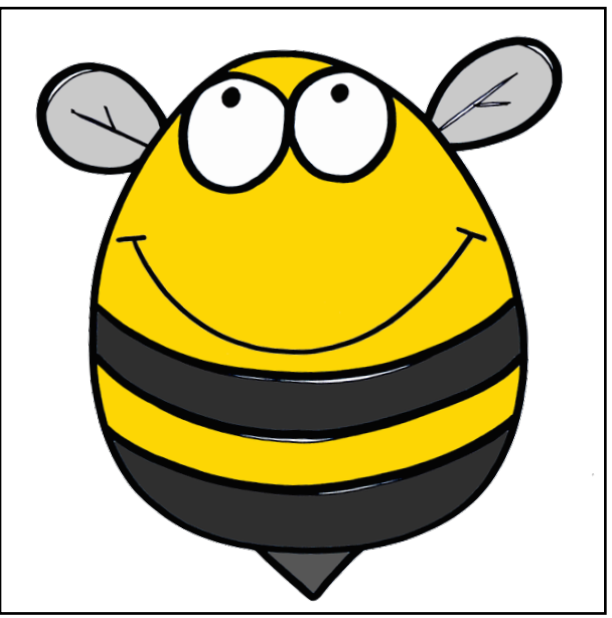
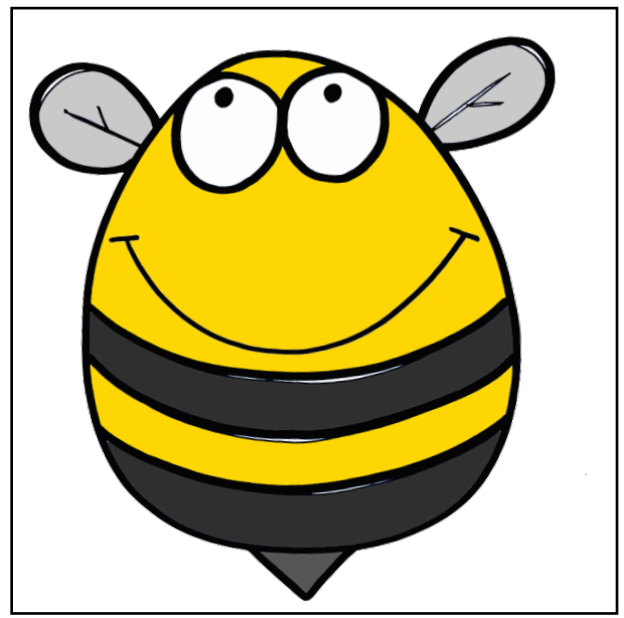
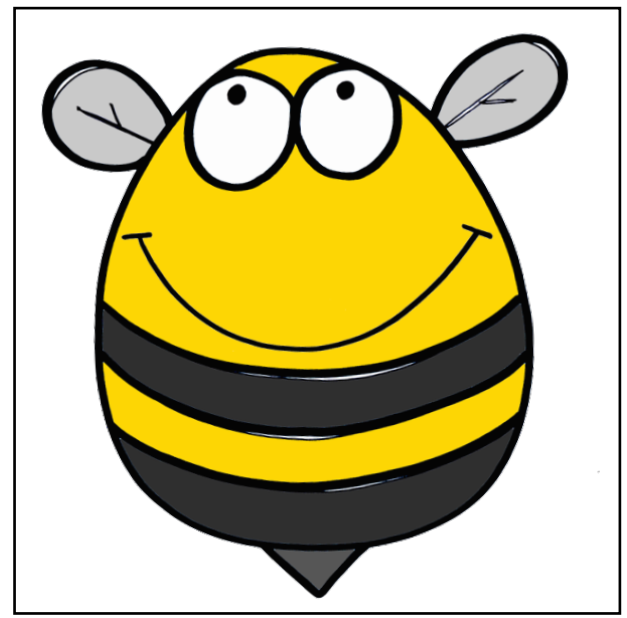
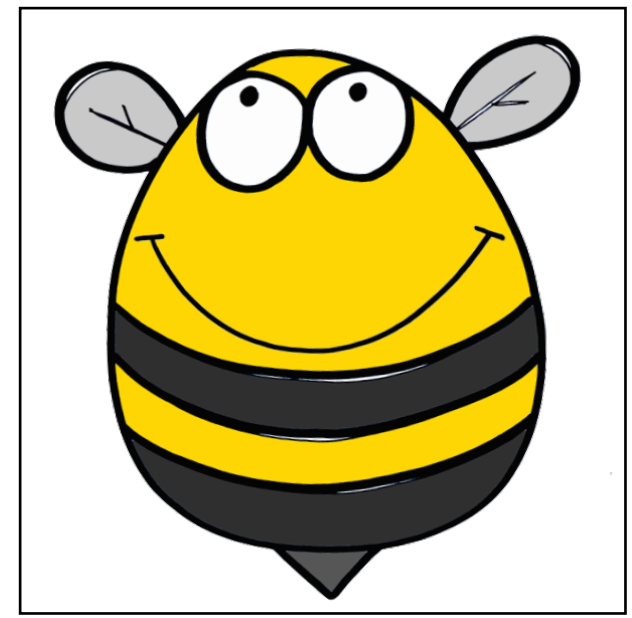