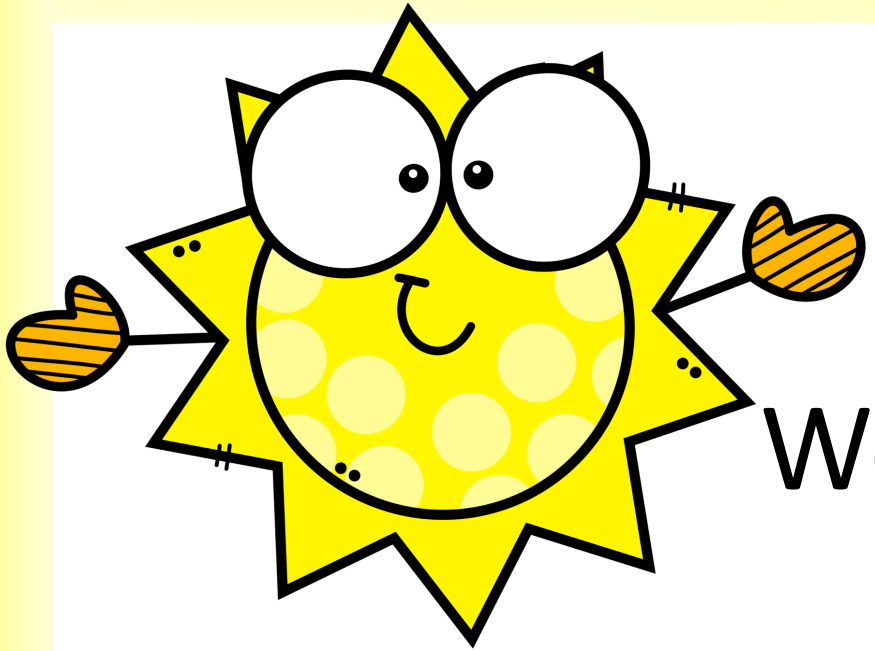

Welke som klopt?

Gebruik het kaartje

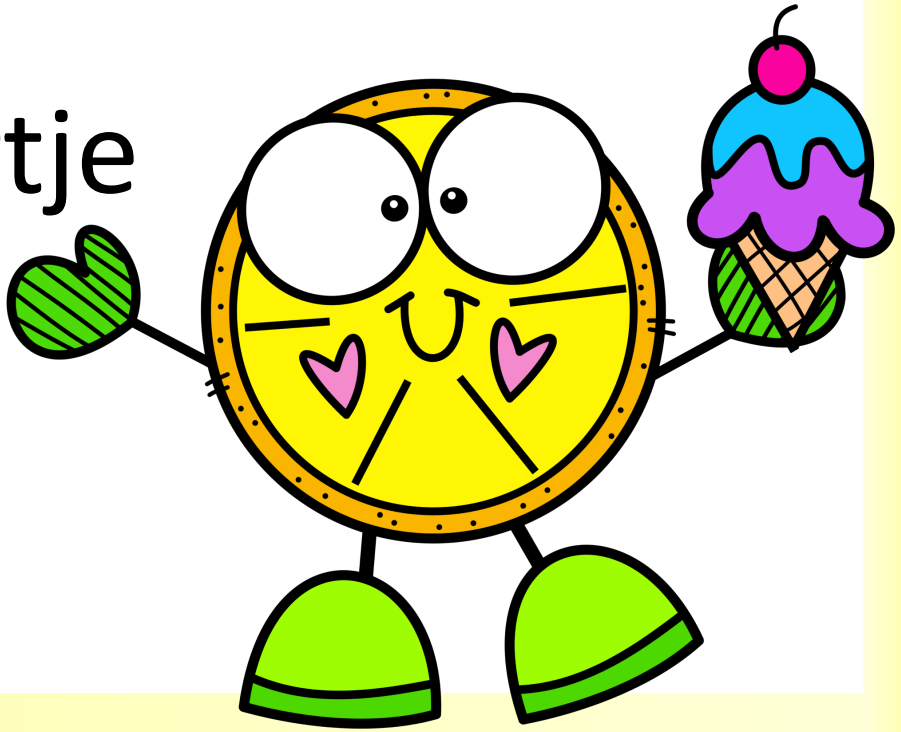

13 + 6 = 18

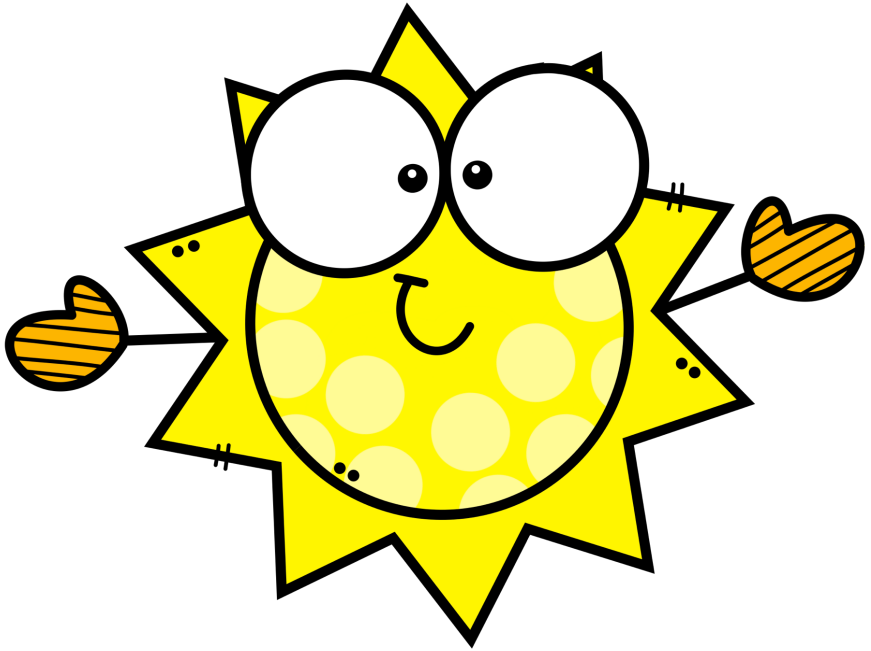

14 + 6 = 20

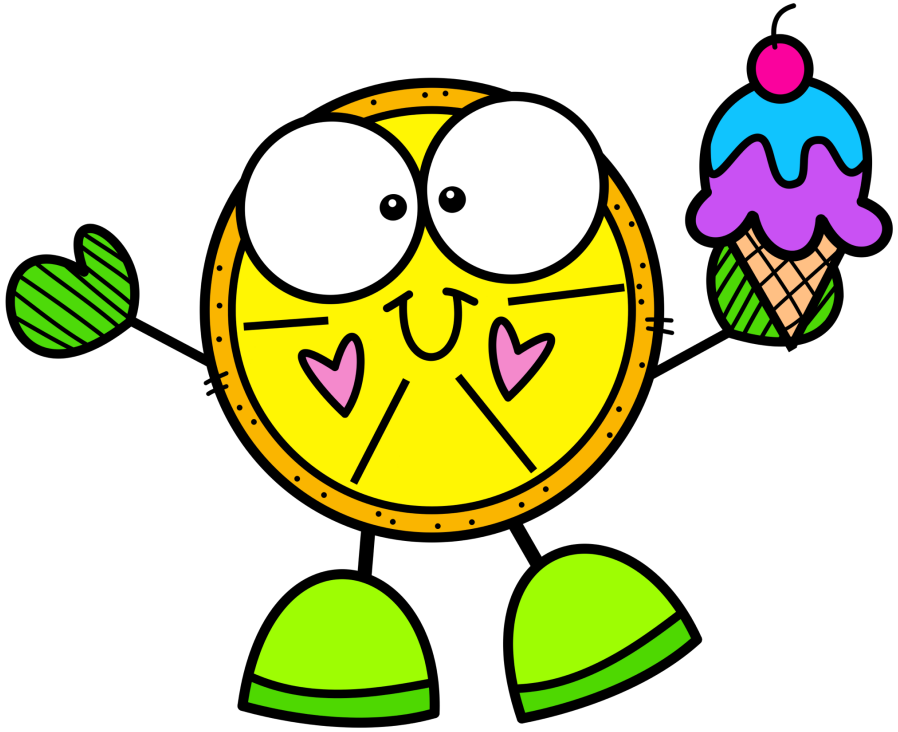

JufMich

13 + 5 = 19

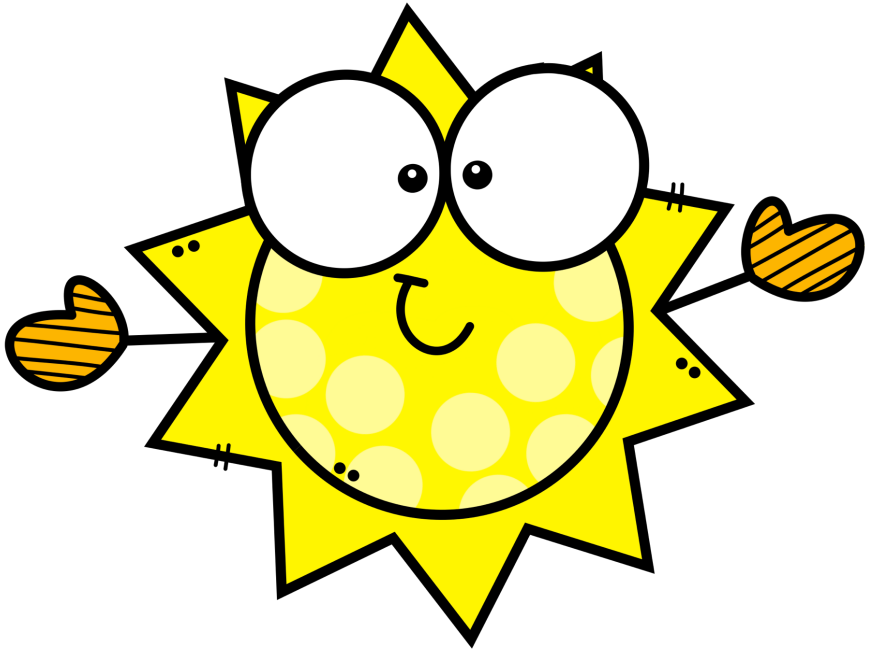

13 + 5 = 18

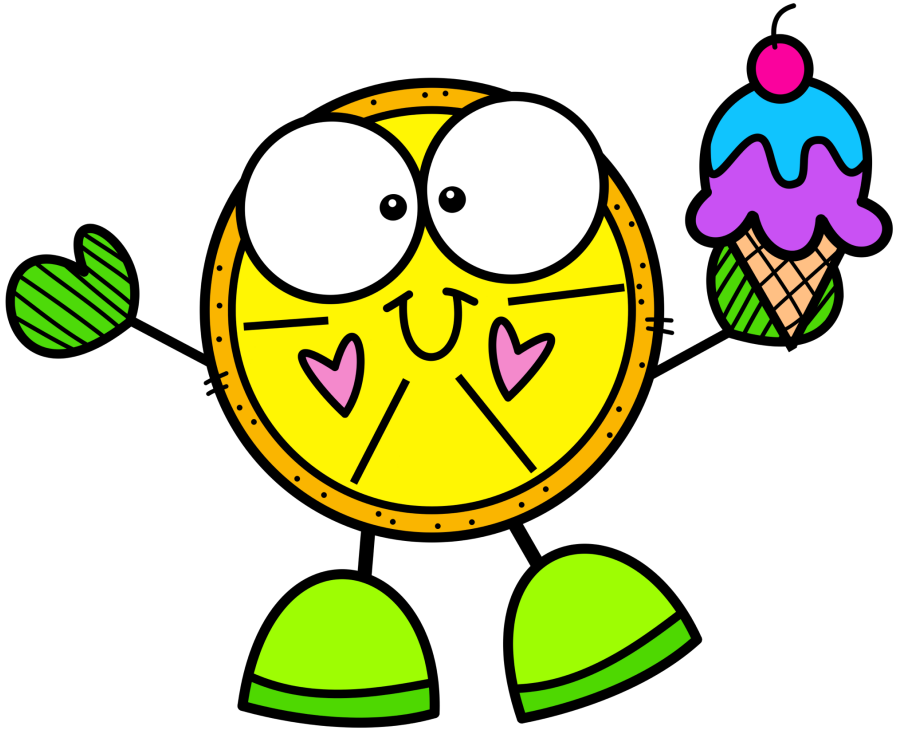

JufMich

18 – 5 = 13

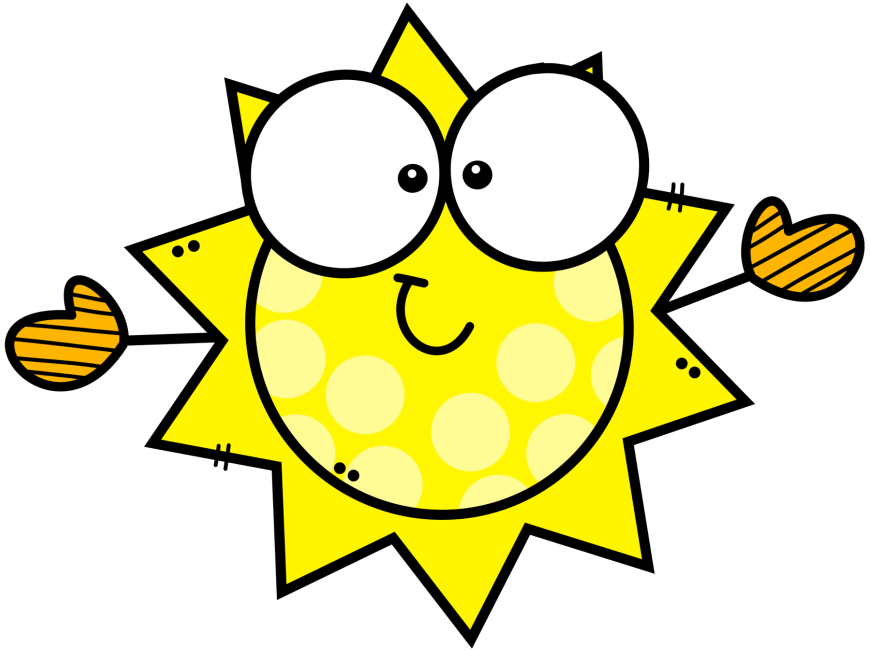

18 – 3 = 16

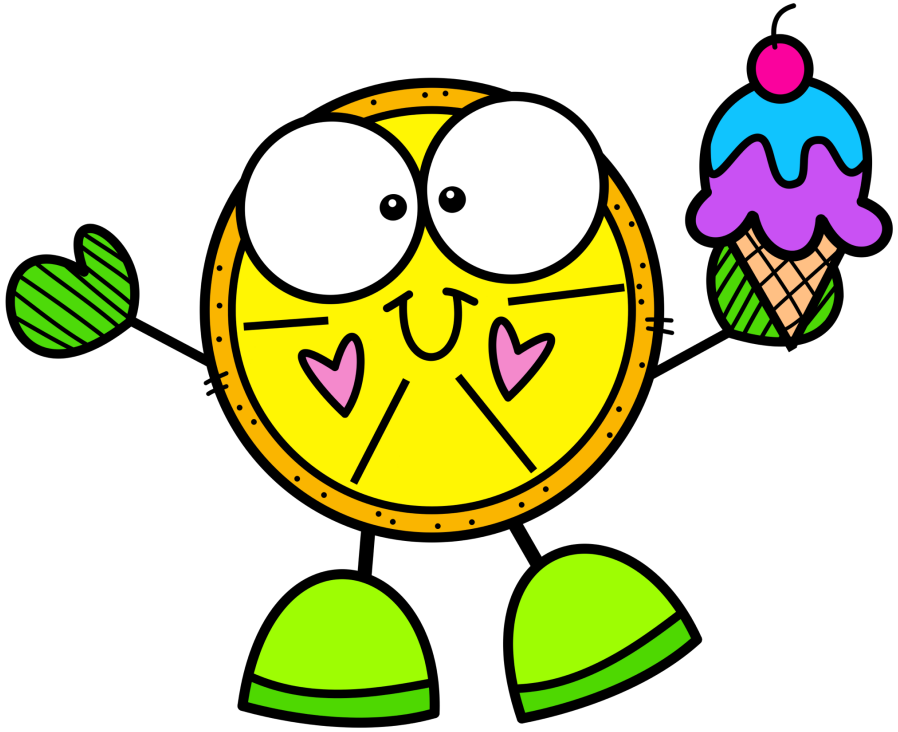

JufMich

20 – 3 = 16

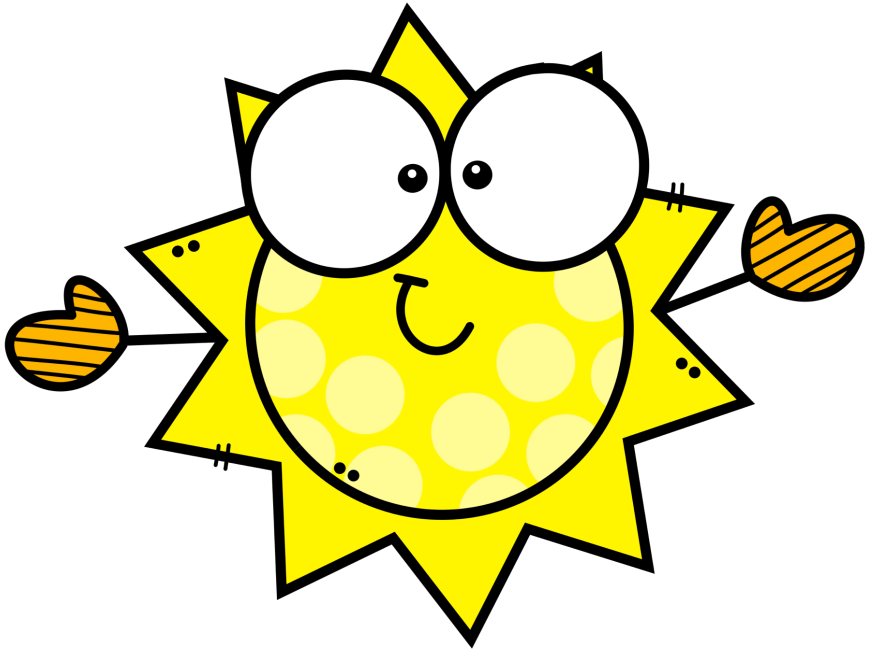

17 – 4 = 13

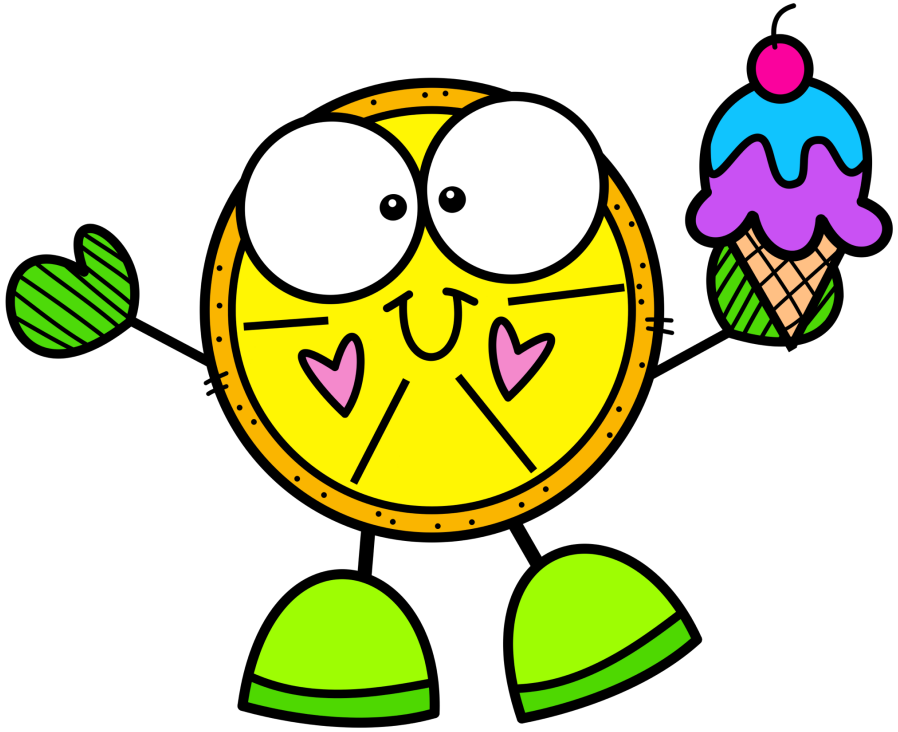

JufMich

6 + 8 = 12

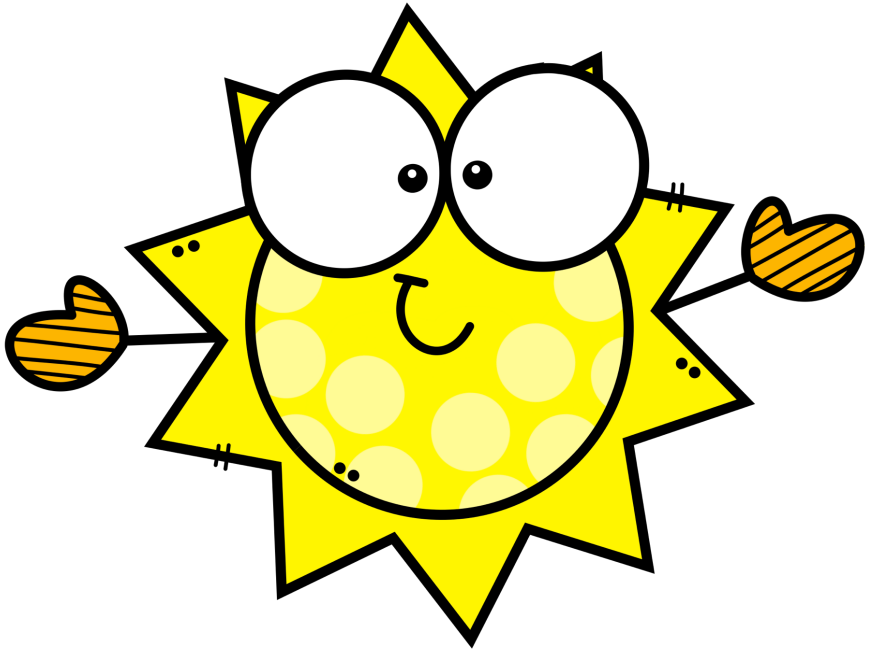

7 + 8 = 14

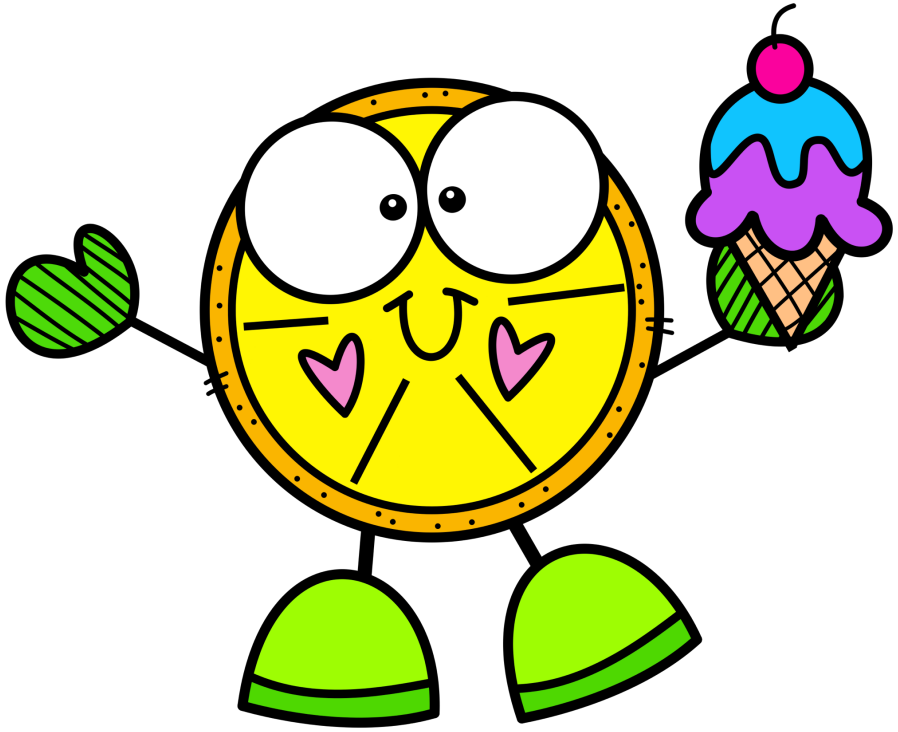

JufMich

17 – 5 = 13

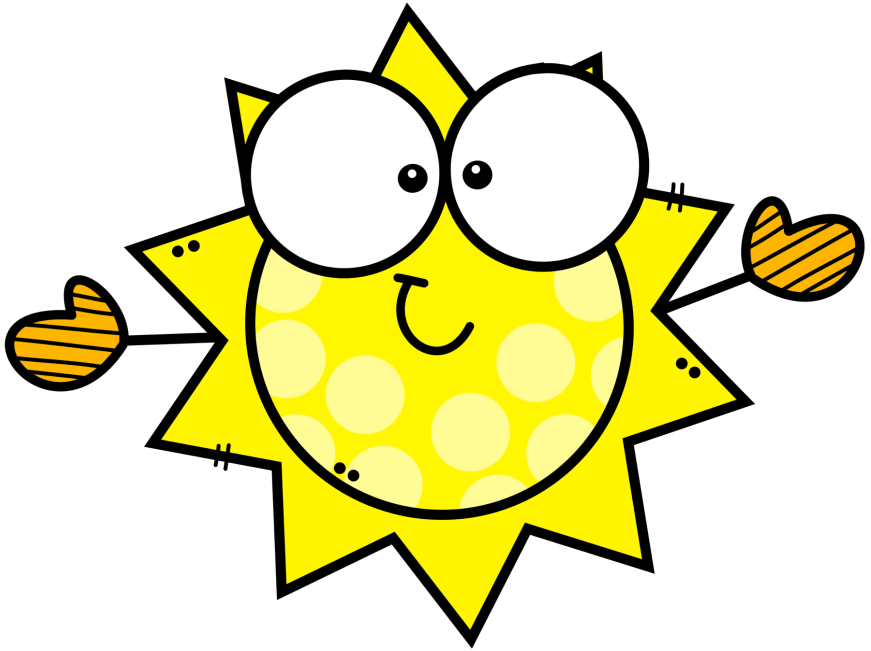

15 – 3 = 12

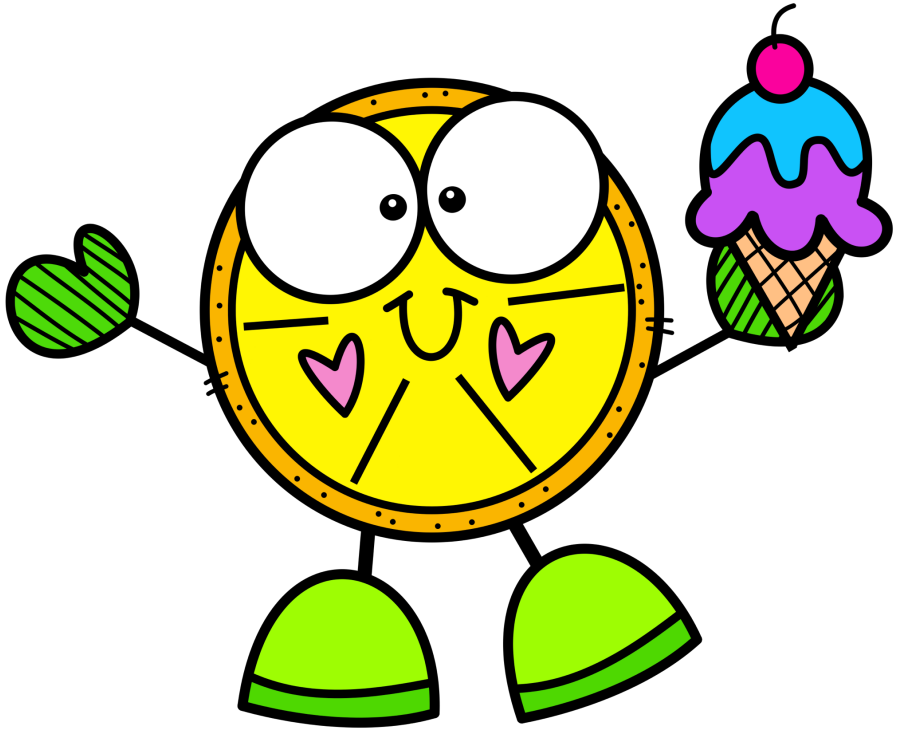

JufMich

13 + 6 = 18

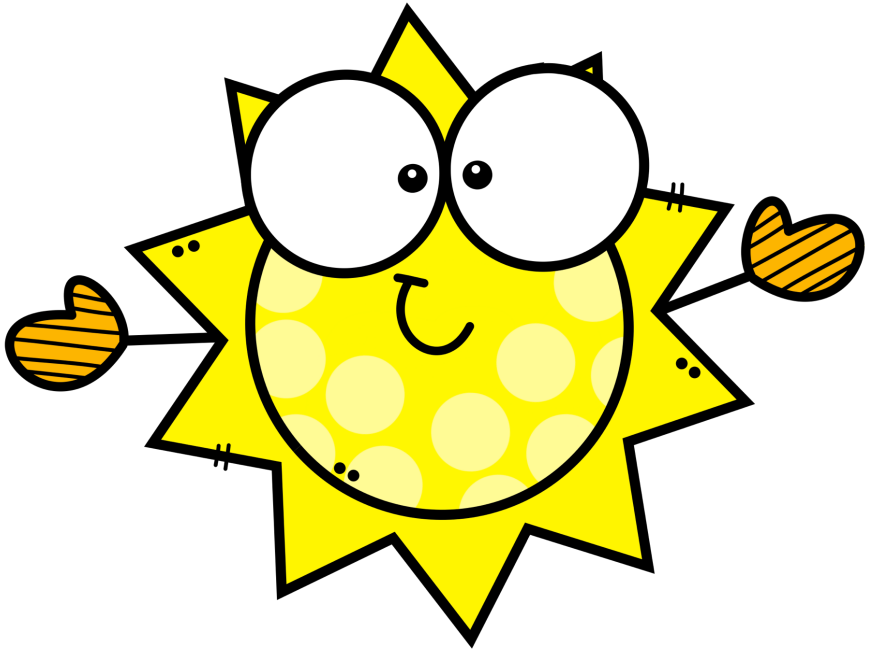

14 + 5 = 19

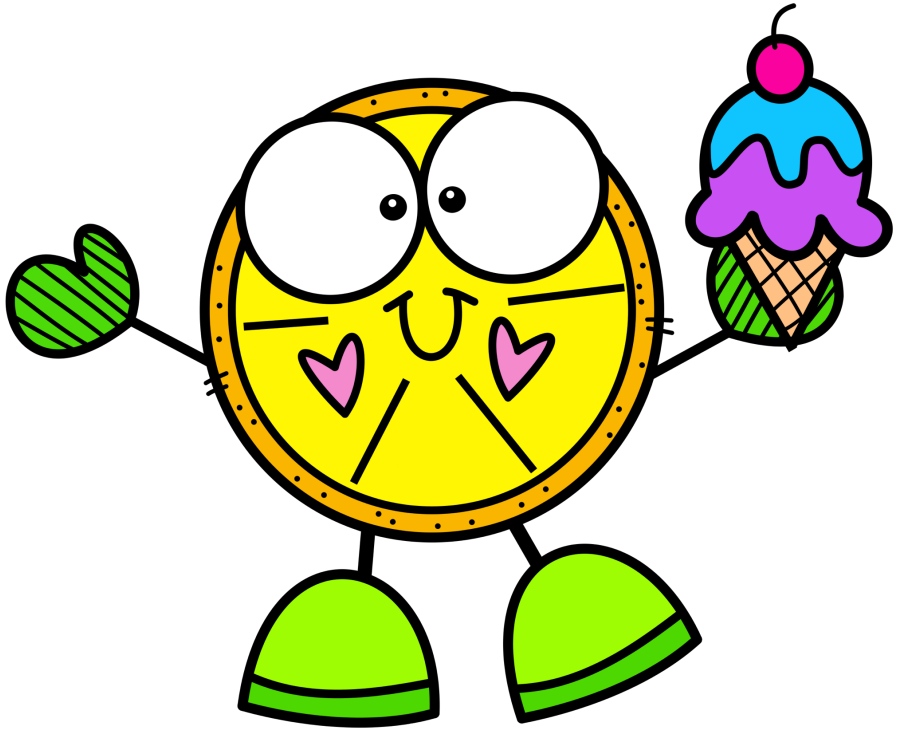

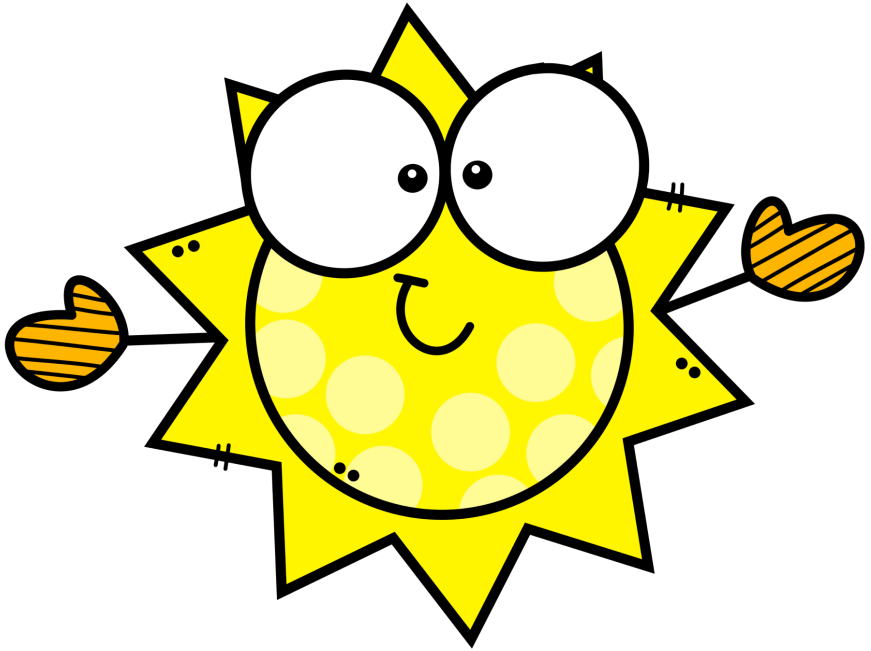

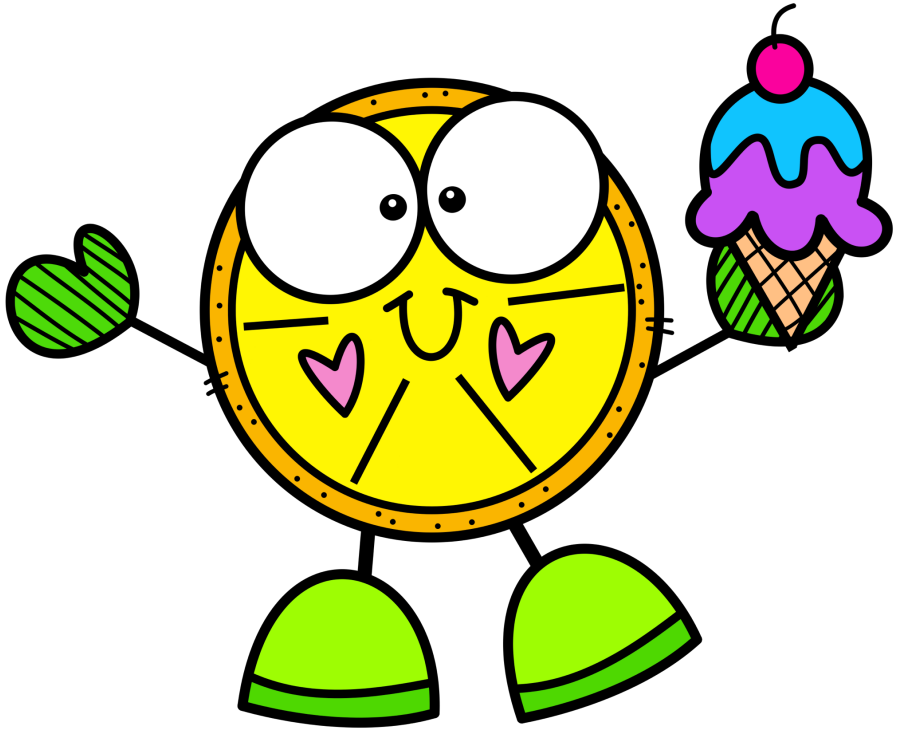

JufMich

12 + 8 = 20

20 – 8 = 13

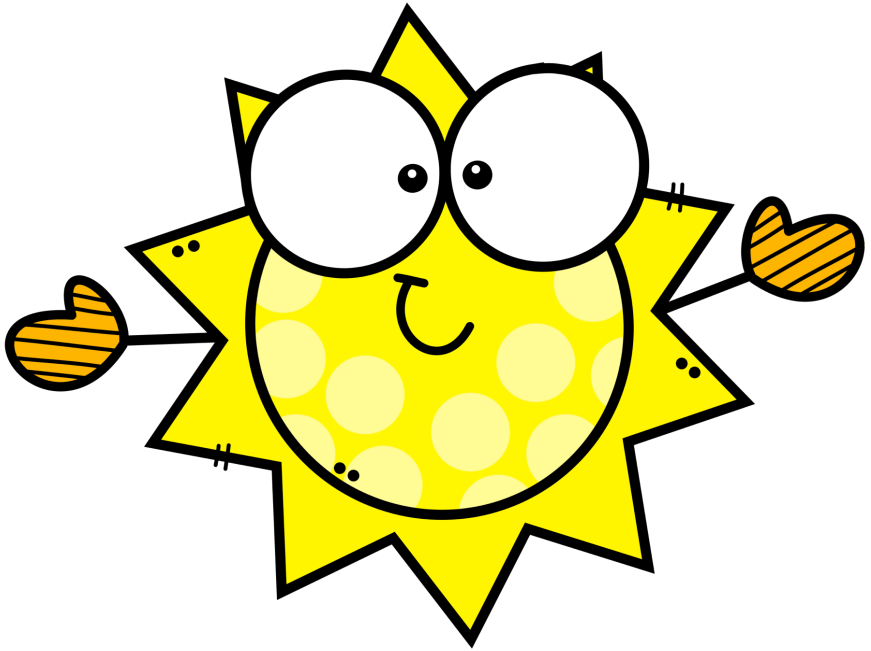

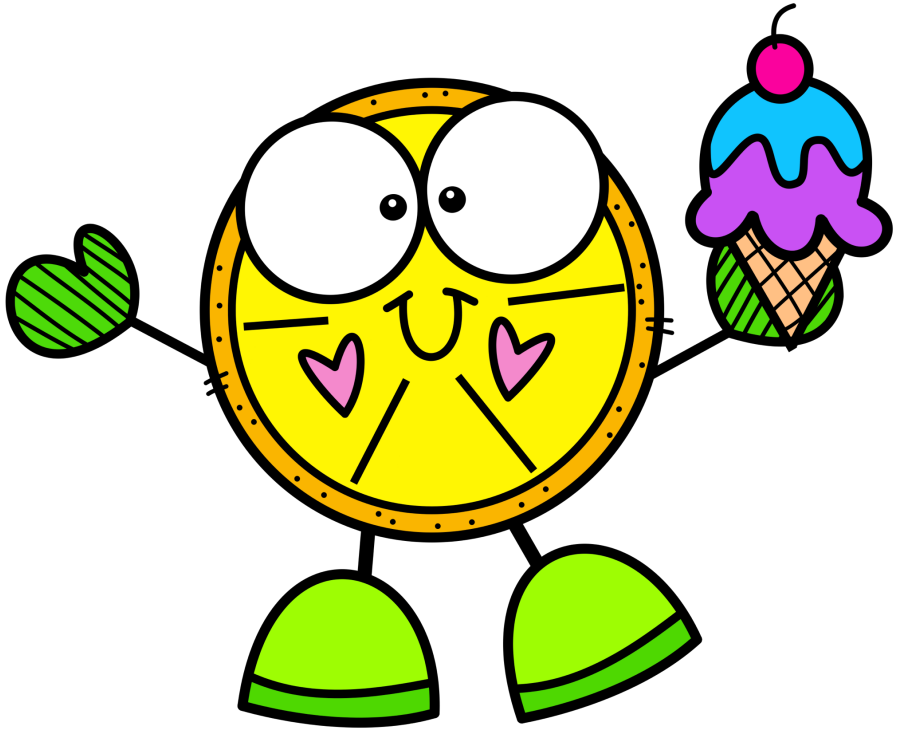

JufMich

19 – 7 = 13

19 – 7 = 12

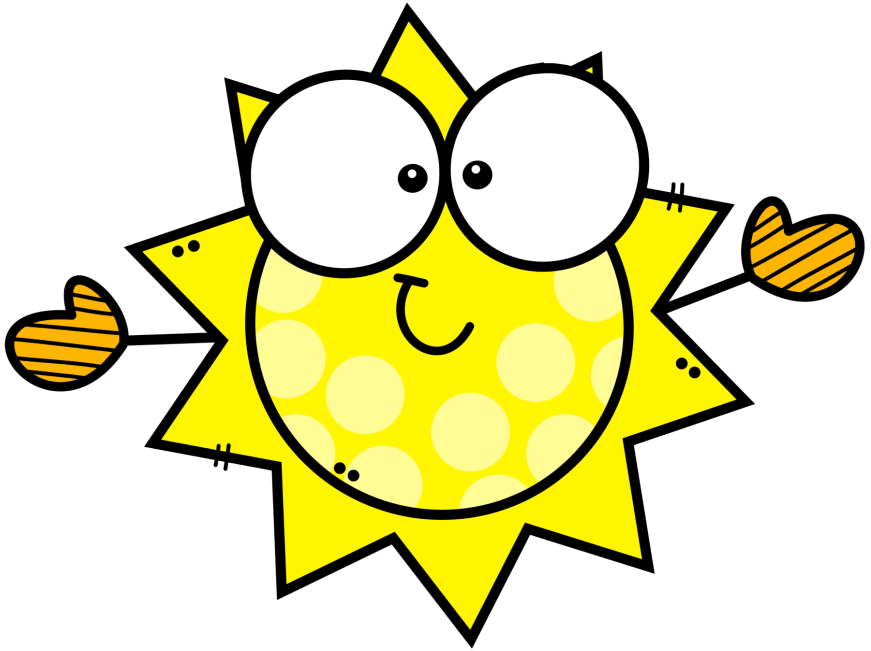

JufMich

12 + 6 = 18

18 – 6 = 13

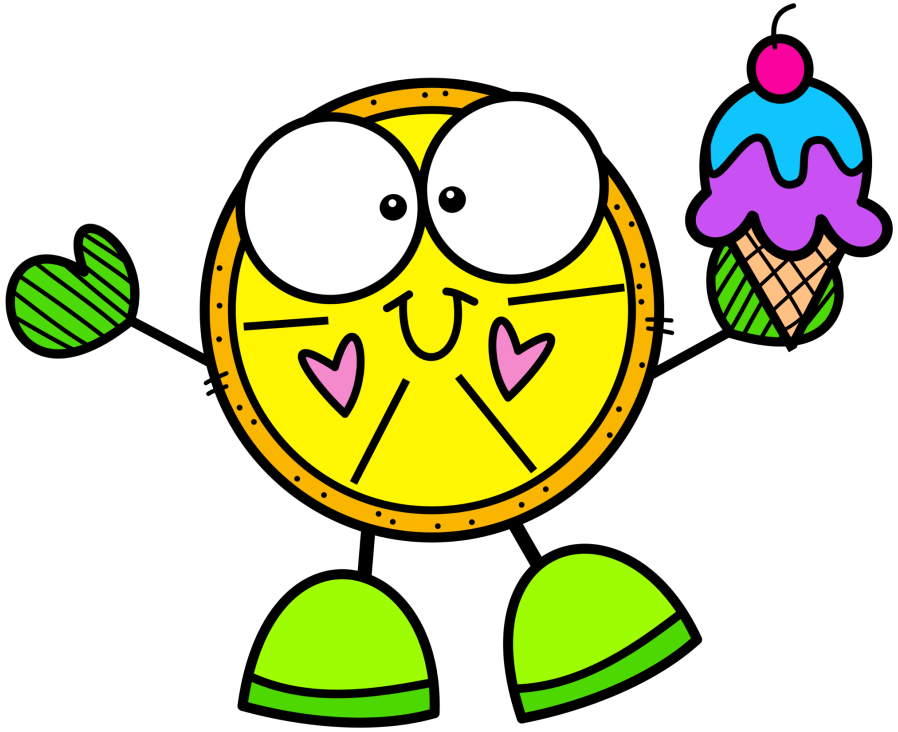

JufMich

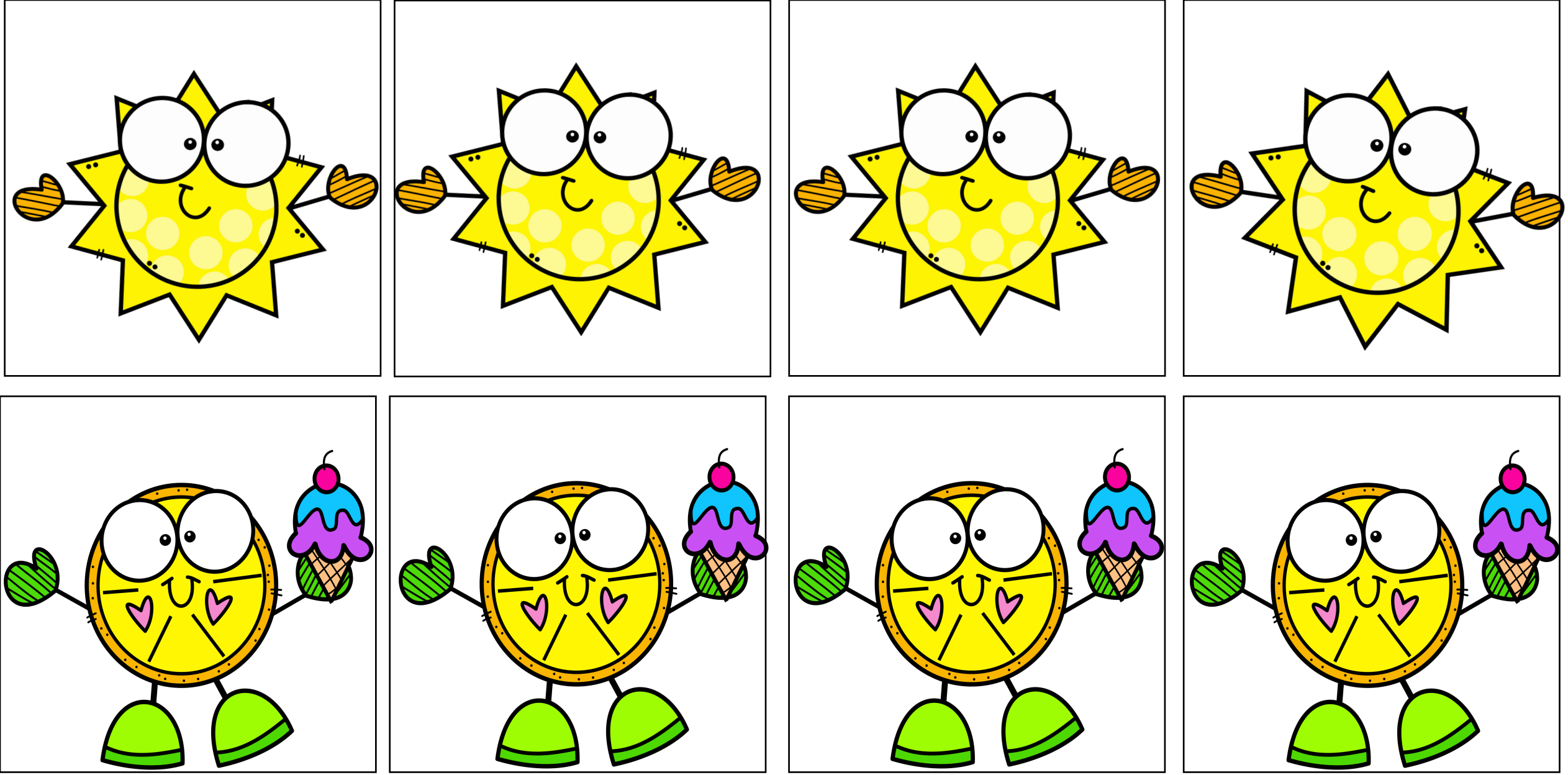