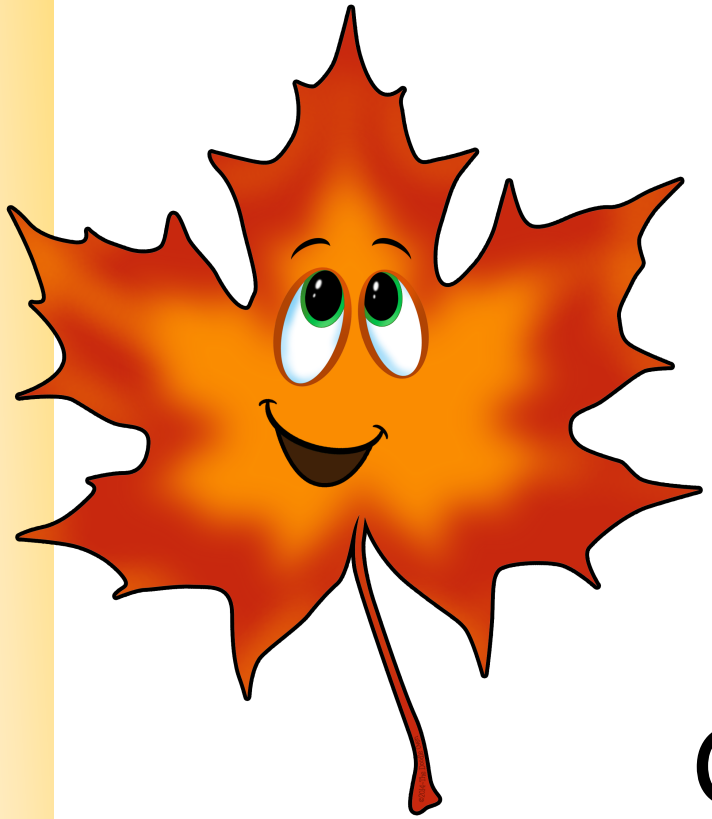

Welke som klopt?

Gebruik het kaartje

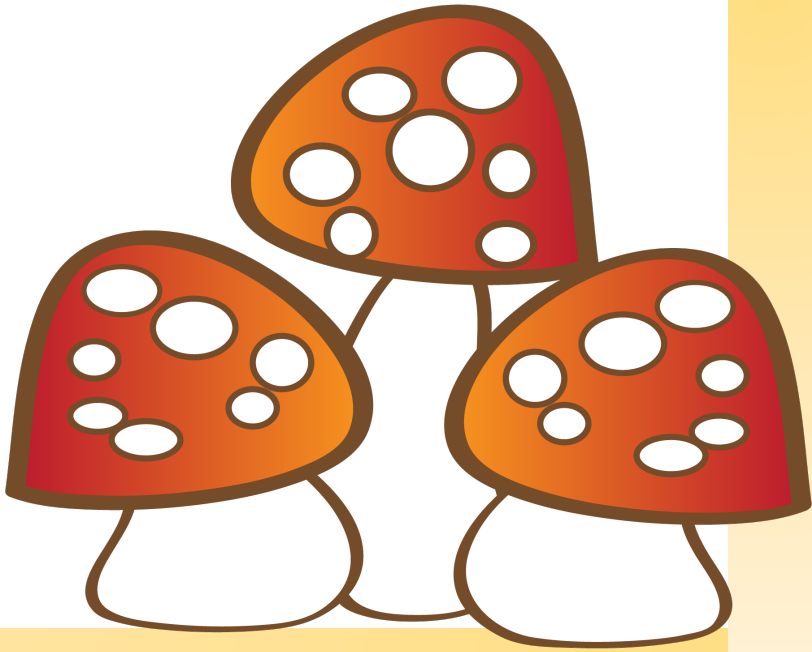

3 + 4 = 6

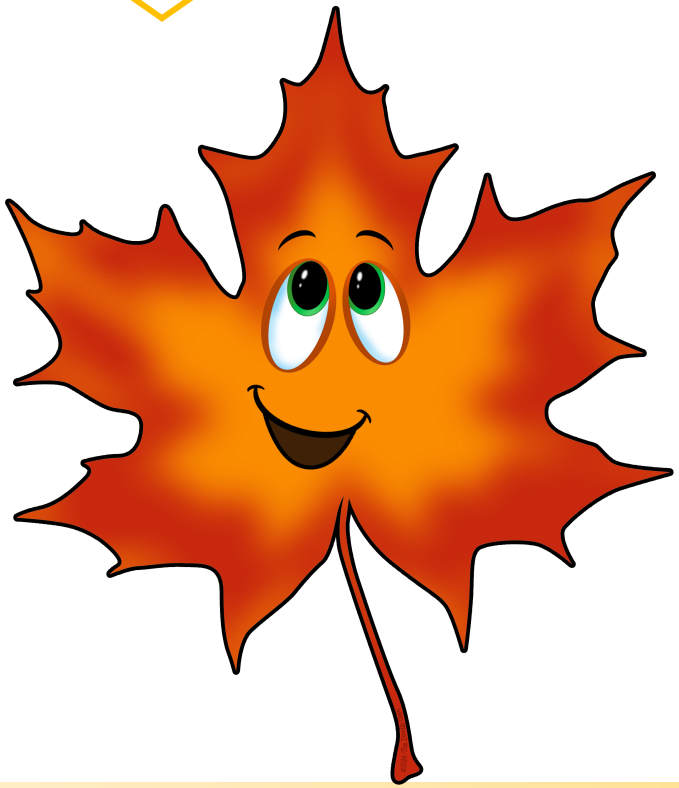

3 + 3 = 6

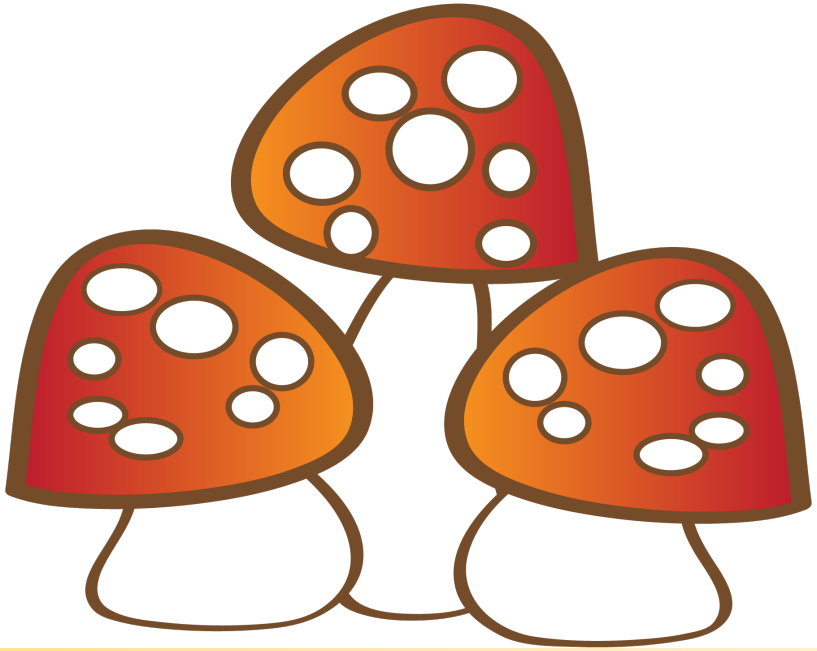

JufMich

4 + 4 = 8

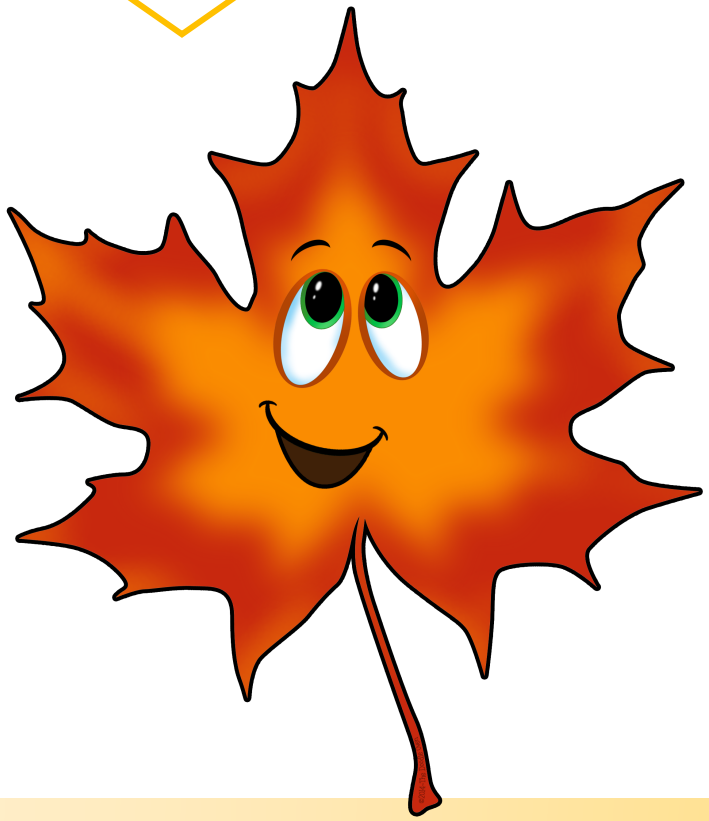

3 + 4 = 8

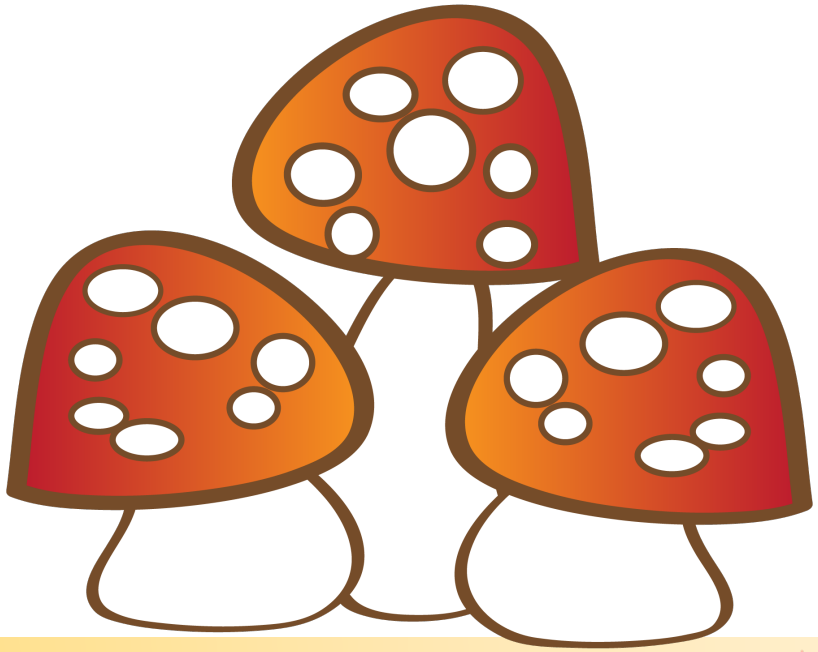

JufMich

2 + 5 = 6

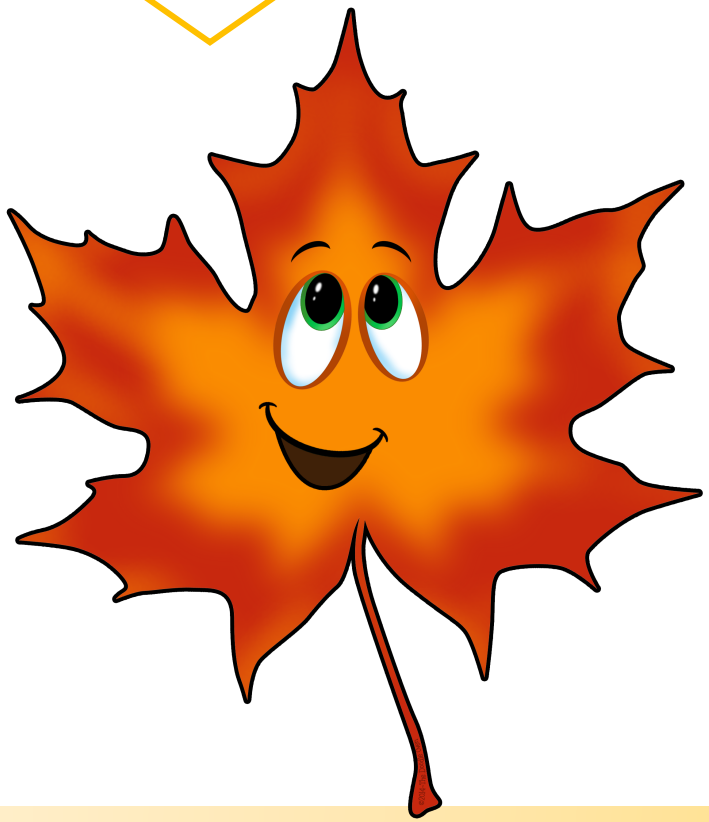

2 + 7 = 9

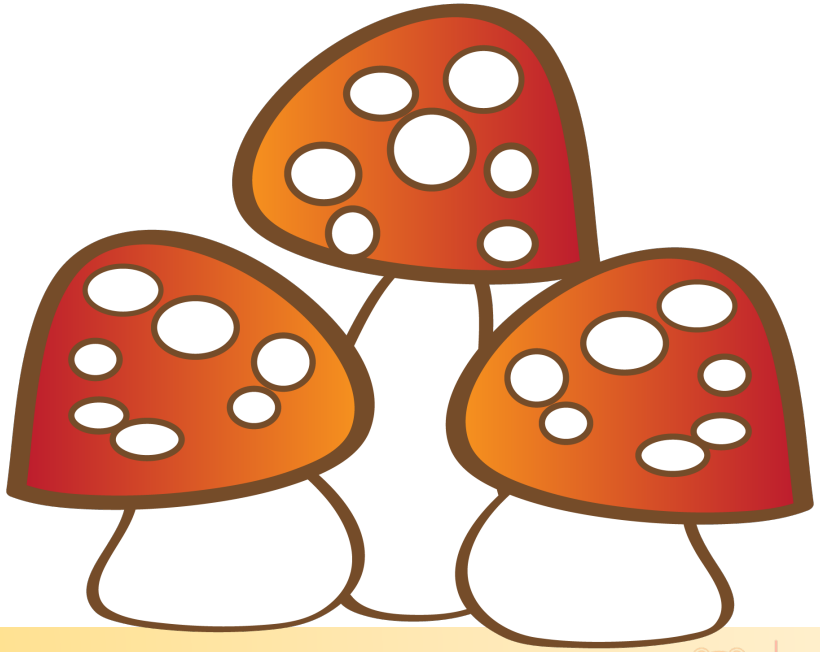

JufMich

10 – 6 = 3

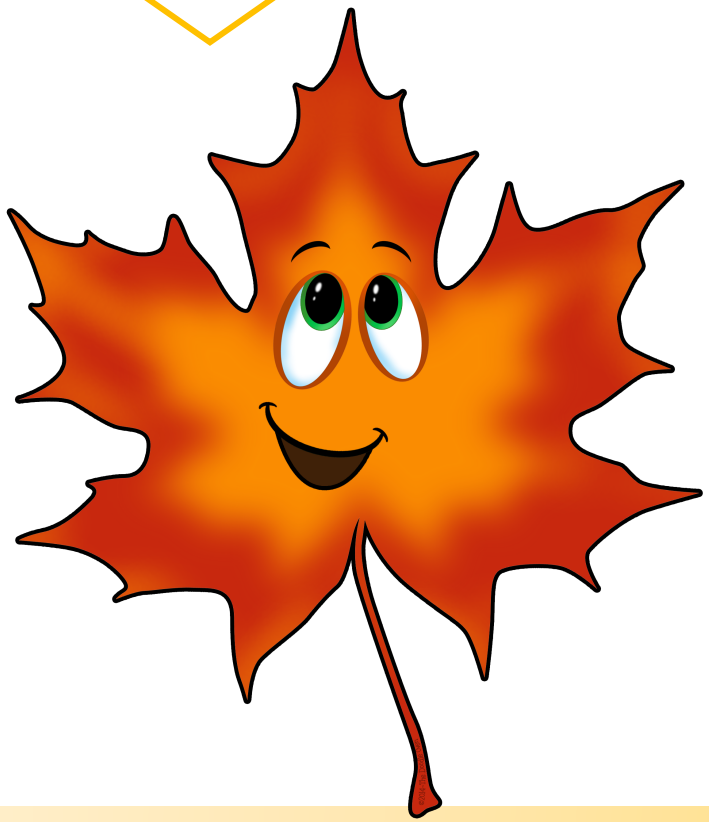

10 – 8 = 2

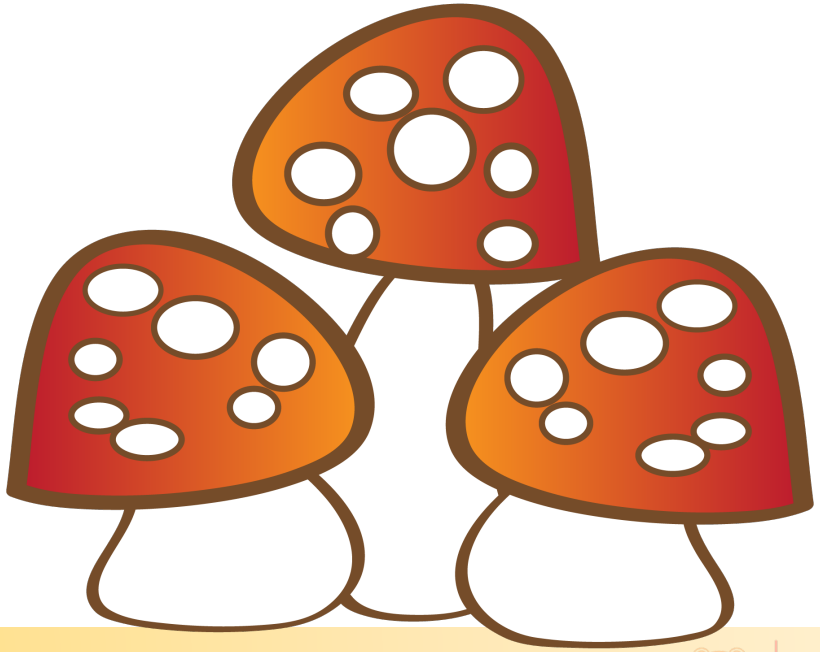

JufMich

1 + 8 = 10

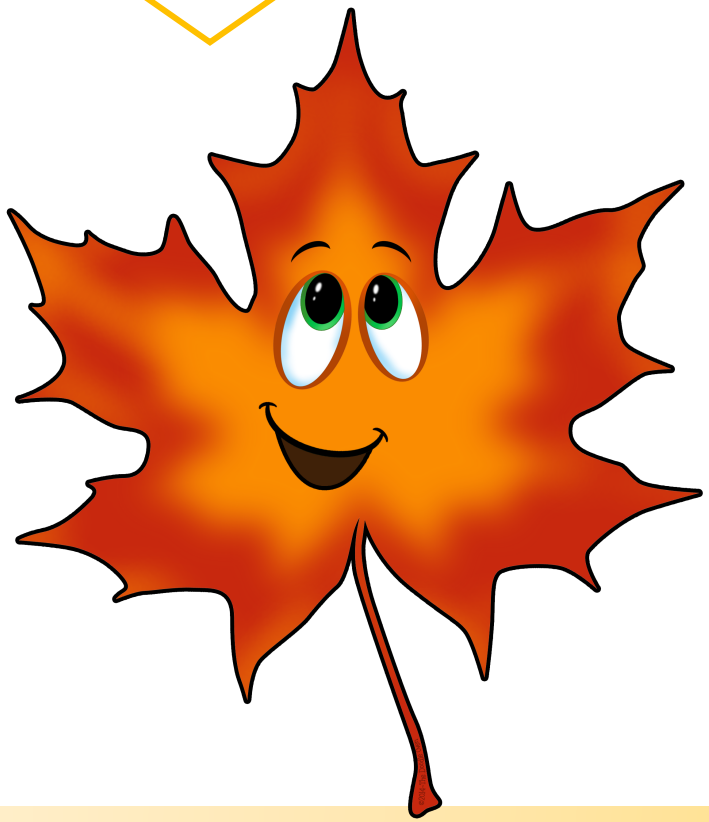

1 + 7 = 8

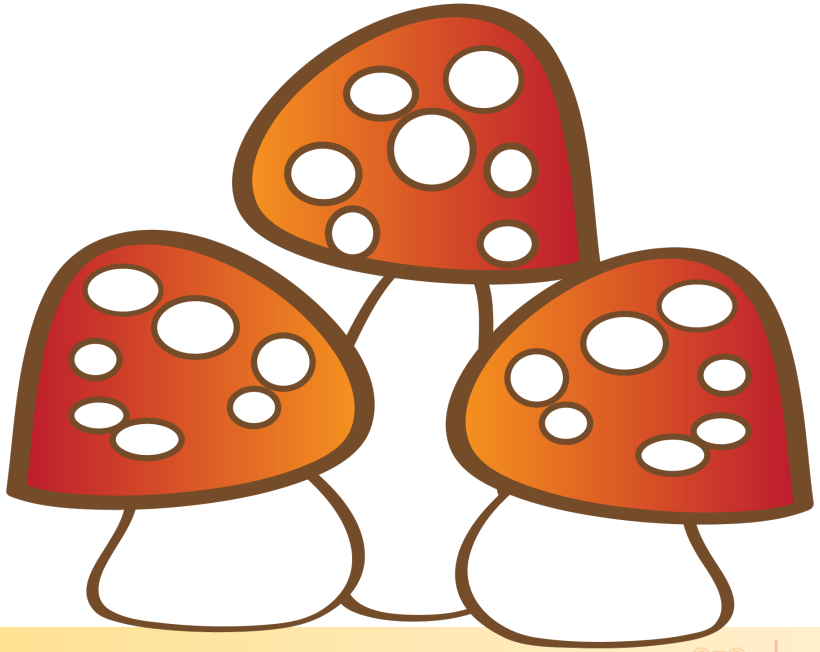

JufMich

8 – 5 = 3

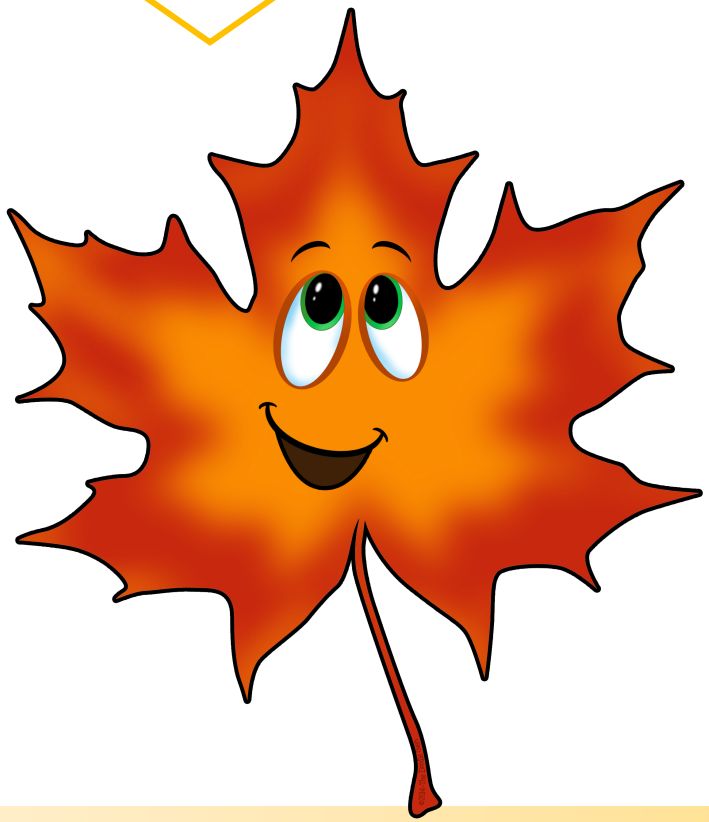

8 – 6 = 2

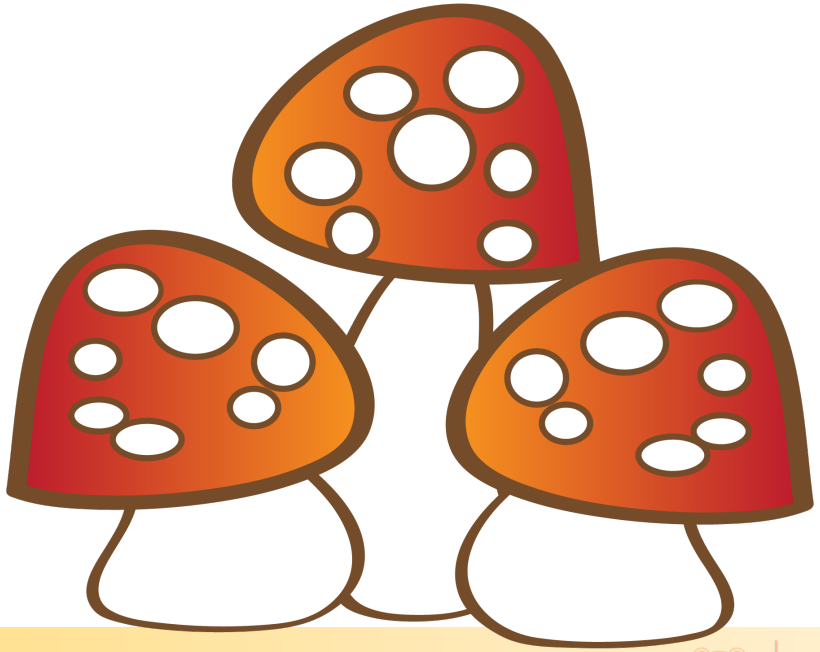

JufMich

5 + 4 = 10

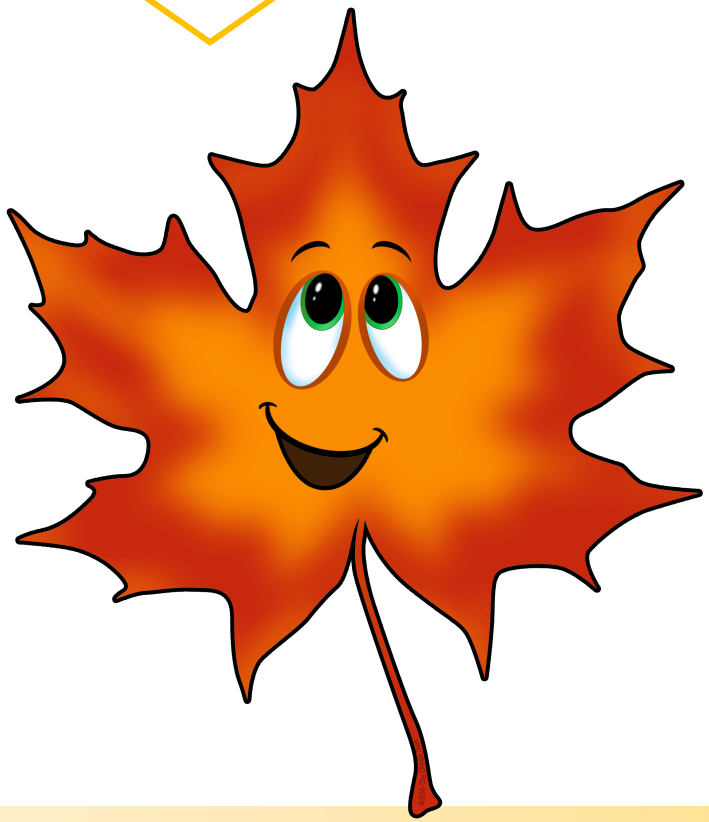

5 + 5 = 10

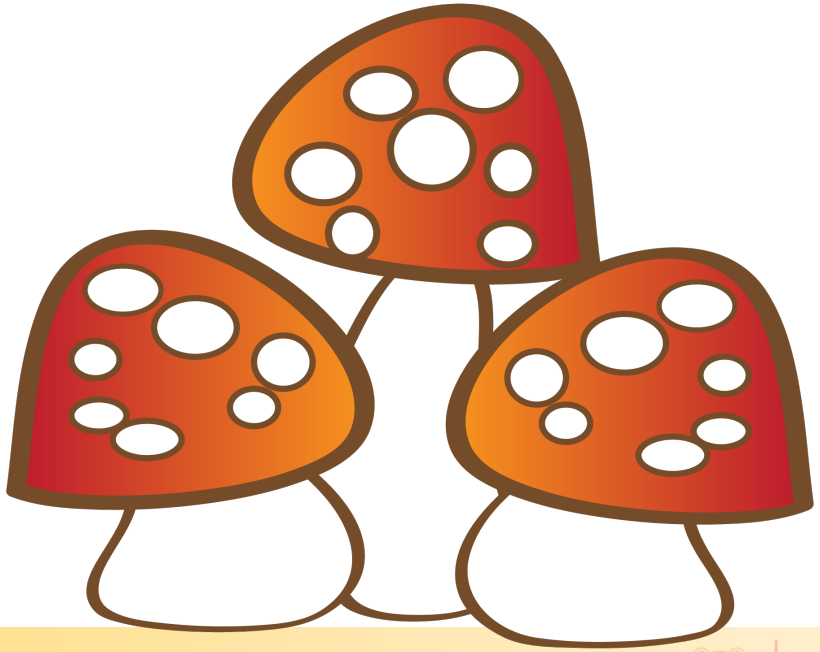

JufMich

3 + 2 = 5

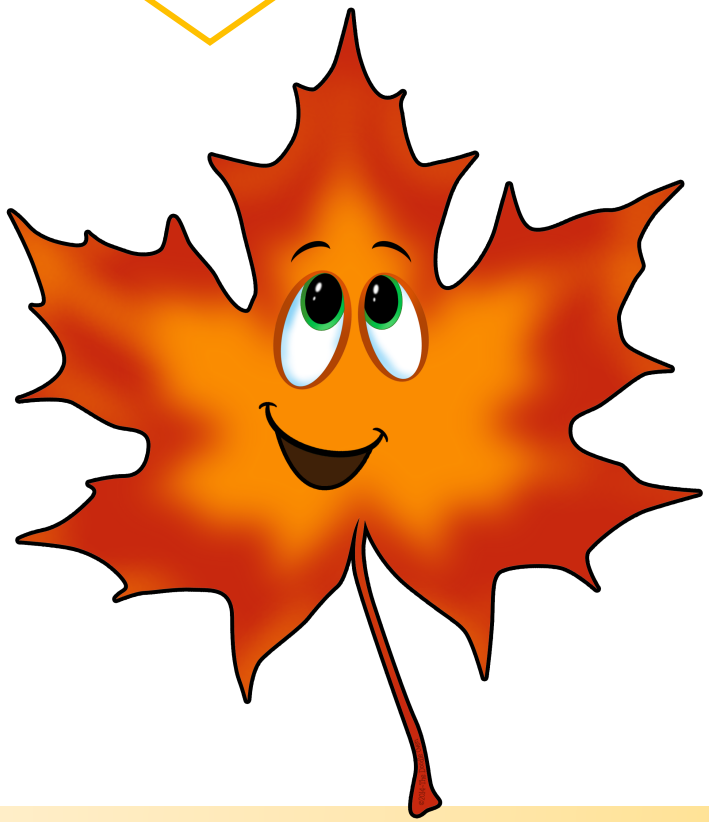

5 + 2 = 8

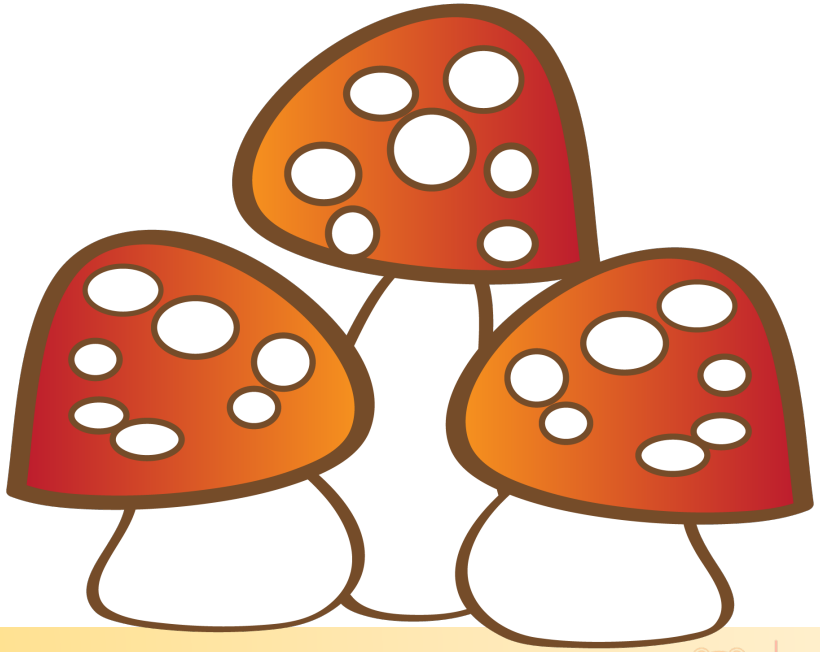

JufMich

7 – 6 = 2

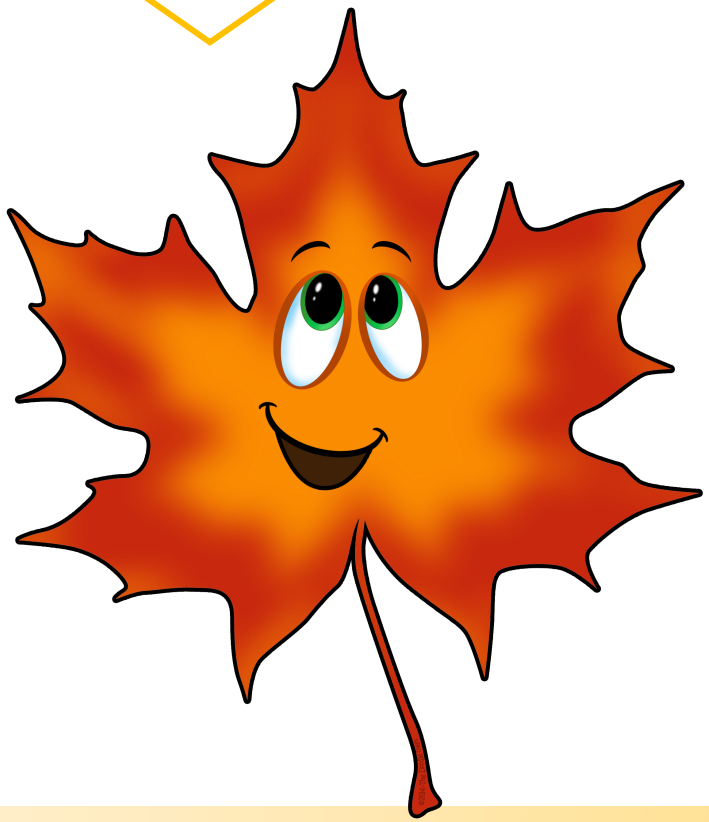

8 – 6 = 2

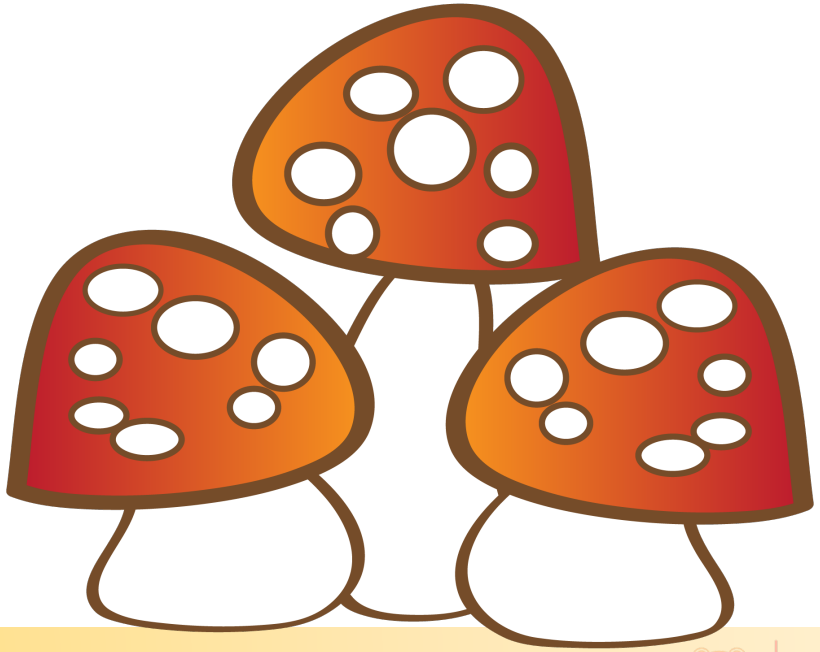

JufMich

9 – 8 = 1

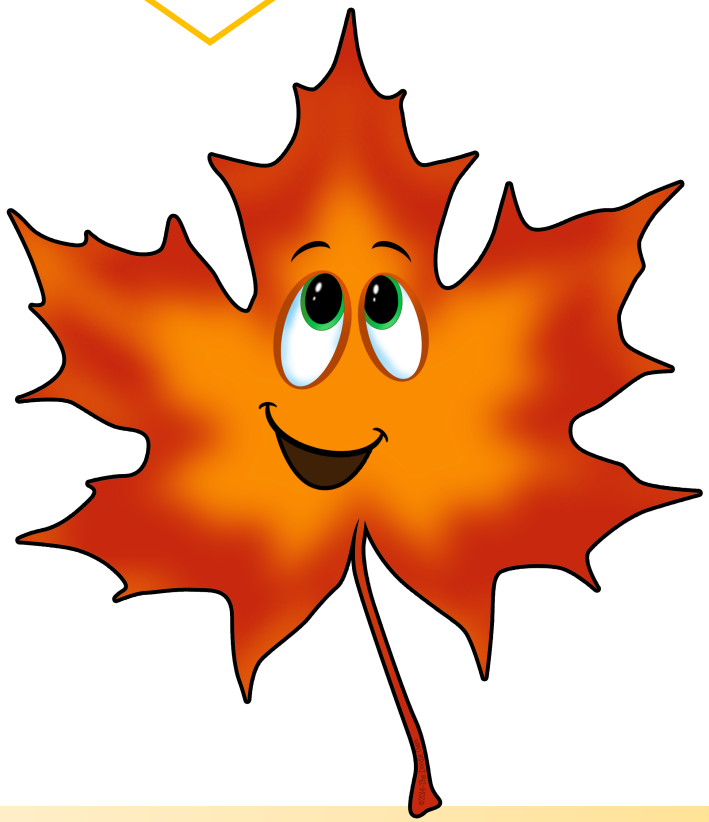

7 – 5 = 3

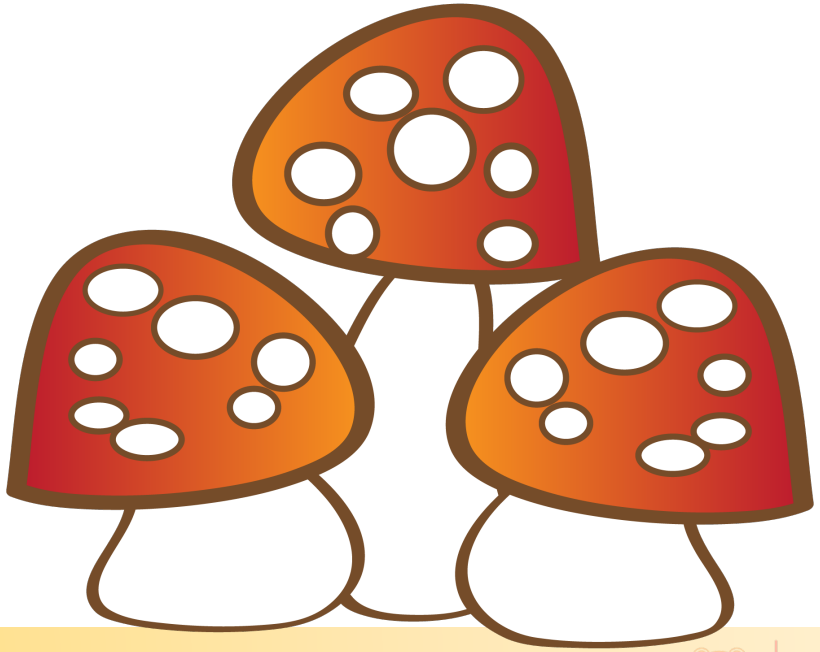

JufMich

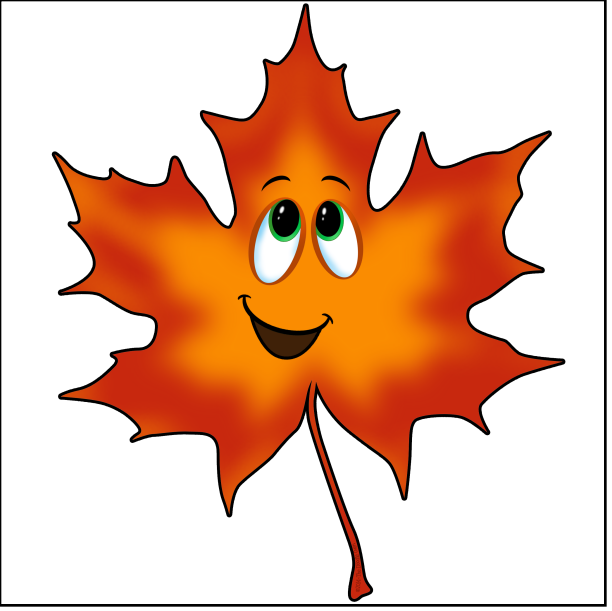
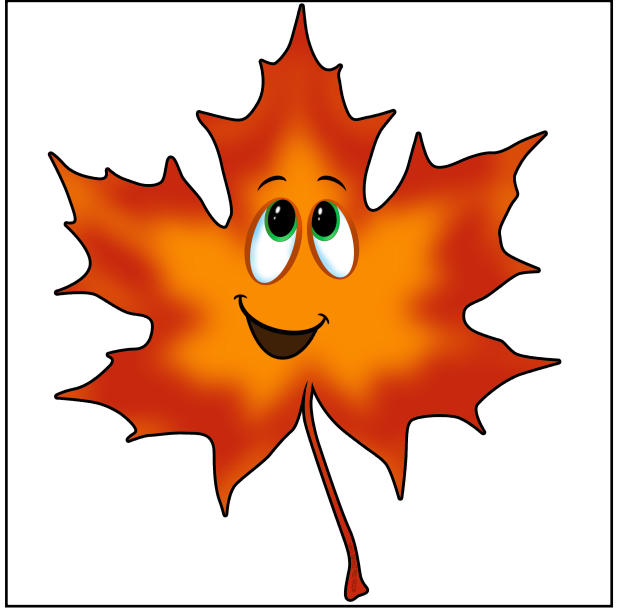
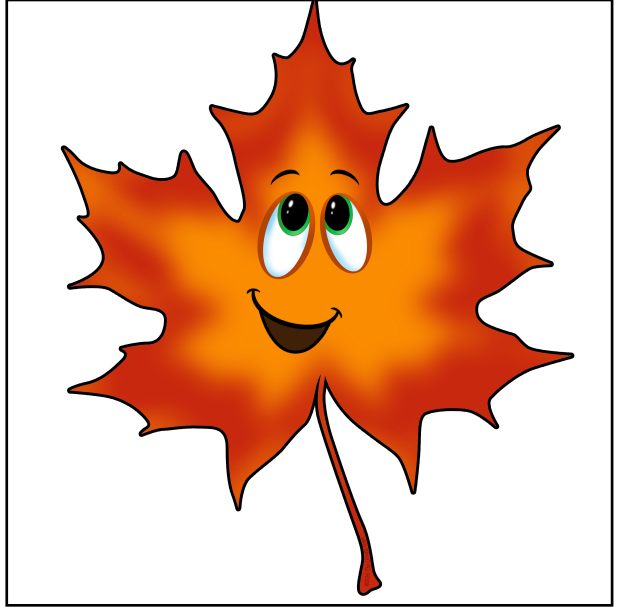
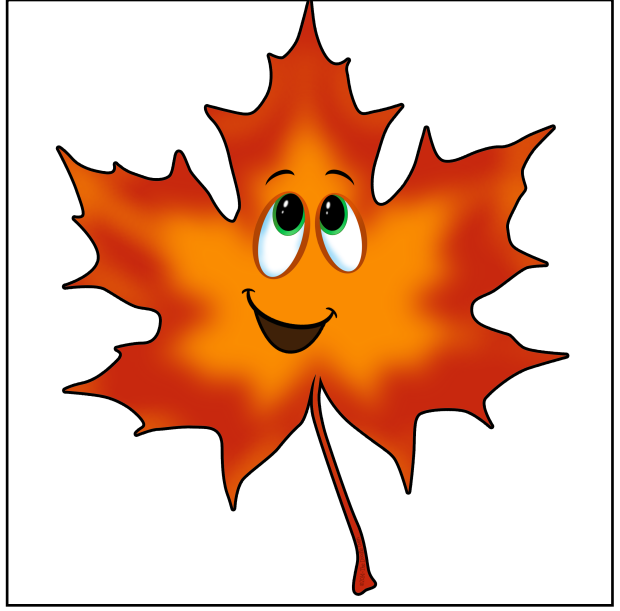
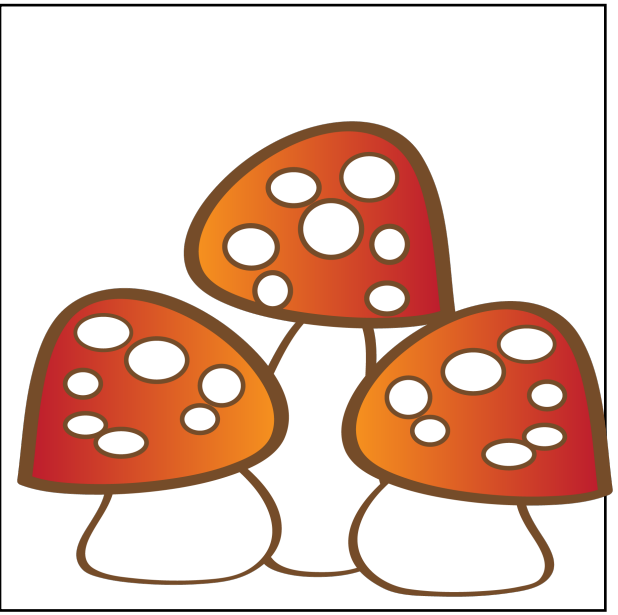
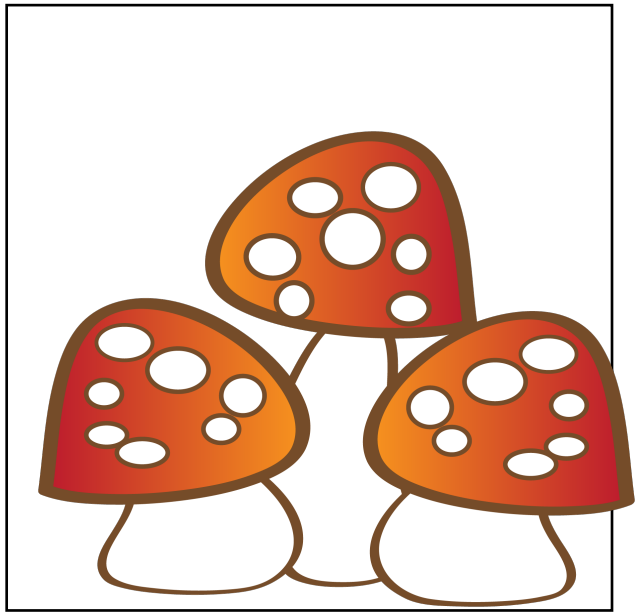
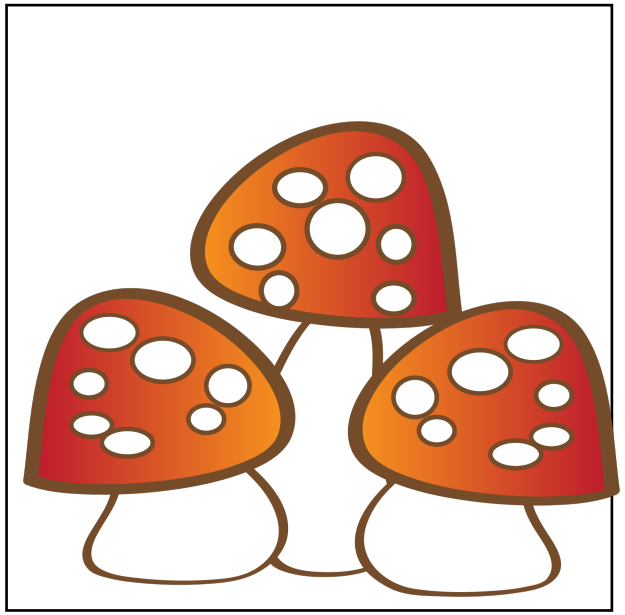
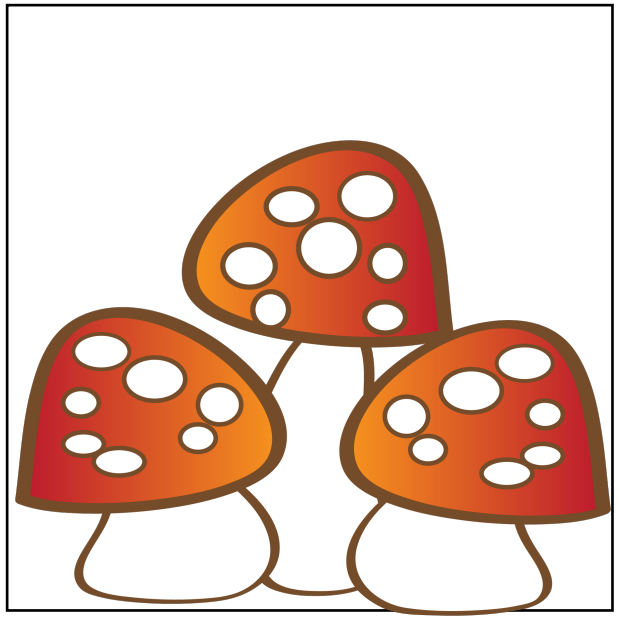