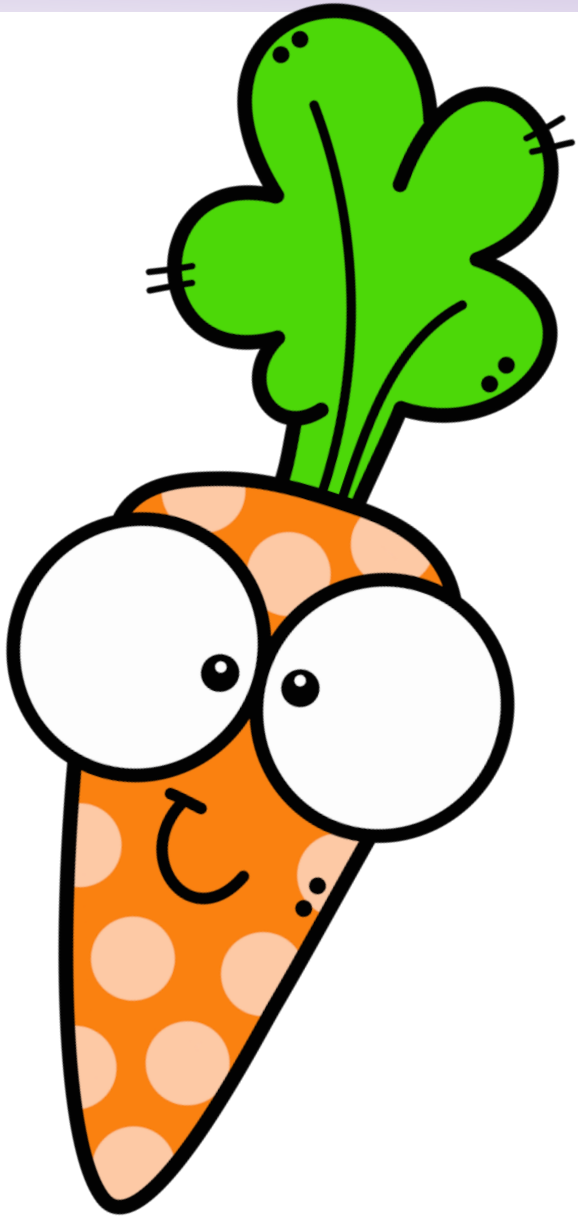

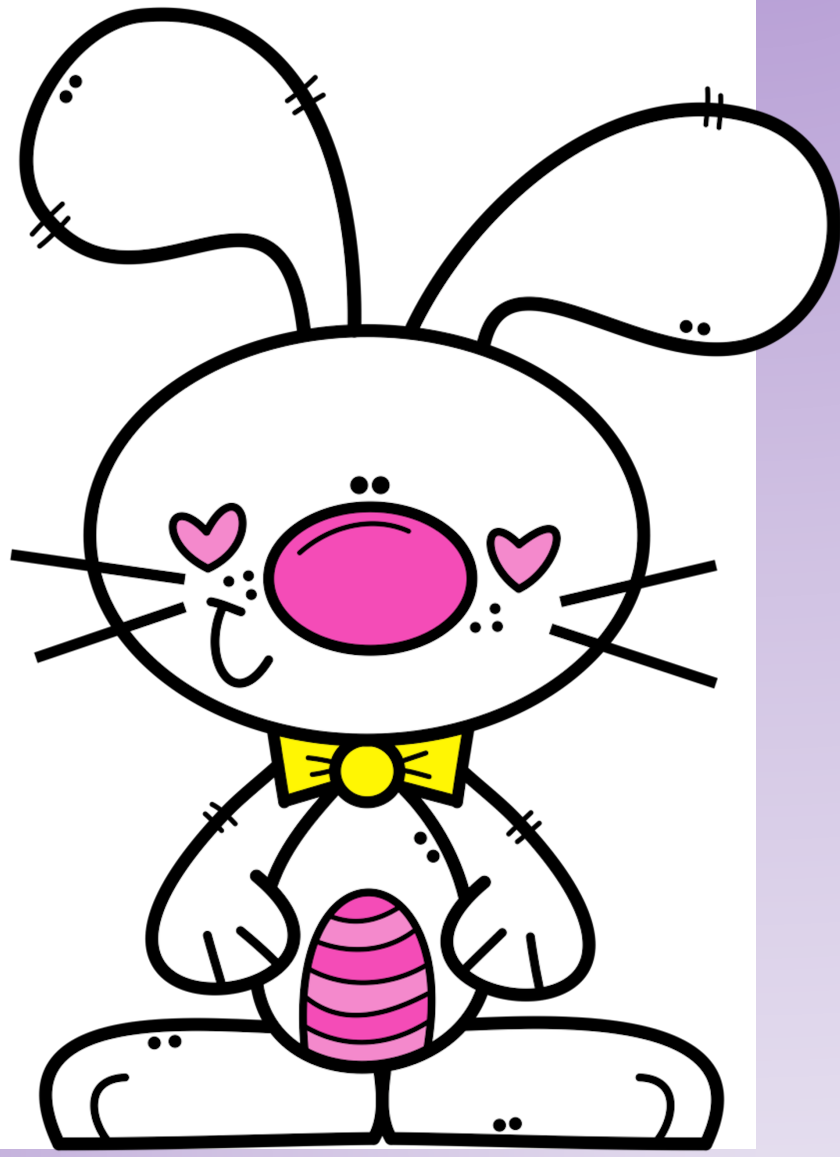

Welke som klopt?

Gebruik het kaartje

20 – 0 = 0

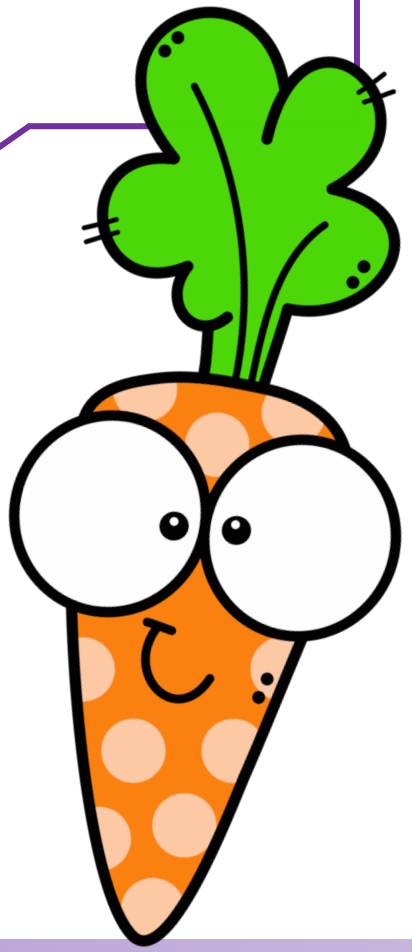

20 – 8 = 12

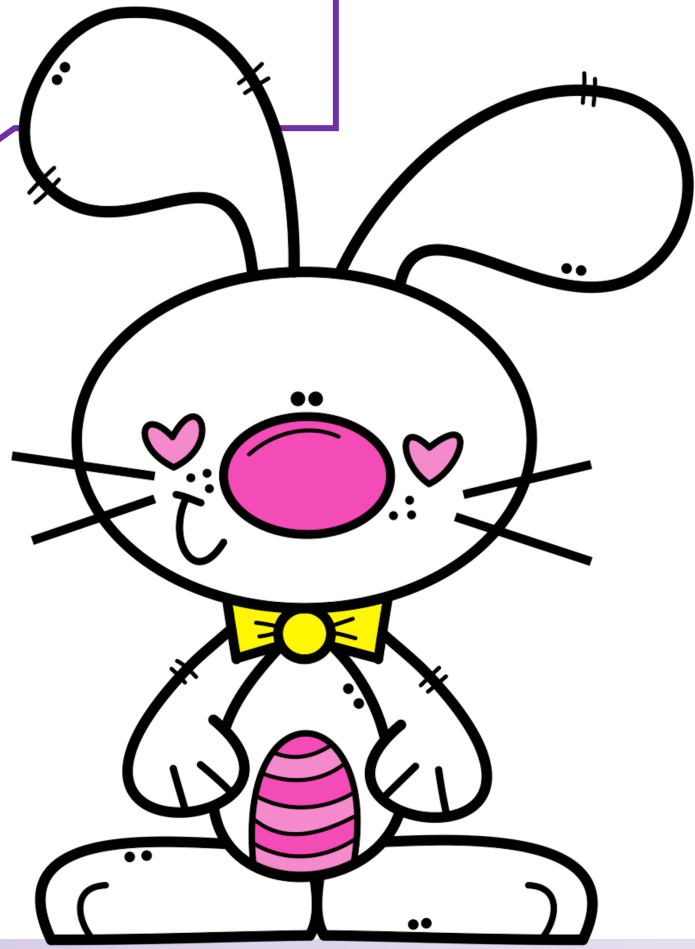

JufMich

14 + 6 = 19

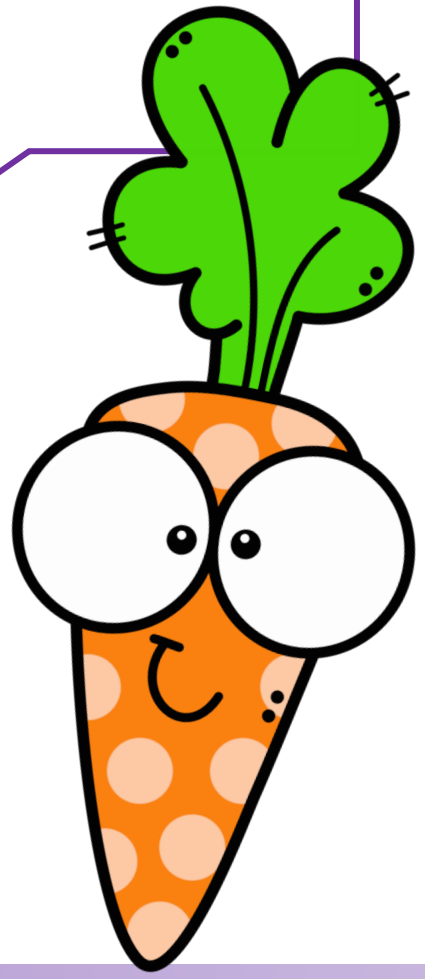

13 + 5 = 18

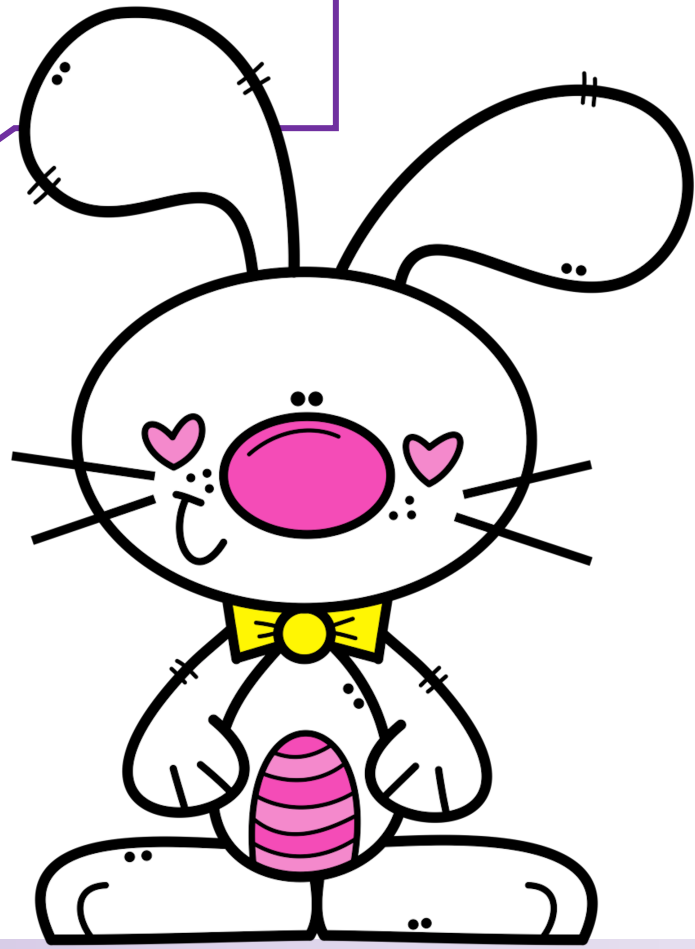

JufMich

18 – 5 = 14

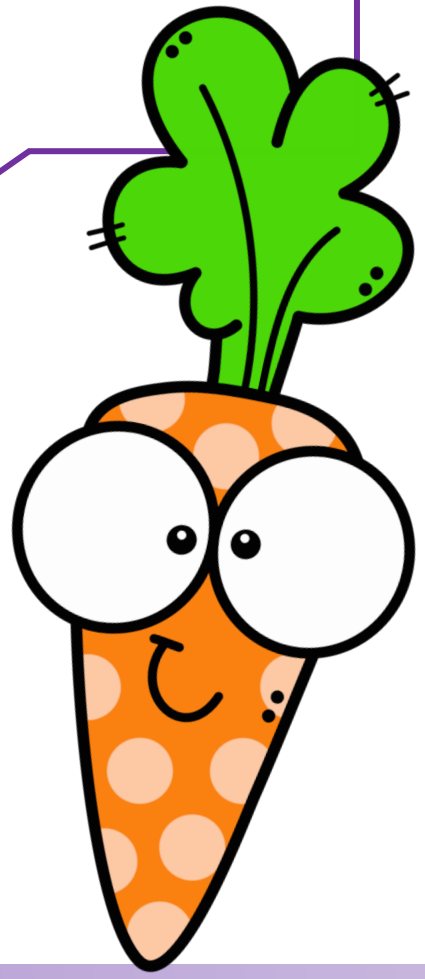

19 – 7 = 12

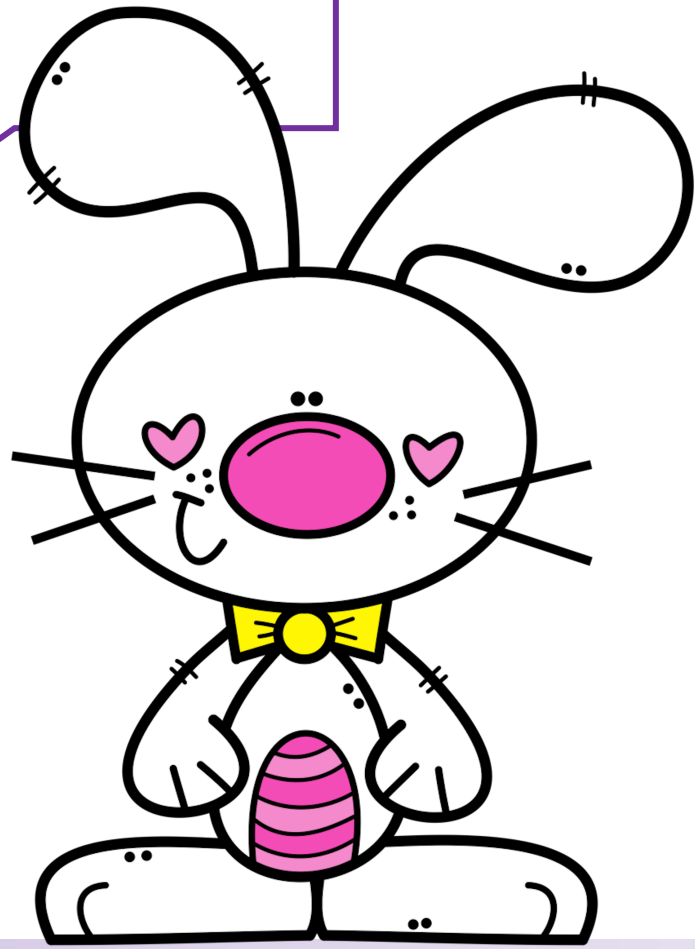

JufMich

12 + 5 = 18

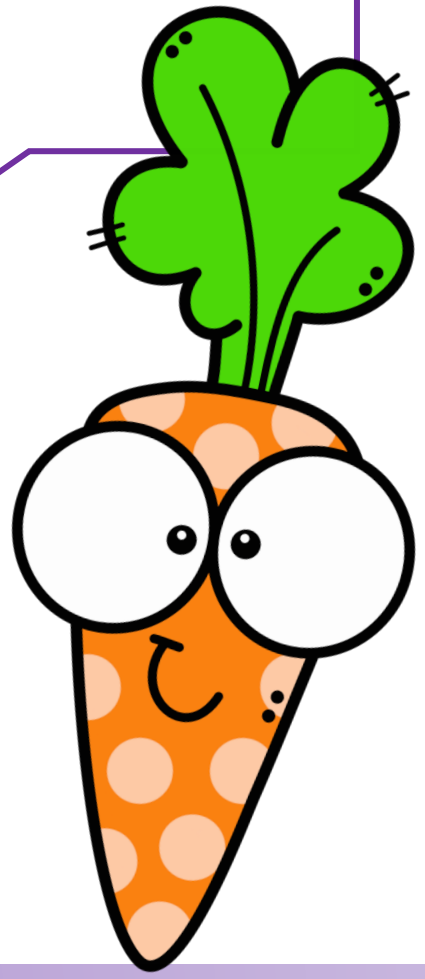

11 + 7 = 18

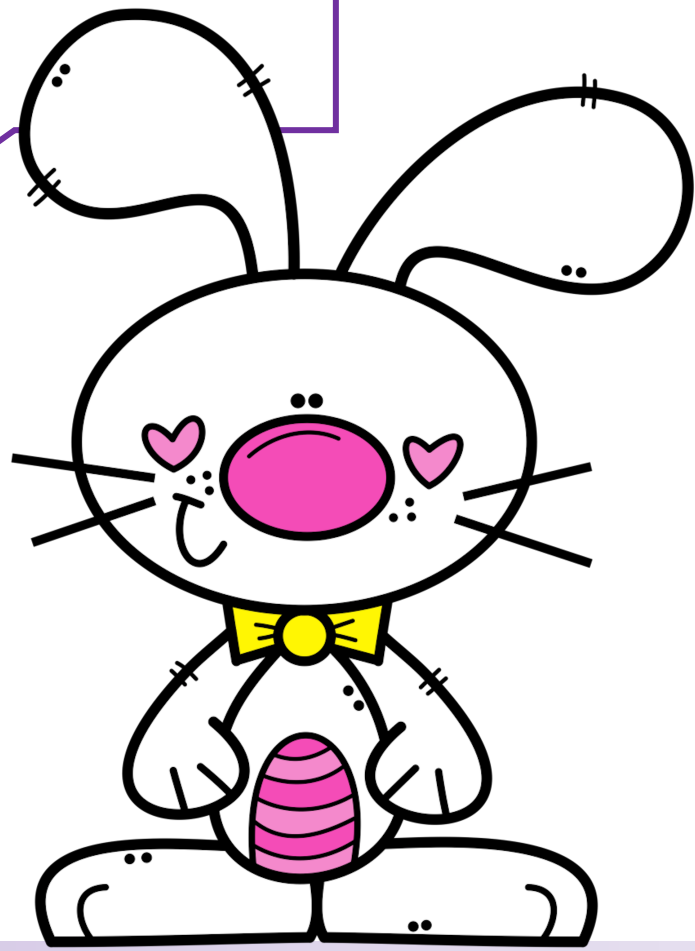

JufMich

13 + 7 = 20

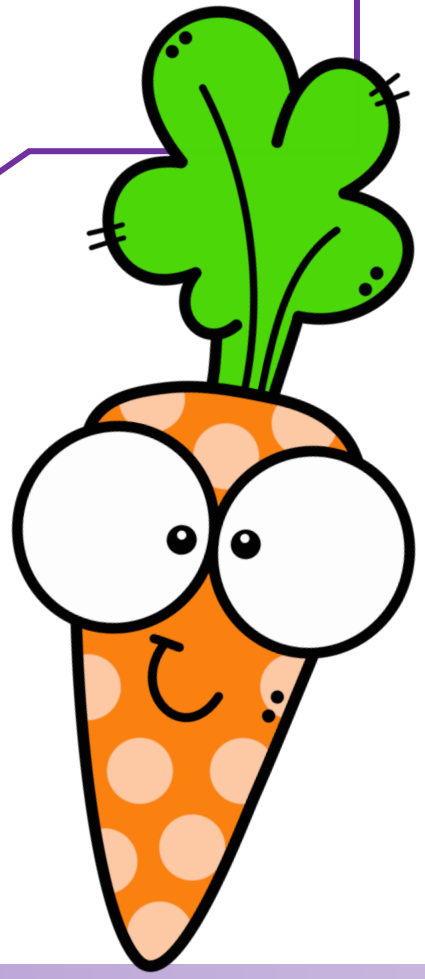

12 + 6 = 17

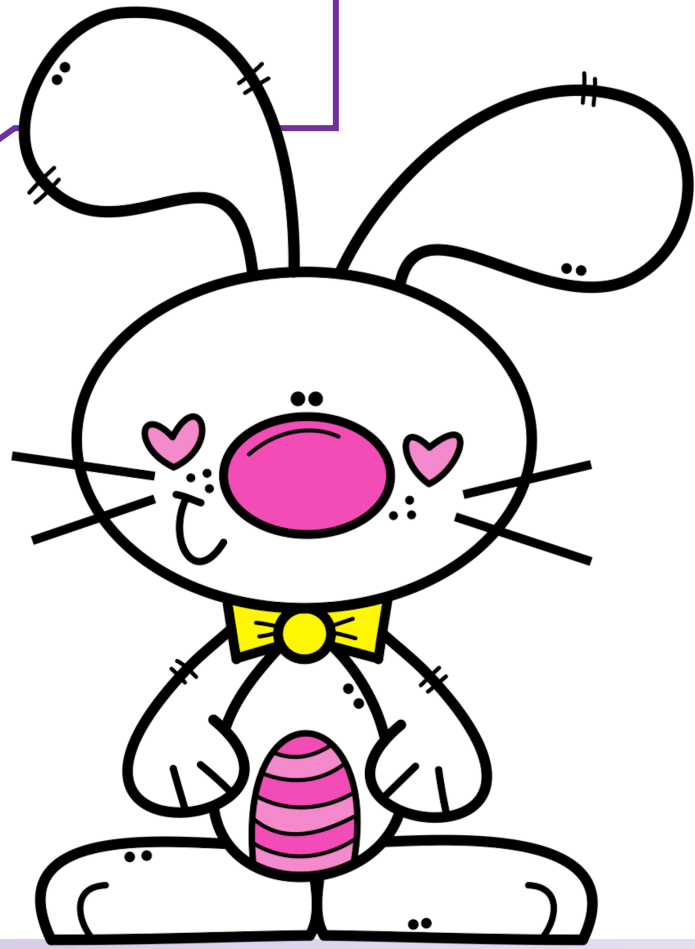

JufMich

15 + 5 = 19

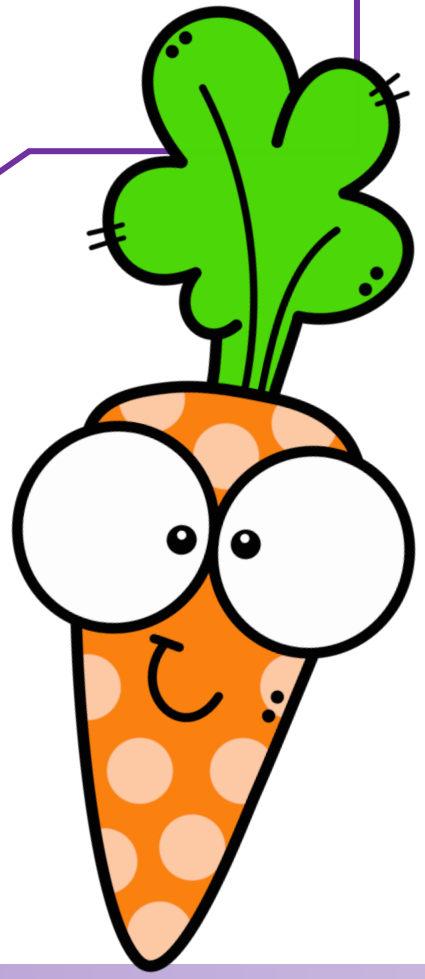

15 + 4 = 19

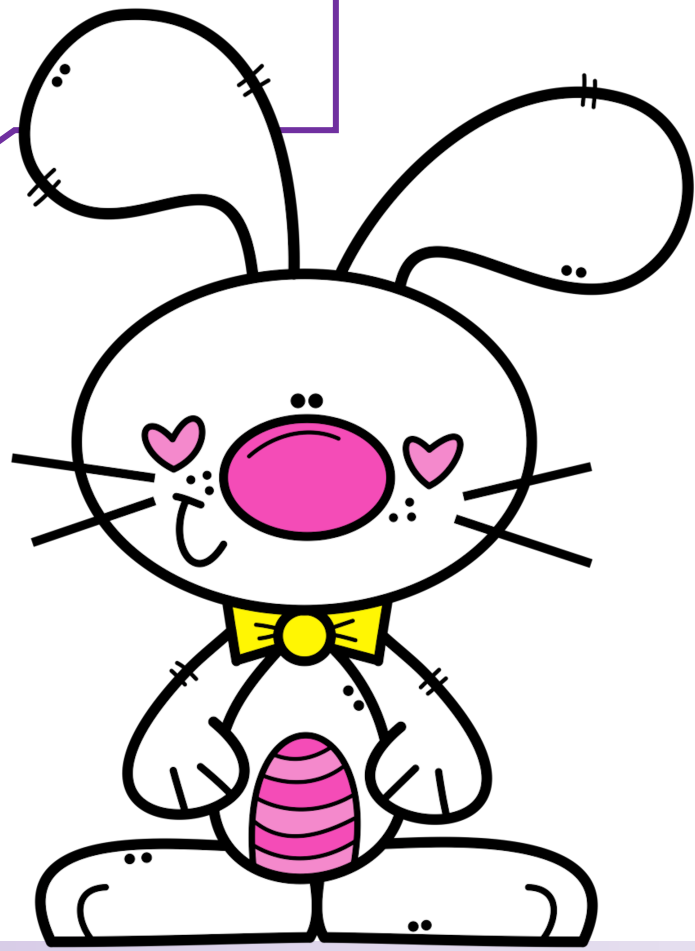

JufMich

1 + 19 = 20

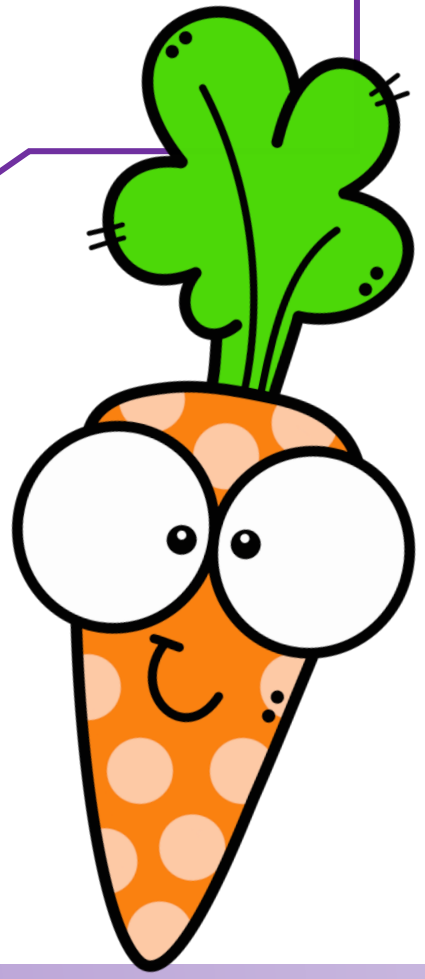

14 + 3 = 16

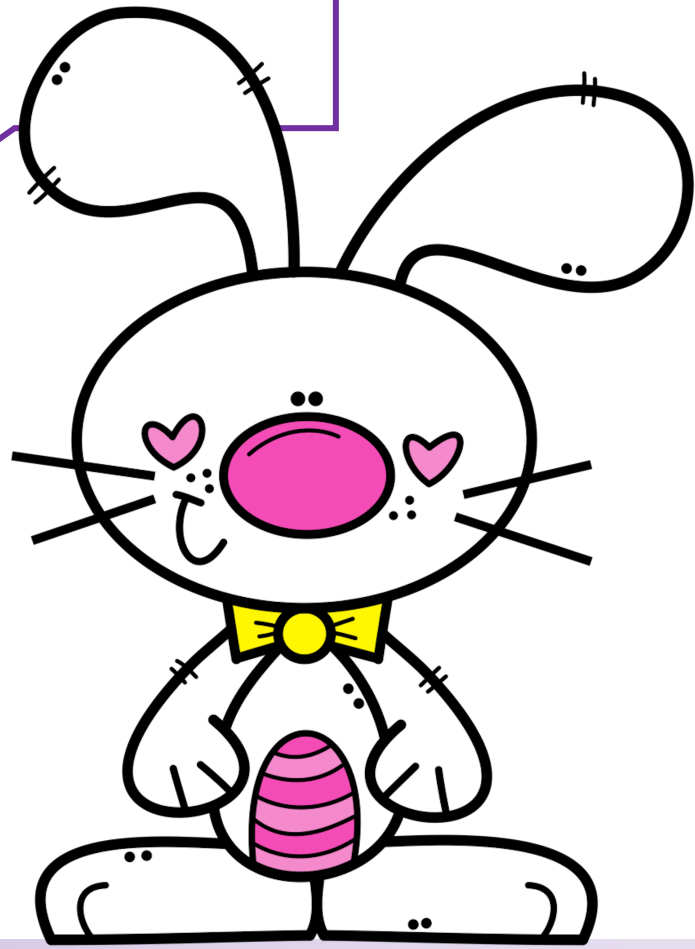

JufMich

13 + 5 = 18

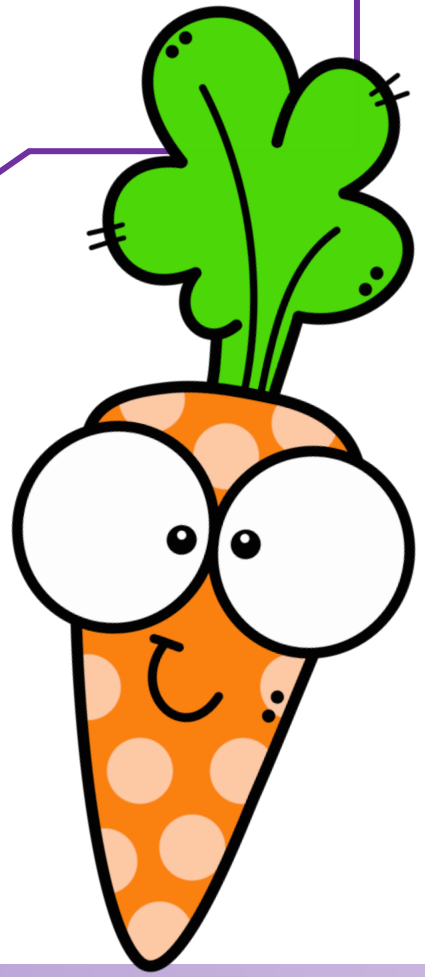

14 + 6 = 19

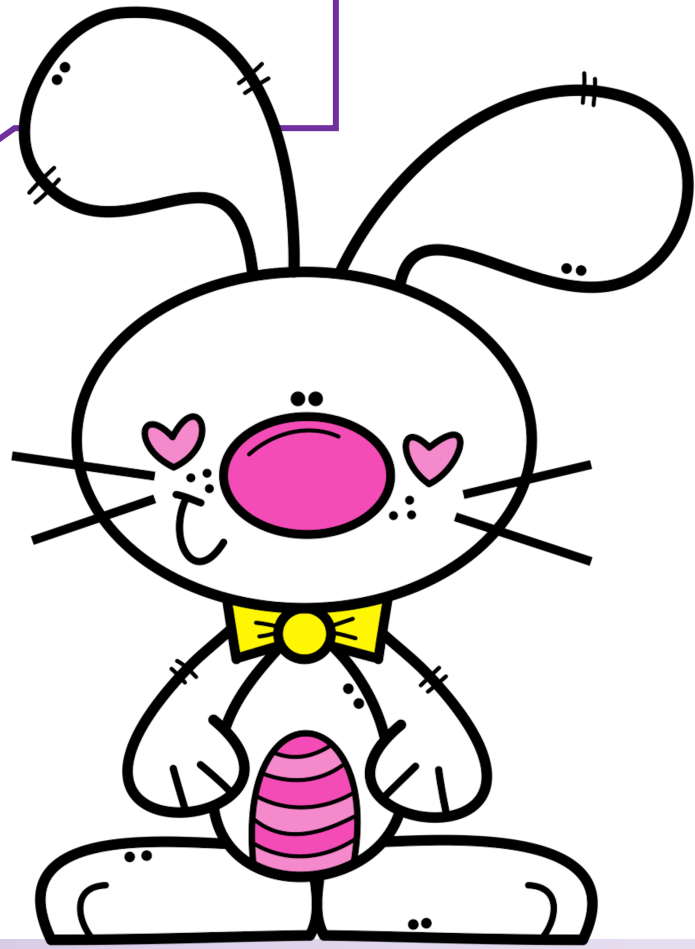

JufMich

18 –

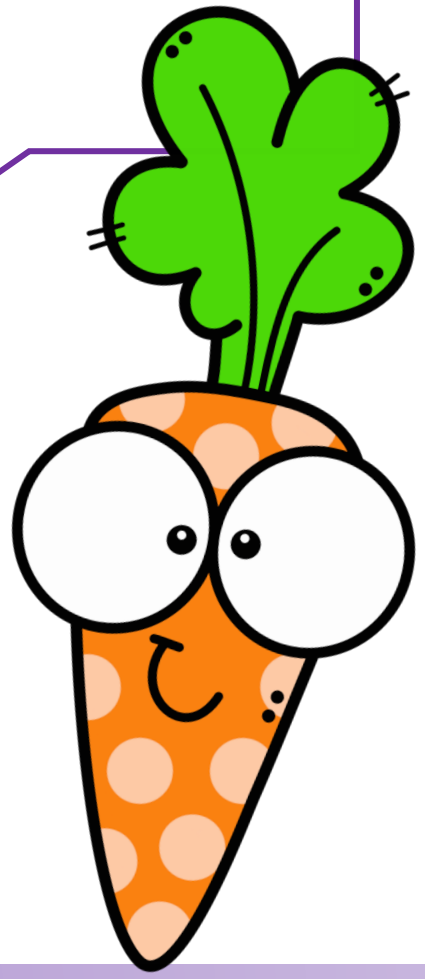

7 = 10

18 –

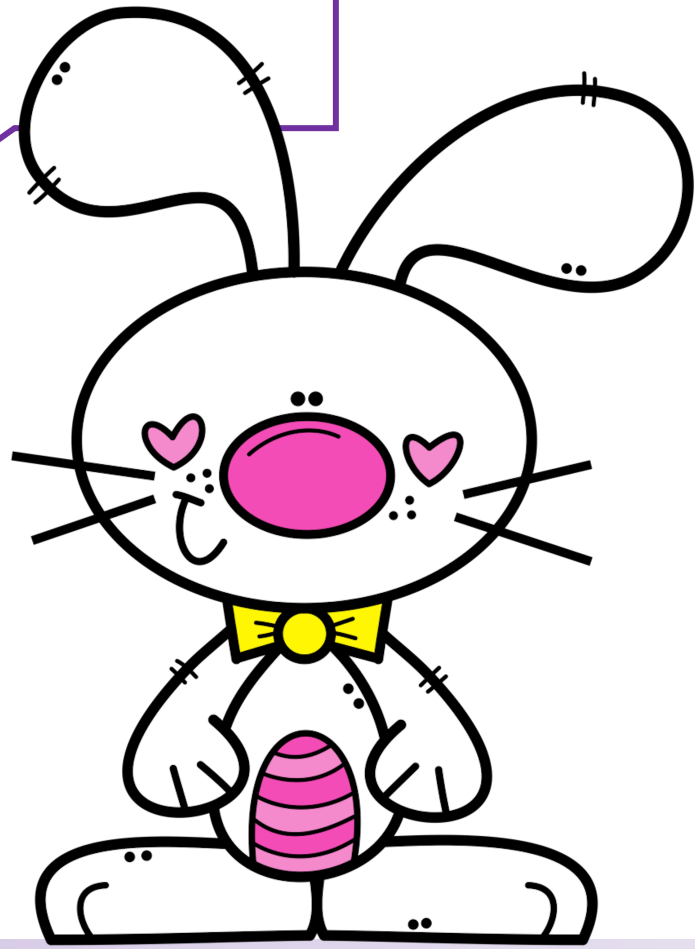

8 = 10

JufMich

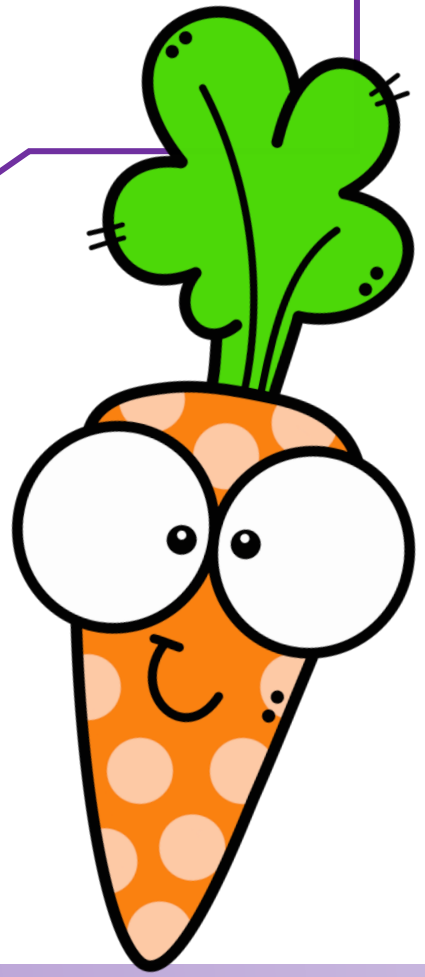

13 + 5 = 17

20 - 3 = 17

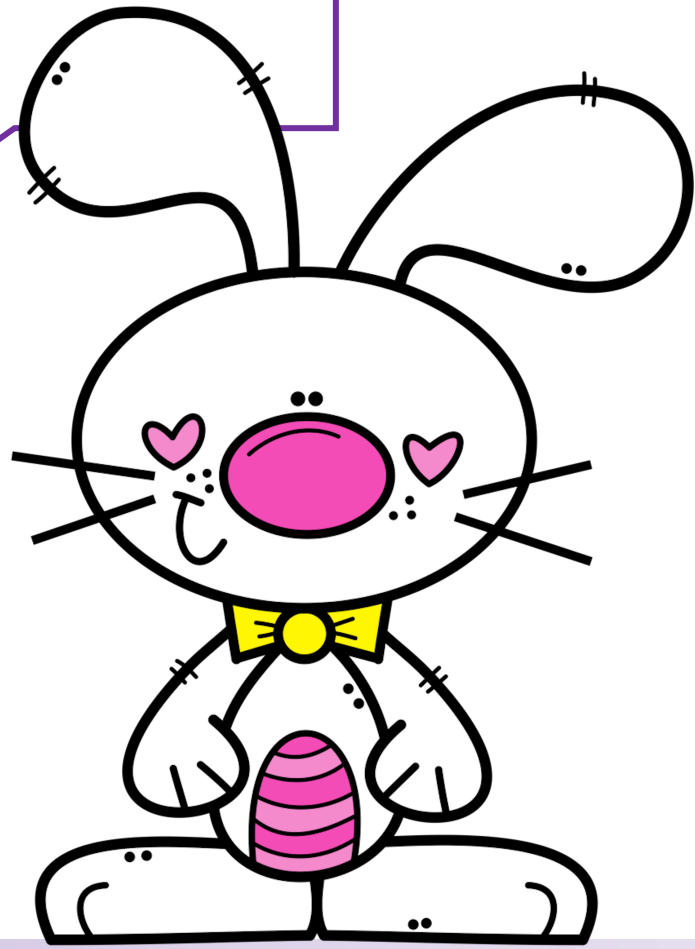

JufMich

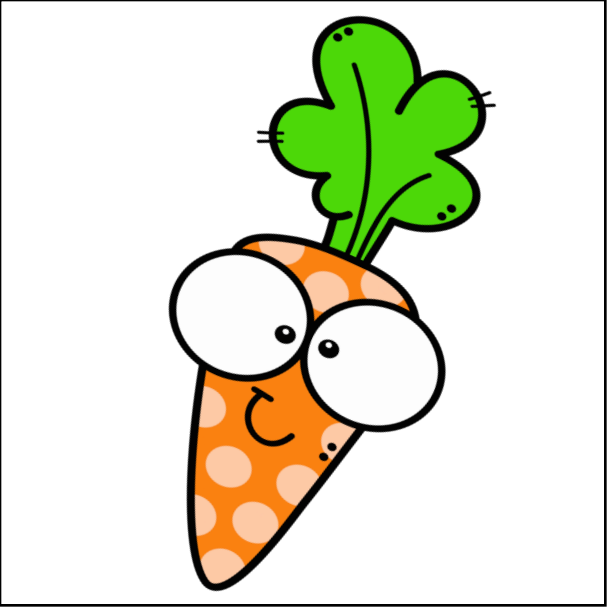
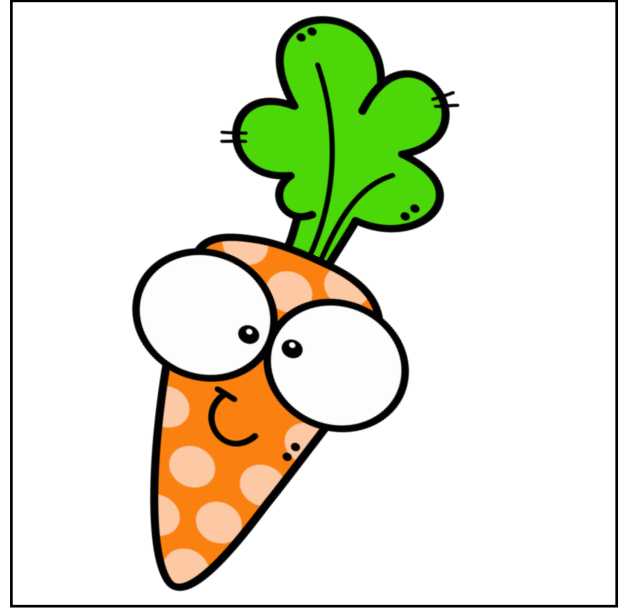
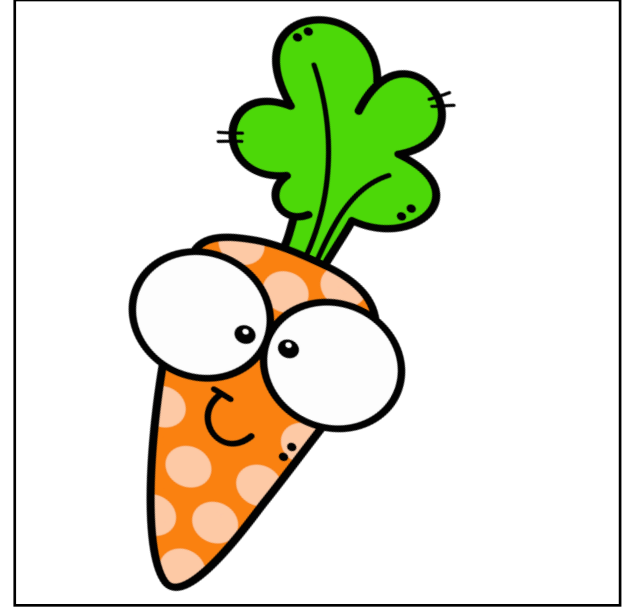
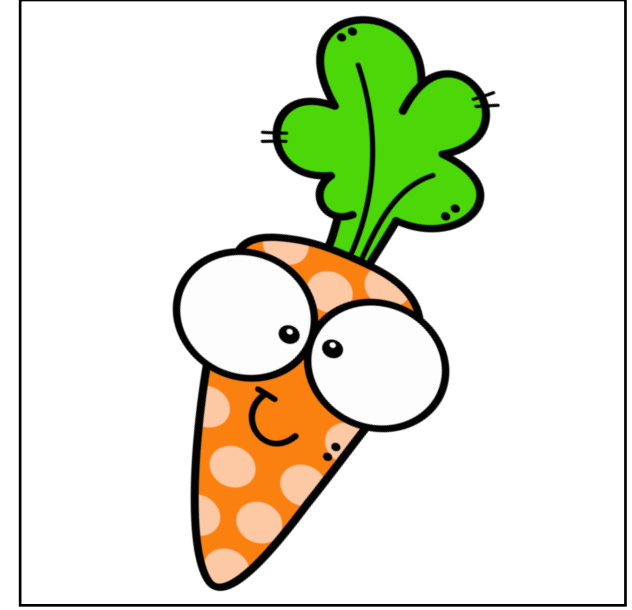
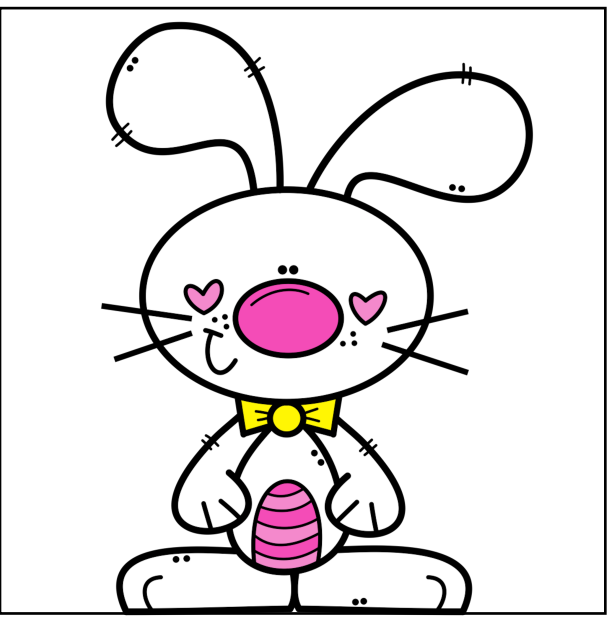
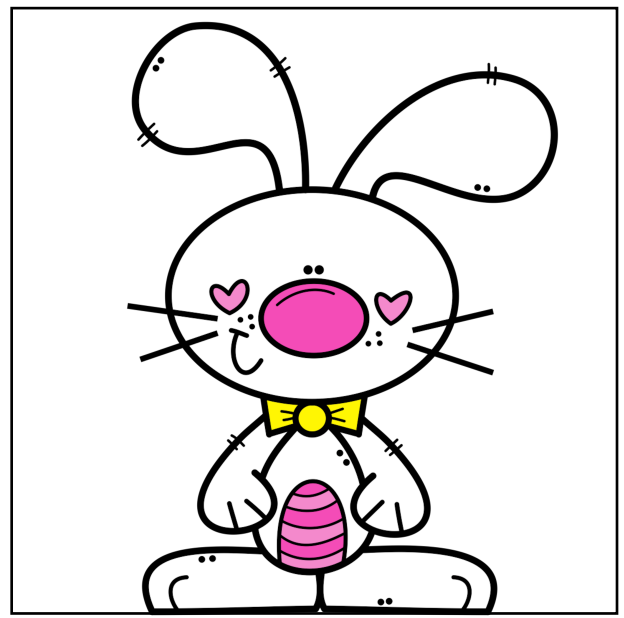
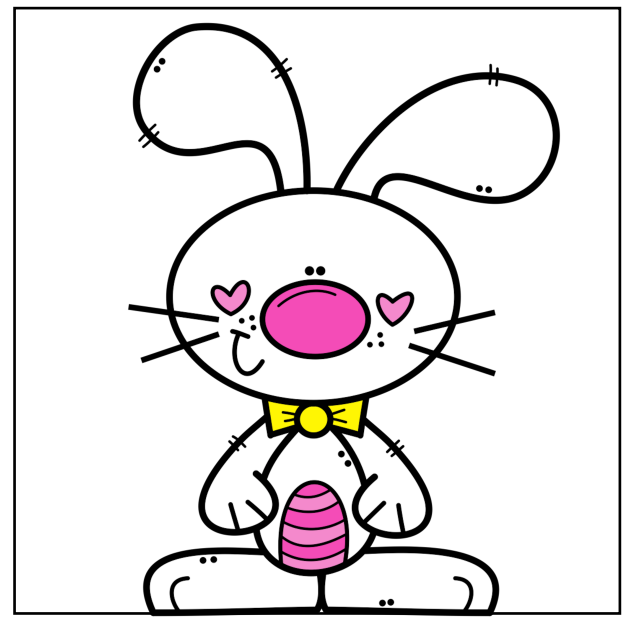
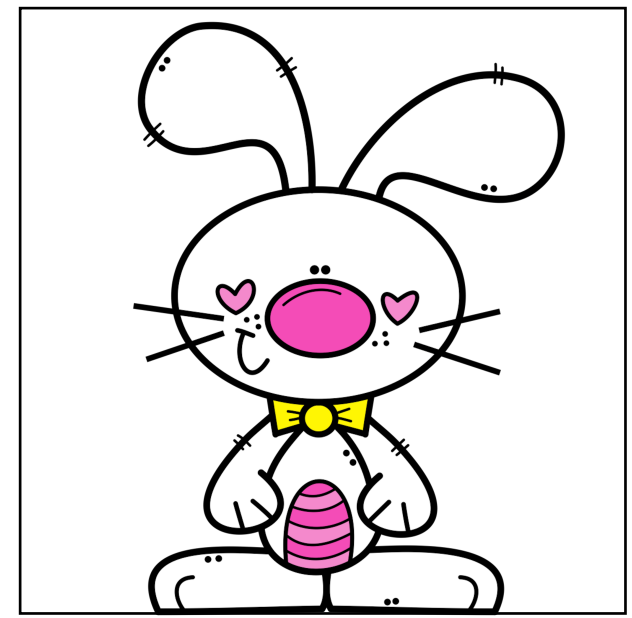
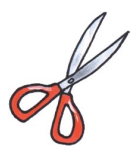